Creazione di orologi Nome:

Disegna la lancetta delle ore e dei minuti sull'orologio in modo che rappresenti l'ora indicata.

1)

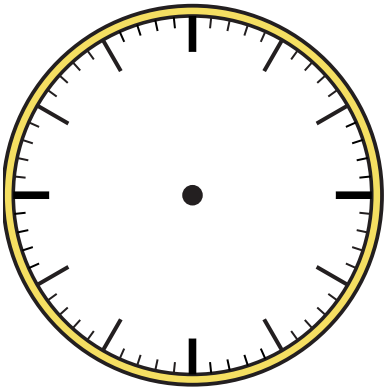

12:45

2) 5:05

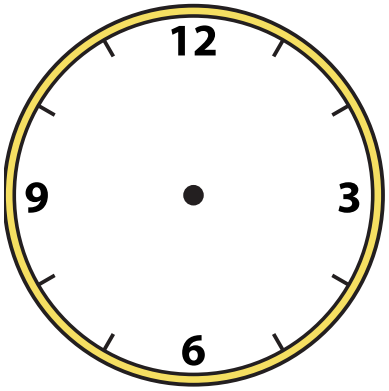

3) 3:35

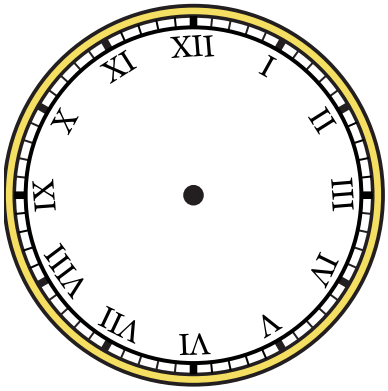

4) 2:15

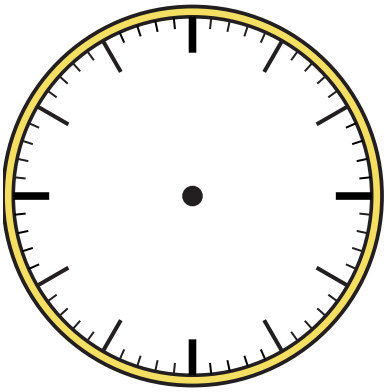

5)

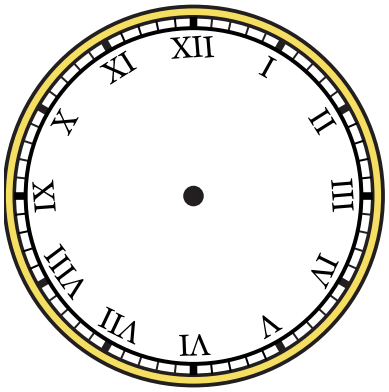

12:25

6)

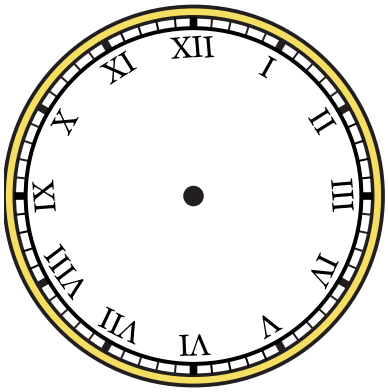

10:05

7) 5:45

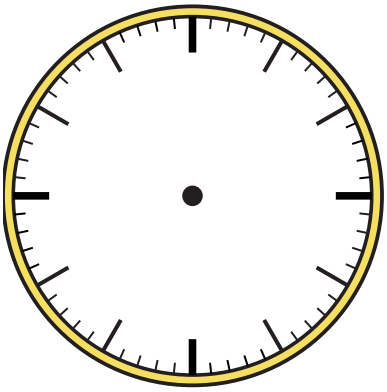

8) 3:25

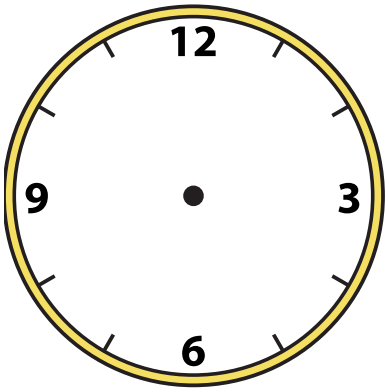

9)

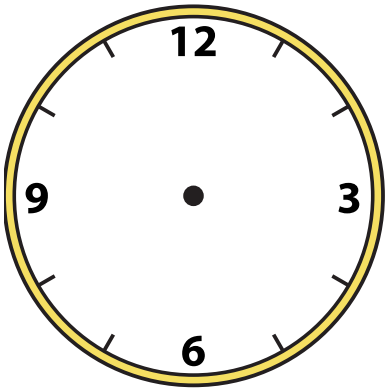

12:35

Creazione di orologi Nome: **Soluzioni**

Disegna la lancetta delle ore e dei minuti sull'orologio in modo che rappresenti l'ora indicata.

1)

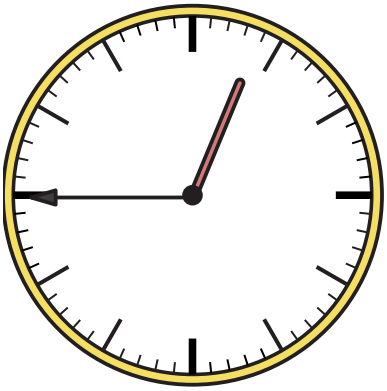

12:45

2) 5:05

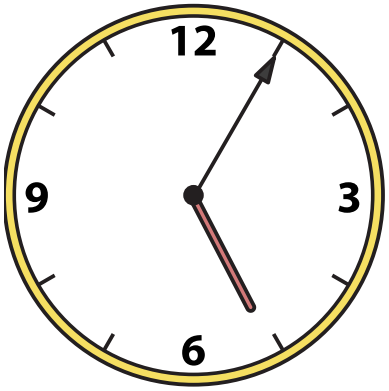

3) 3:35

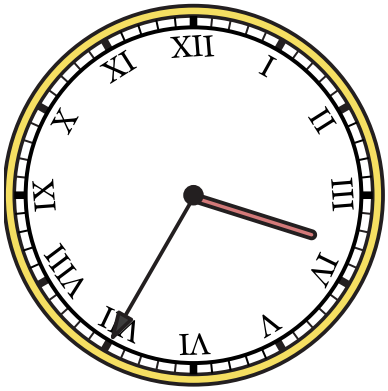

4) 2:15

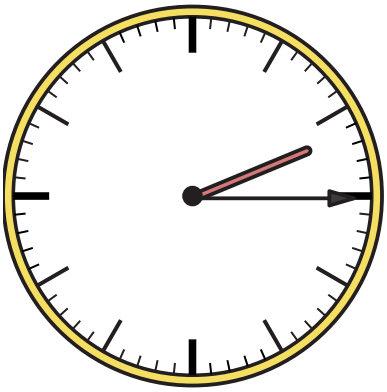

5)

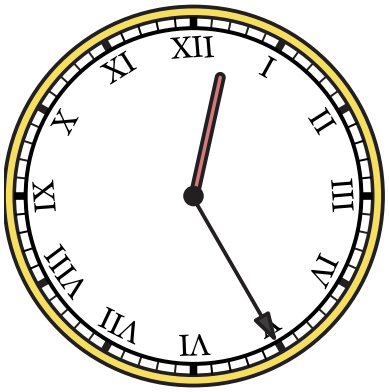

12:25

6)

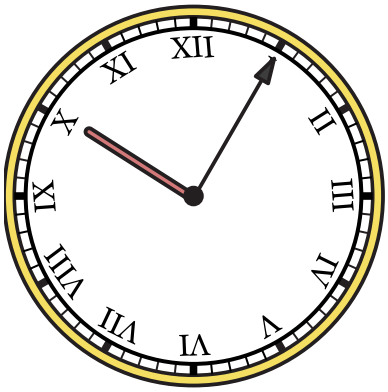

10:05

7) 5:45

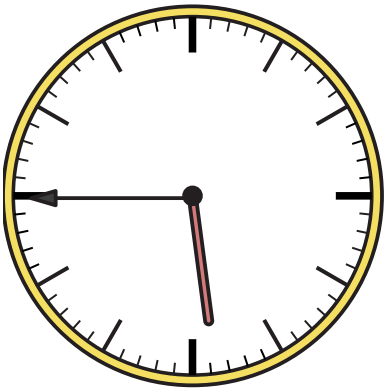

8) 3:25

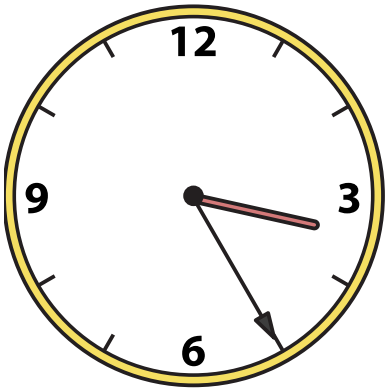

9)

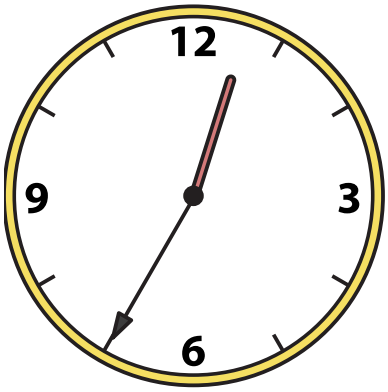

12:35