Disegna la lancetta delle ore e dei minuti sull'orologio in modo che rappresenti l'ora indicata.

1) 6:05

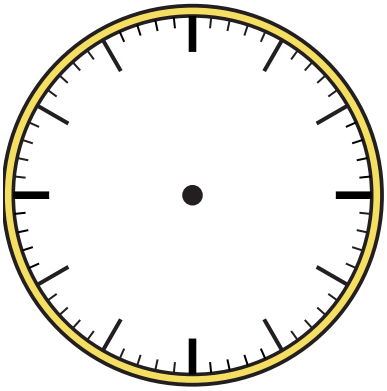

2)

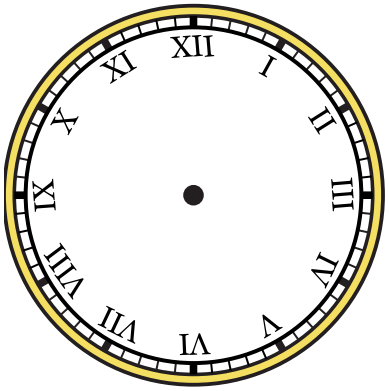

11:40

3)

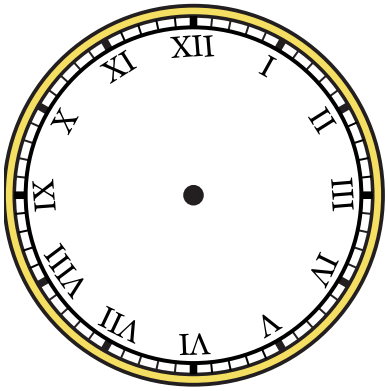

12:25

4) 9:15

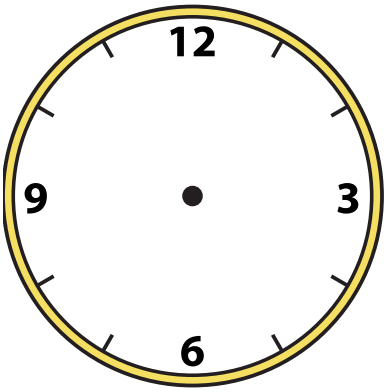

5)

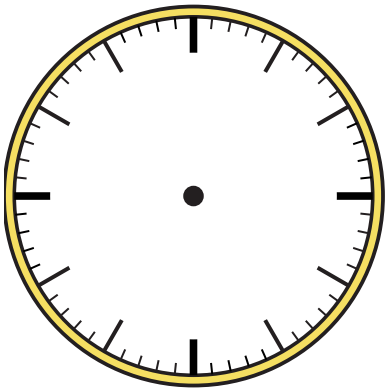

12:00

6) 6:50

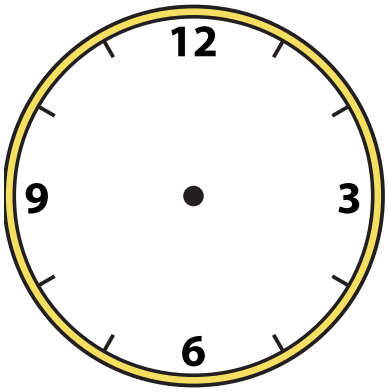

7)

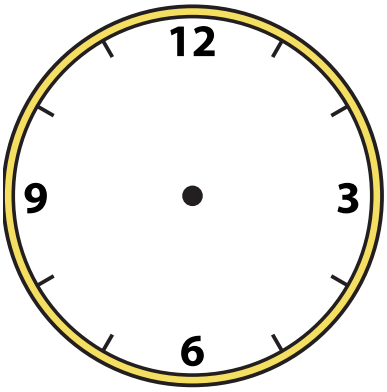

10:30

8) 3:05

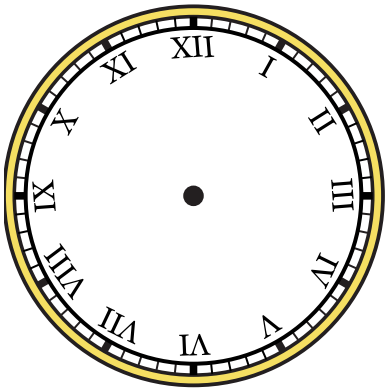

9)

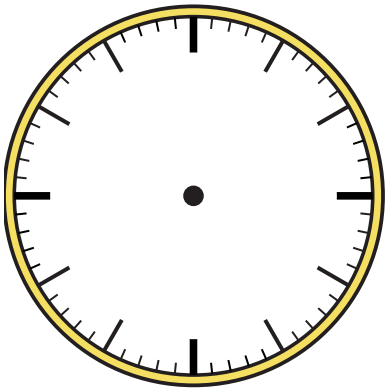

11:15

1-9	89	78	67	56	44	33	22	11	0

Disegna la lancetta delle ore e dei minuti sull'orologio in modo che rappresenti l'ora indicata.

1) 6:05

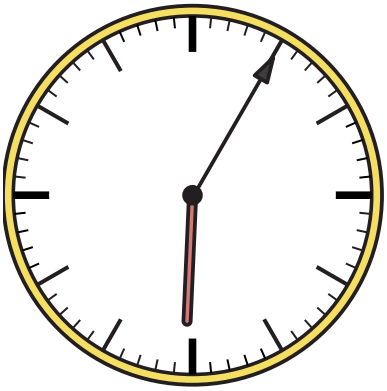

2)

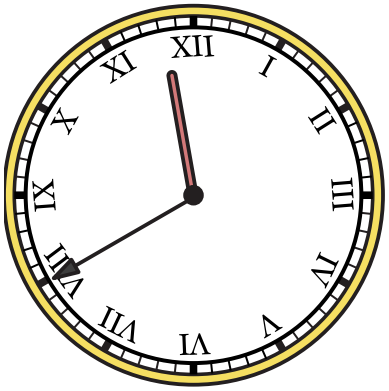

11:40

3)

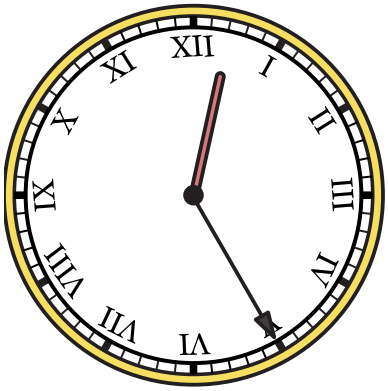

12:25

4) 9:15

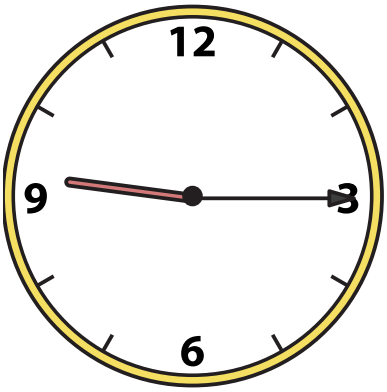

5)

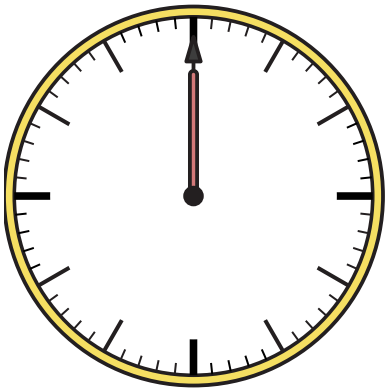

12:00

6) 6:50

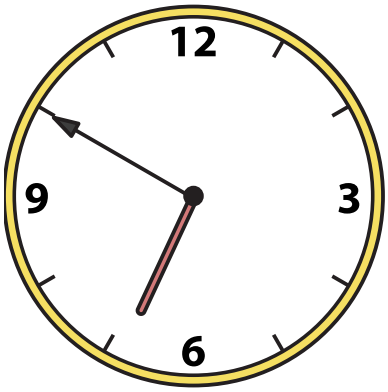

7)

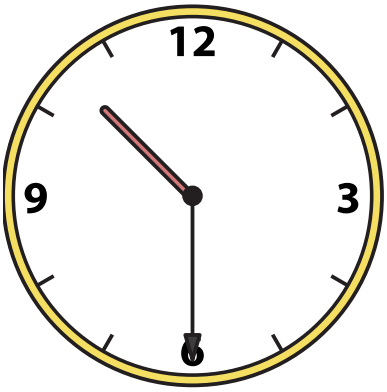

10:30

8) 3:05

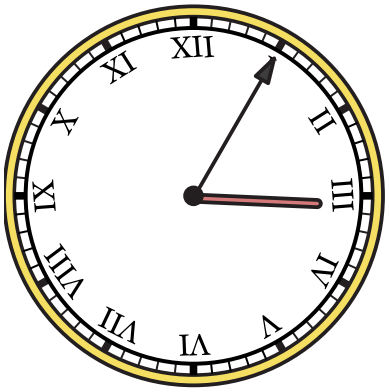

9)

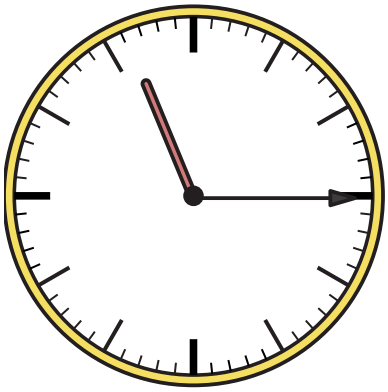

11:15

1-9	89	78	67	56	44	33	22	11	0