Creazione di orologi Nome:

Disegna la lancetta delle ore e dei minuti sull'orologio in modo che rappresenti l'ora indicata.

1) 3:30

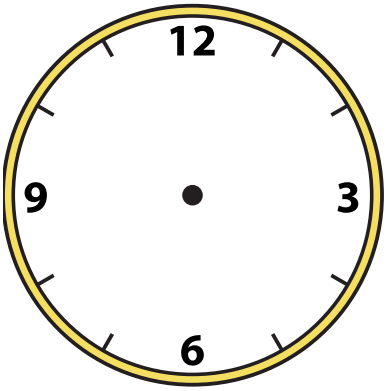

2) 5:45

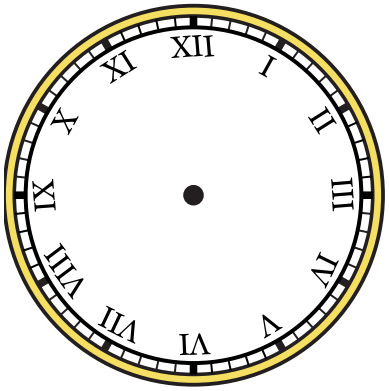

3) 3:25

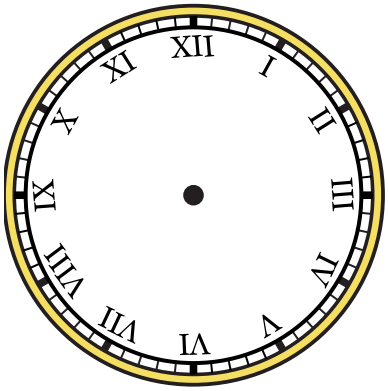

4) 7:10

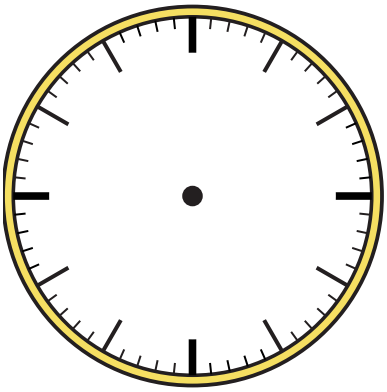

5)

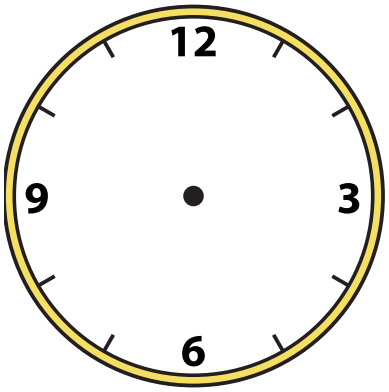

12:40

6) 4:35

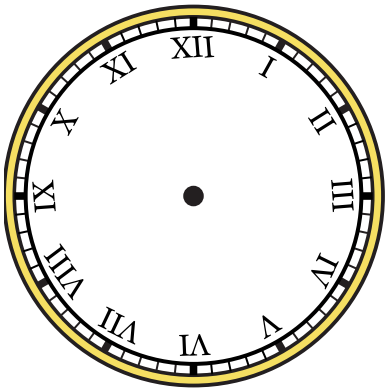

7) 5:20

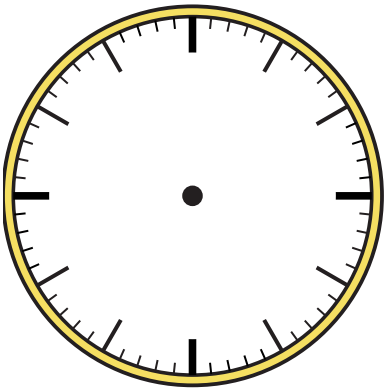

8)

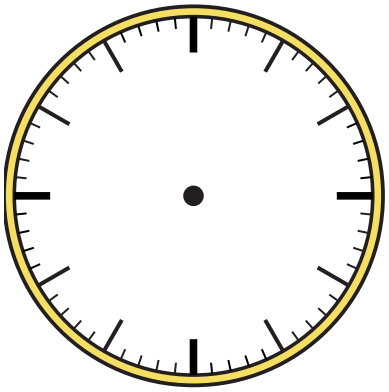

12:50

9) 6:55

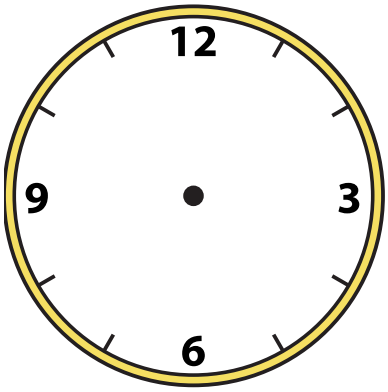

1-9	89	78	67	56	44	33	22	11	0

Creazione di orologi Nome: **Soluzioni**

Disegna la lancetta delle ore e dei minuti sull'orologio in modo che rappresenti l'ora indicata.

1) 3:30

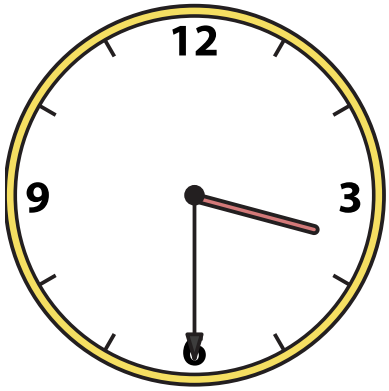

2) 5:45

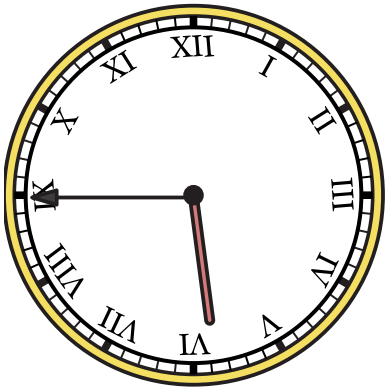

3) 3:25

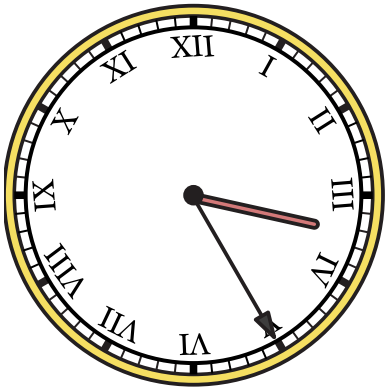

4) 7:10

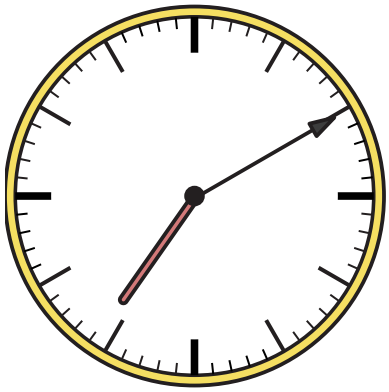

5)

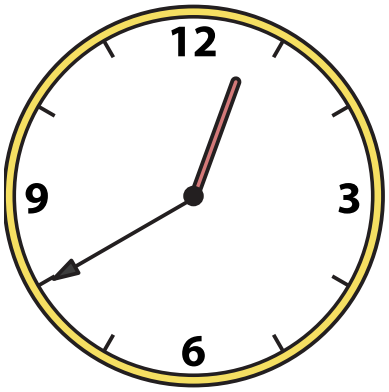

12:40

6) 4:35

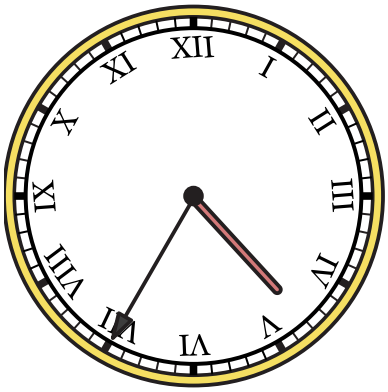

7) 5:20

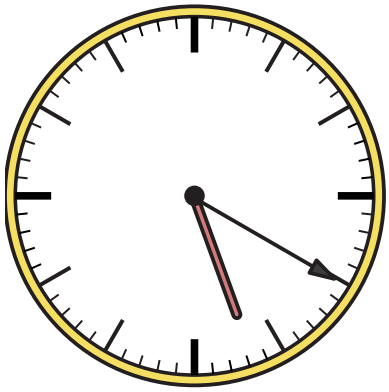

8)

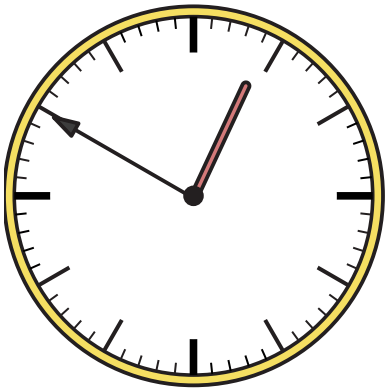

12:50

9) 6:55

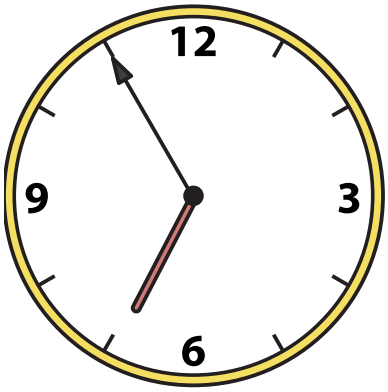

1-9	89	78	67	56	44	33	22	11	0