Creazione di orologi

Nome:

Disegna la lancetta delle ore e dei minuti sull'orologio in modo che rappresenti l'ora indicata.

1) 2:25

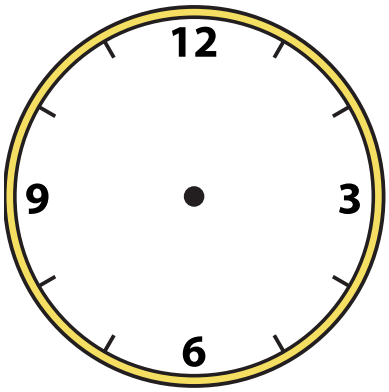

2)

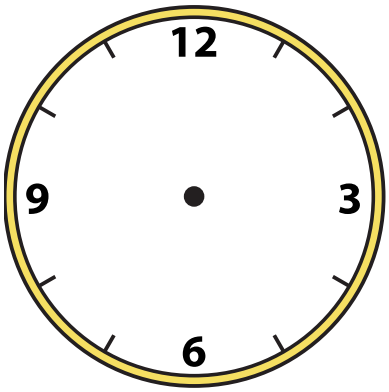

12:50

3) 2:15

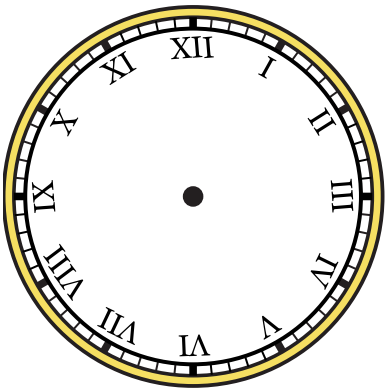

4)

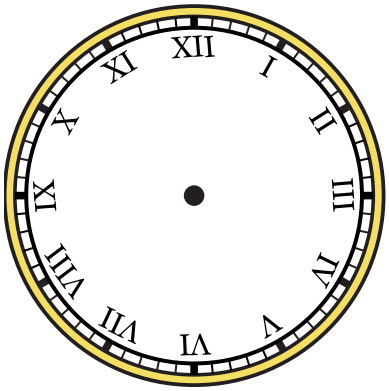

10:15

5) 9:00

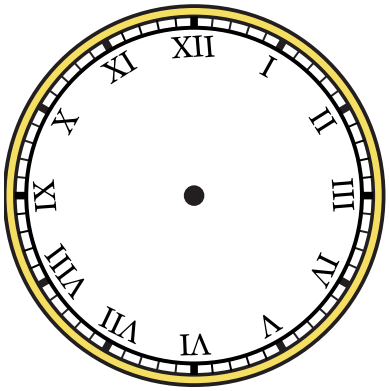

6) 8:30

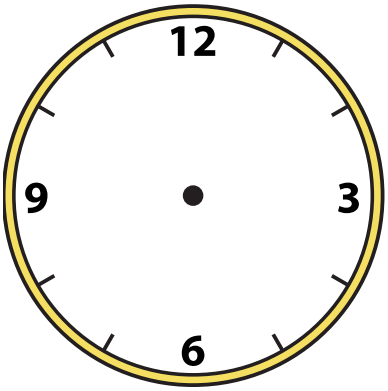

7) 8:40

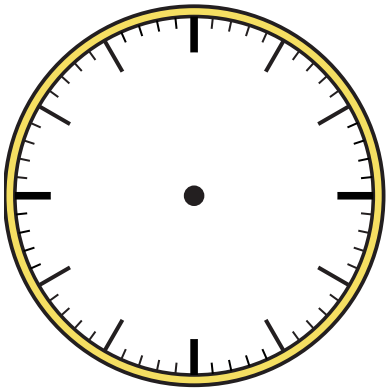

8) 6:30

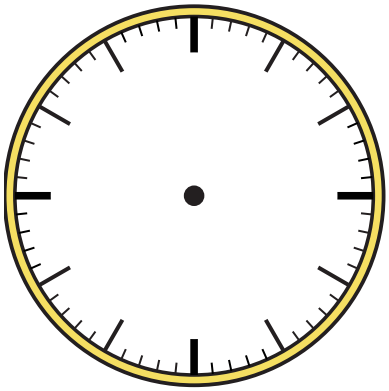

9) 6:45

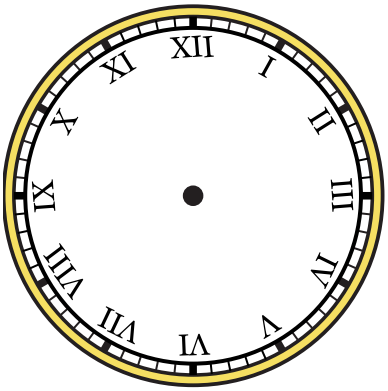

Creazione di orologi

Nome: **Soluzioni**

Disegna la lancetta delle ore e dei minuti sull'orologio in modo che rappresenti l'ora indicata.

1) 2:25

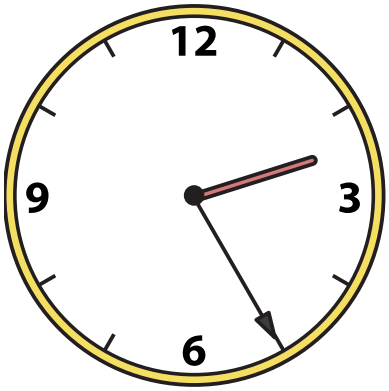

2)

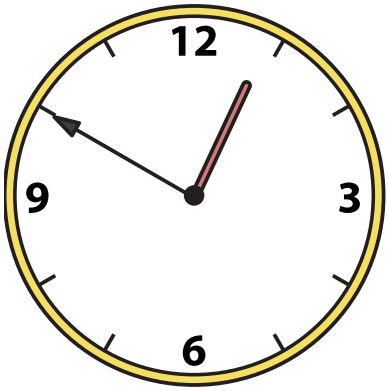

12:50

3) 2:15

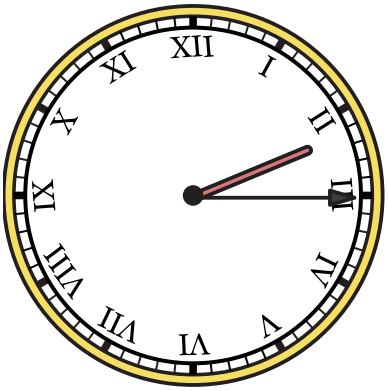

4)

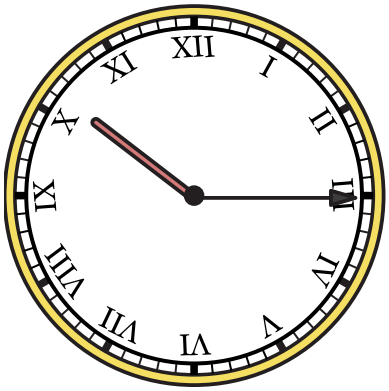

10:15

5) 9:00

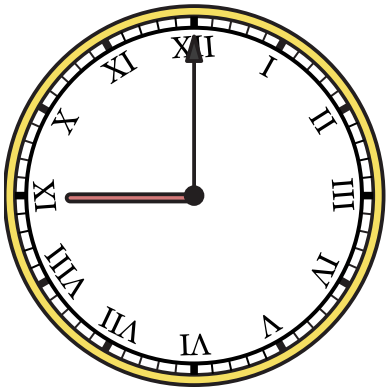

6) 8:30

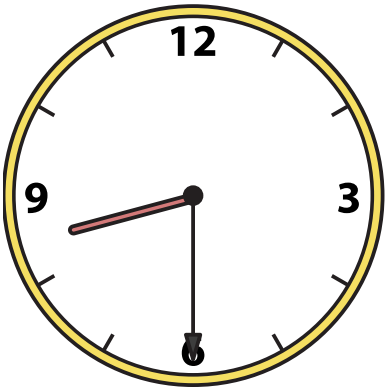

7) 8:40

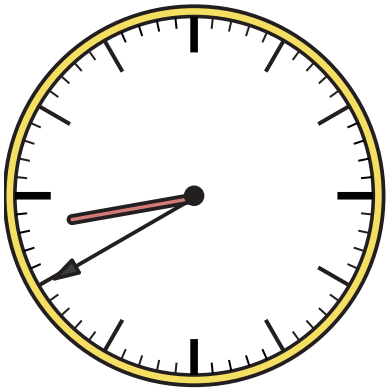

8) 6:30

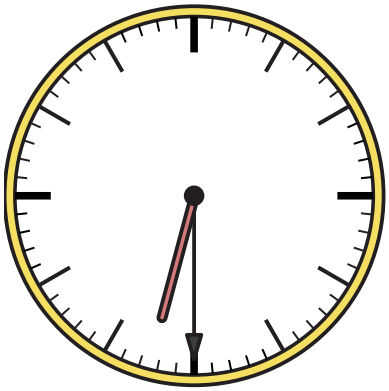

9) 6:45

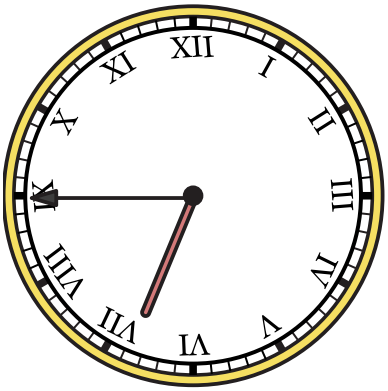