Creazione di orologi Nome:

Disegna la lancetta delle ore e dei minuti sull'orologio in modo che rappresenti l'ora indicata.

1) 6:54

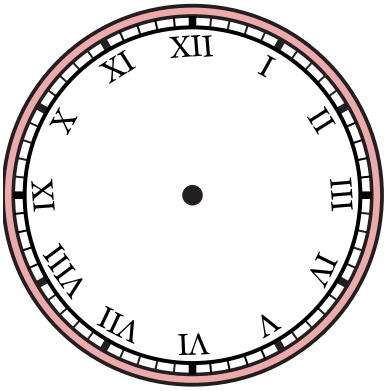

2)

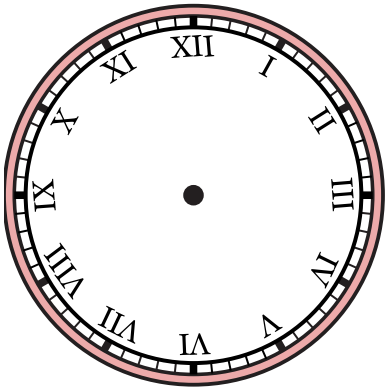

11:34

3)

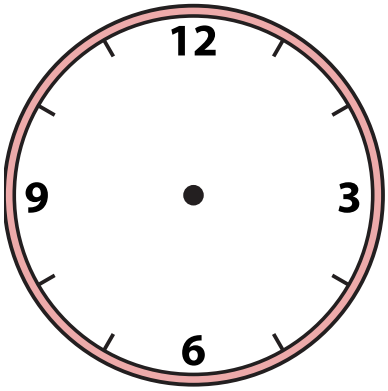

10:03

4) 2:13

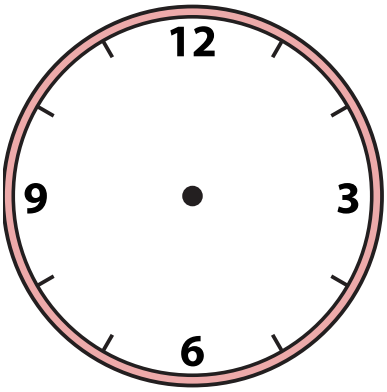

5) 8:53

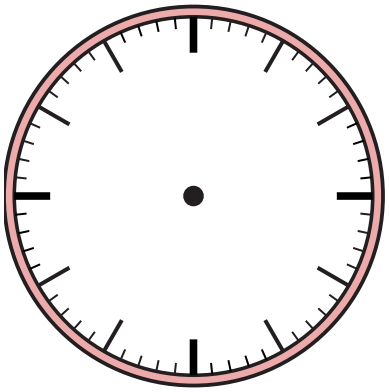

6) 8:02

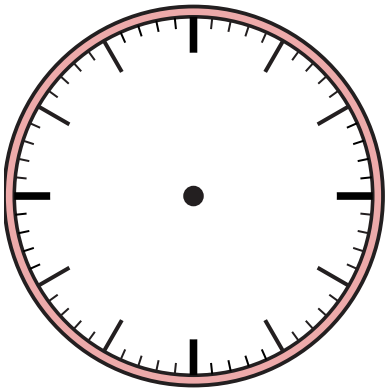

7) 8:15

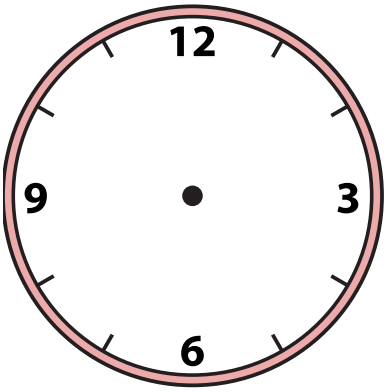

8) 8:39

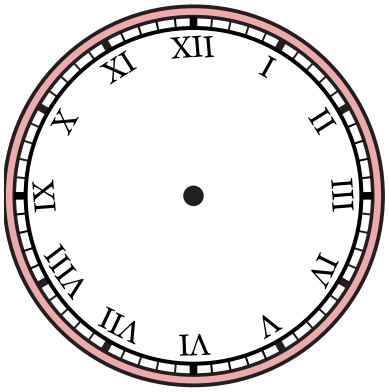

9) 6:38

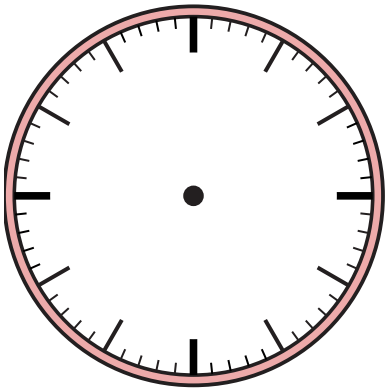

Creazione di orologi Nome: **Soluzioni**

Disegna la lancetta delle ore e dei minuti sull'orologio in modo che rappresenti l'ora indicata.

1) 6:54

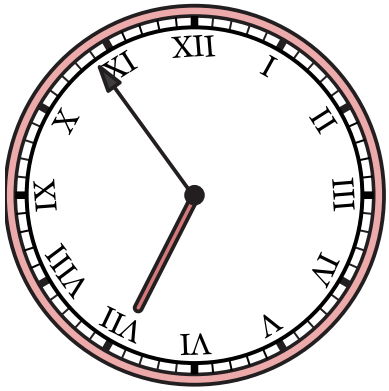

2)

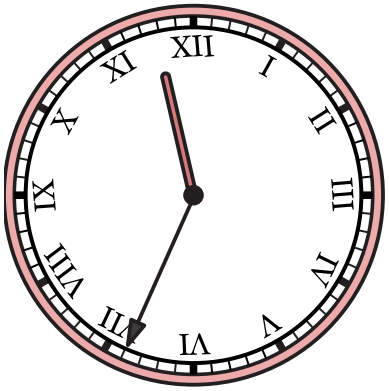

11:34

3)

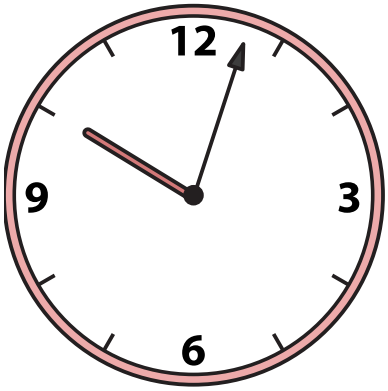

10:03

4) 2:13

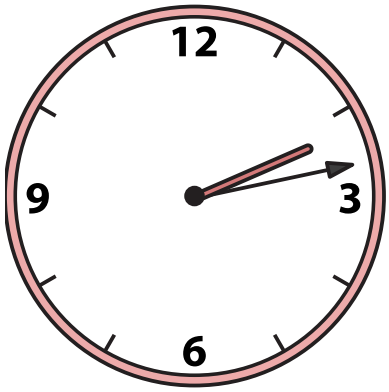

5) 8:53

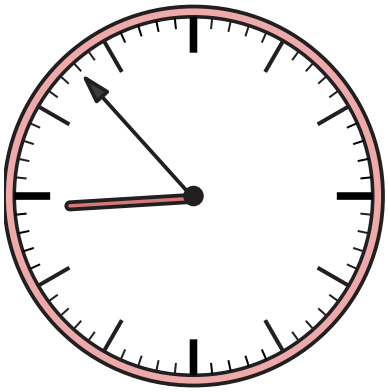

6) 8:02

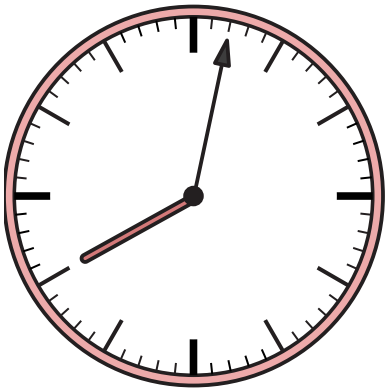

7) 8:15

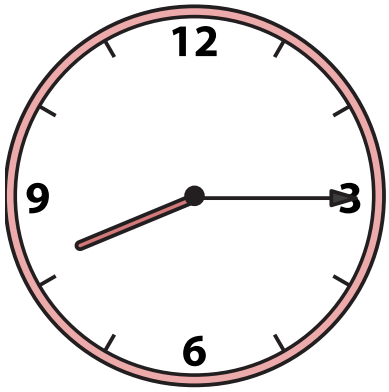

8) 8:39

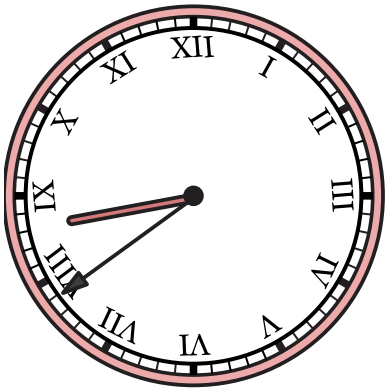

9) 6:38

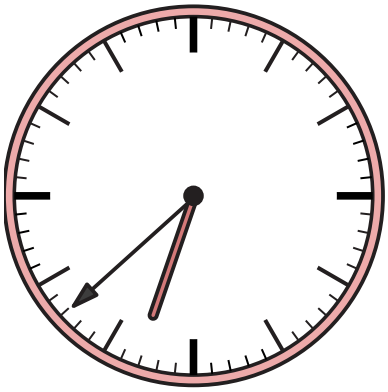