Creazione di orologi Nome:

Disegna la lancetta delle ore e dei minuti sull'orologio in modo che rappresenti l'ora indicata.

1) 3:31

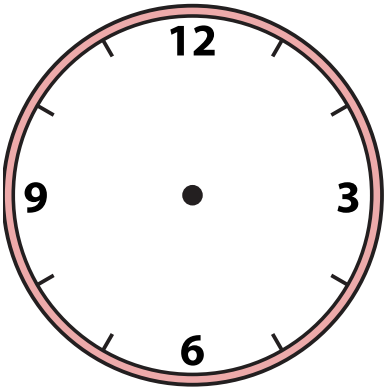

2) 5:45

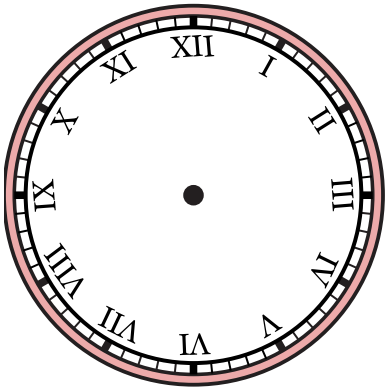

3) 3:29

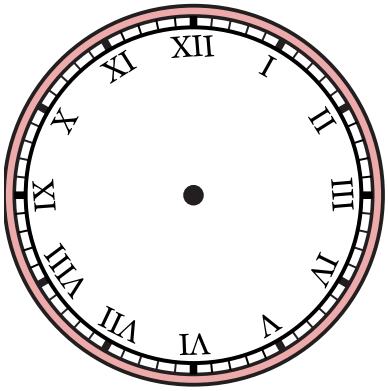

4) 5:48

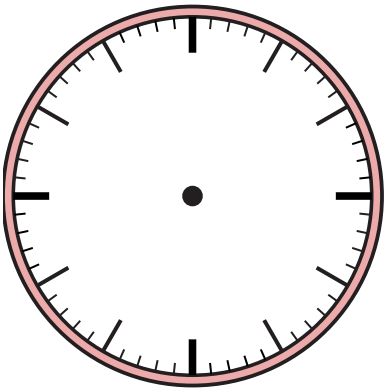

5)

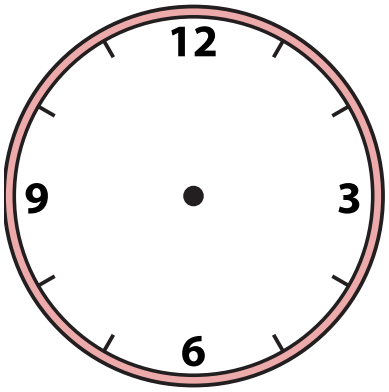

12:41

6) 4:38

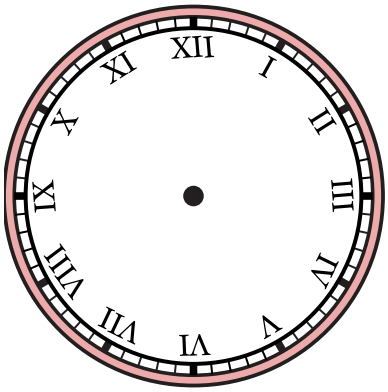

7) 5:22

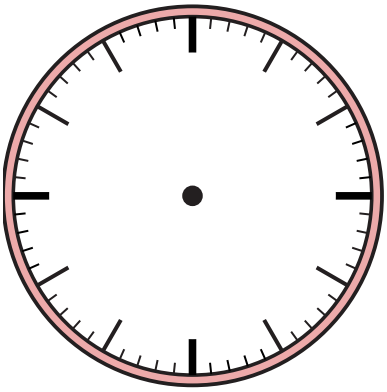

8)

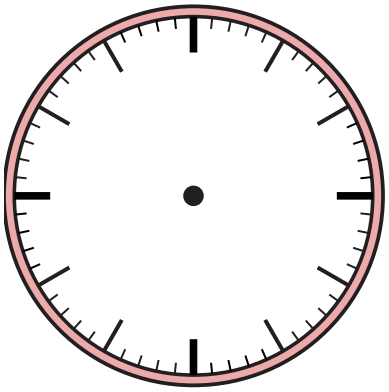

12:50

9) 6:55

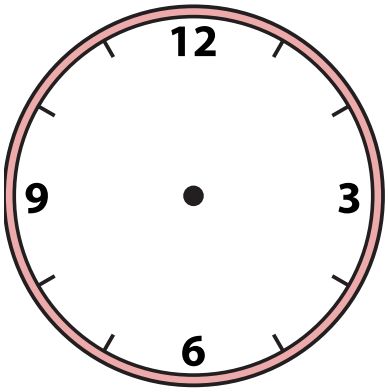

Creazione di orologi Nome: **Soluzioni**

Disegna la lancetta delle ore e dei minuti sull'orologio in modo che rappresenti l'ora indicata.

1) 3:31

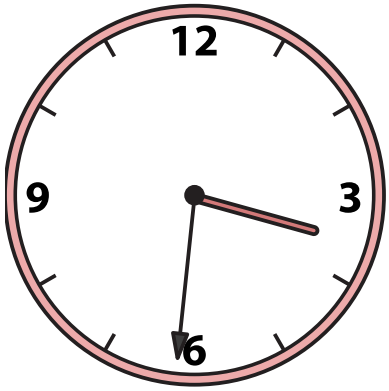

2) 5:45

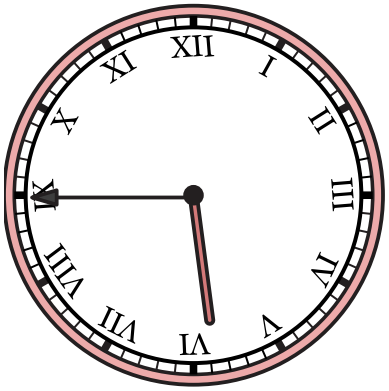

3) 3:29

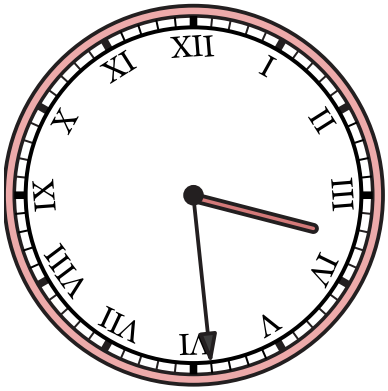

4) 5:48

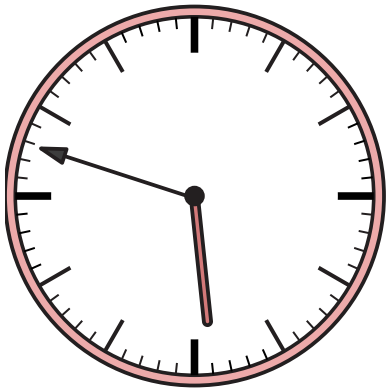

5)

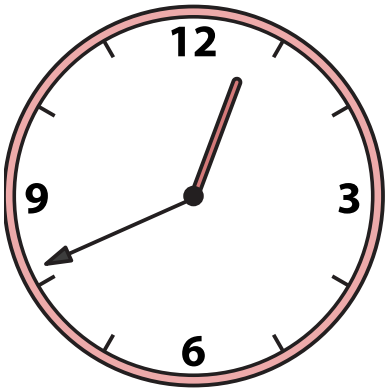

12:41

6) 4:38

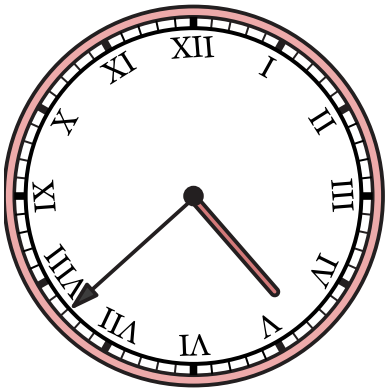

7) 5:22

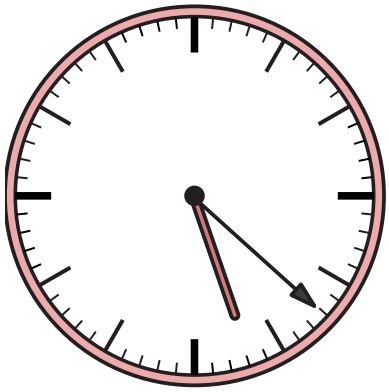

8)

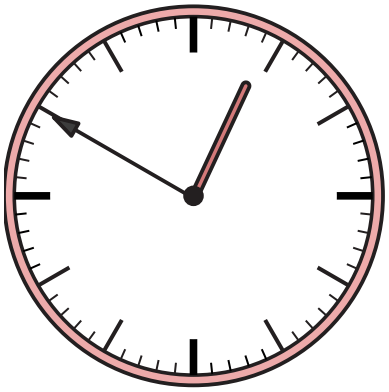

12:50

9) 6:55

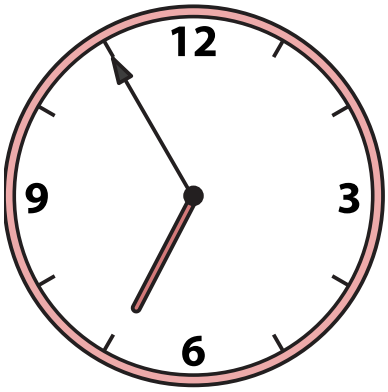