Disegna la lancetta delle ore e dei minuti sull'orologio in modo che rappresenti l'ora indicata.

1) 3:00

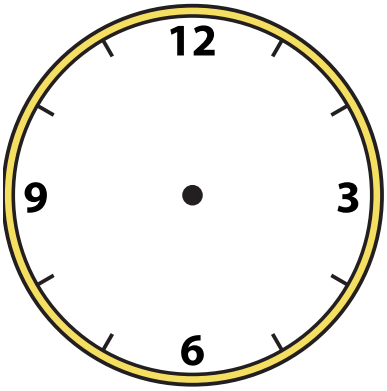

2)

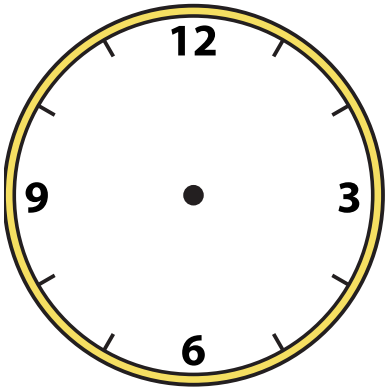

10:00

3) 5:30

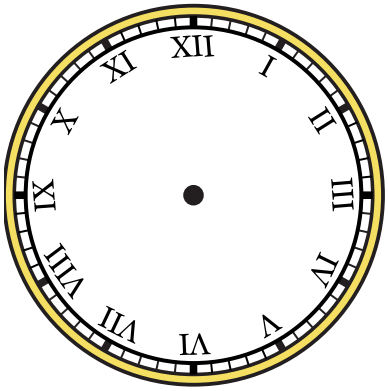

4) 7:00

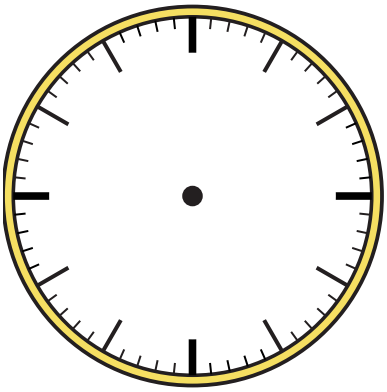

5)

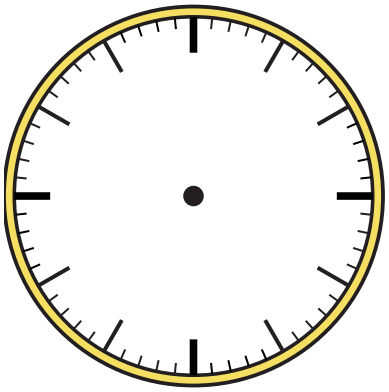

10:30

6) 2:15

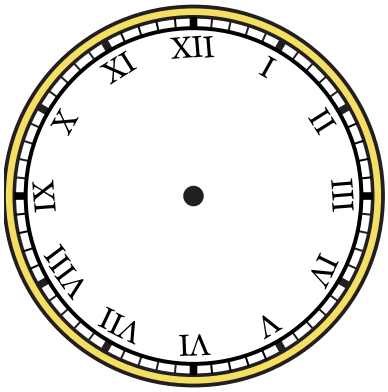

7) 7:45

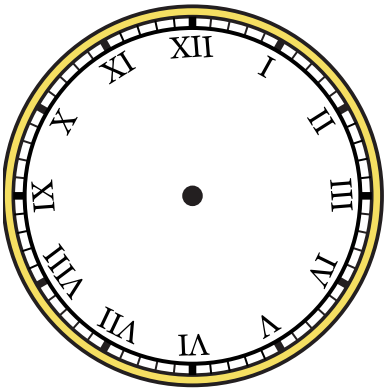

8) 9:30

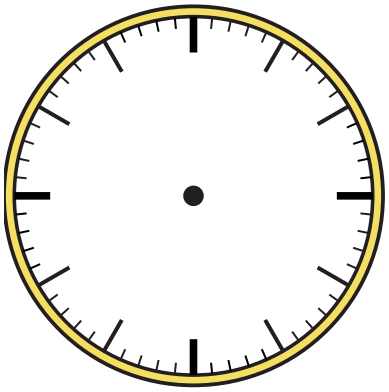

9) 1:15

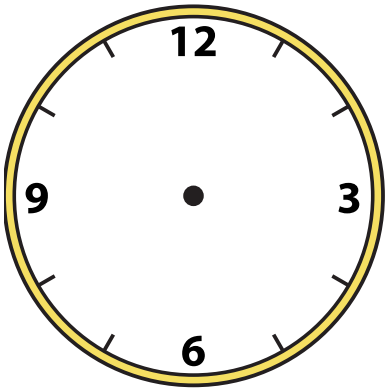

1-9	89	78	67	56	44	33	22	11	0

Disegna la lancetta delle ore e dei minuti sull'orologio in modo che rappresenti l'ora indicata.

1) 3:00

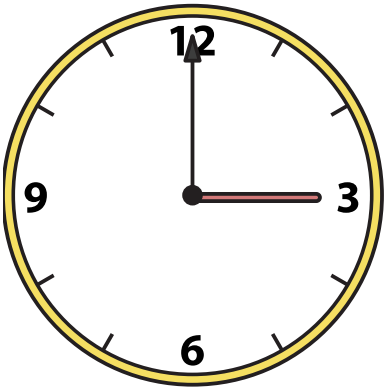

2)

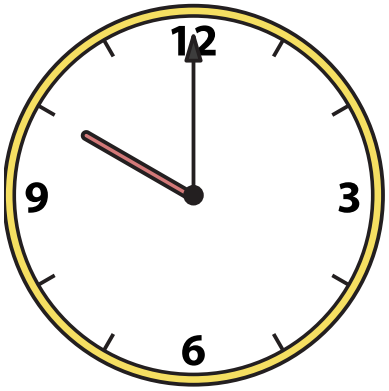

10:00

3) 5:30

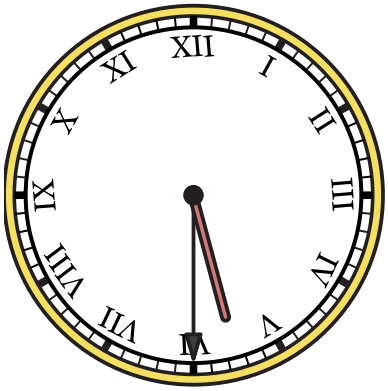

4) 7:00

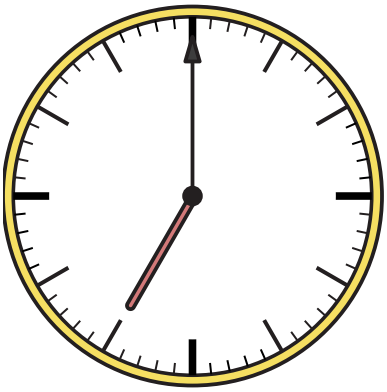

5)

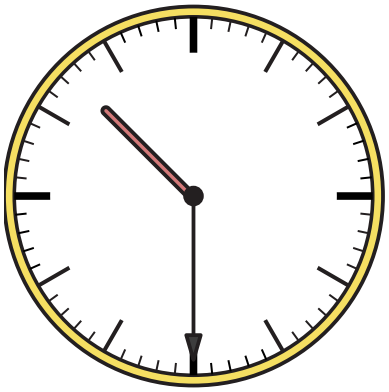

10:30

6) 2:15

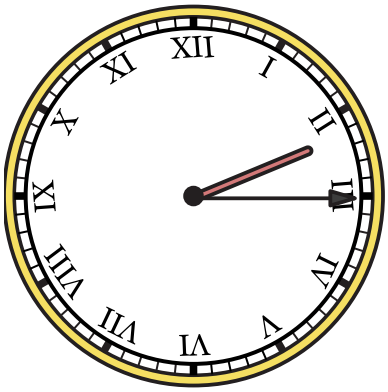

7) 7:45

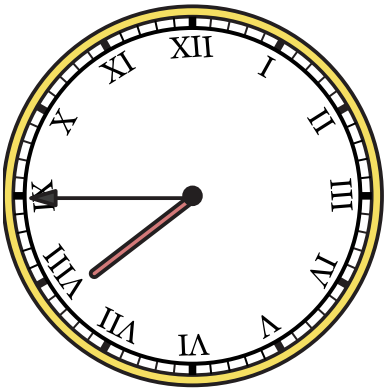

8) 9:30

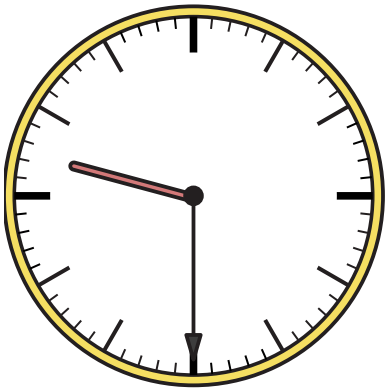

9) 1:15

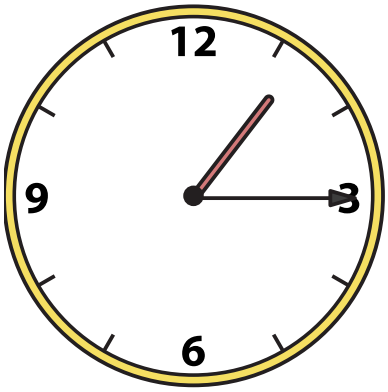

1-9	89	78	67	56	44	33	22	11	0