Disegna la lancetta delle ore e dei minuti sull'orologio in modo che rappresenti l'ora indicata.

1)

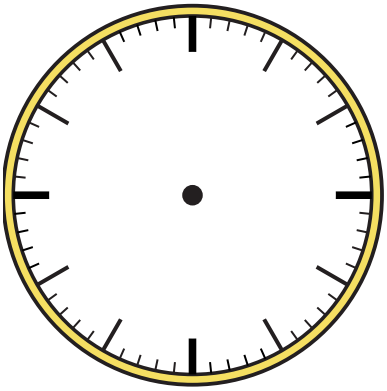

11:30

2) 7:45

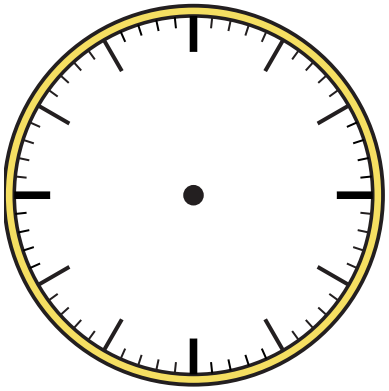

3) 8:00

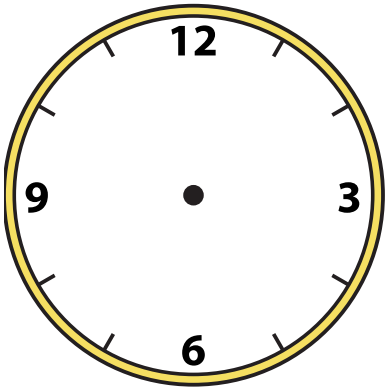

4)

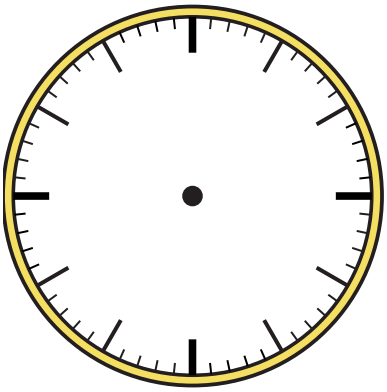

10:15

5) 8:45

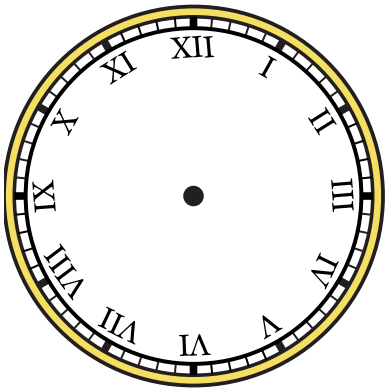

6) 2:00

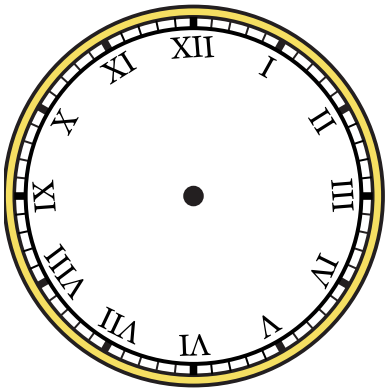

7)

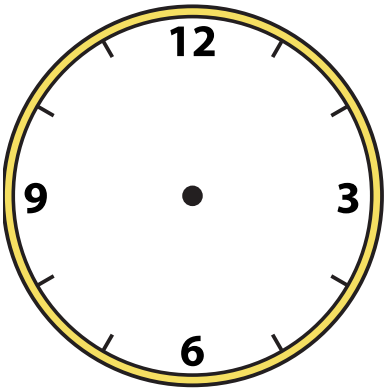

12:30

8)

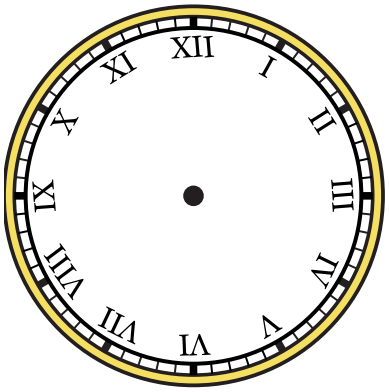

12:15

9)

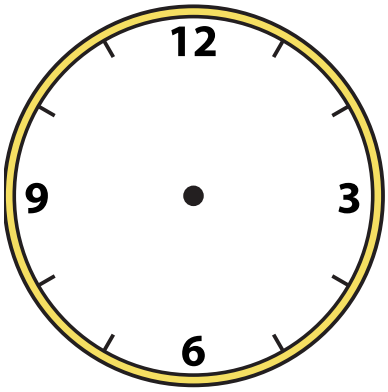

12:00

1-9	89	78	67	56	44	33	22	11	0

Disegna la lancetta delle ore e dei minuti sull'orologio in modo che rappresenti l'ora indicata.

1)

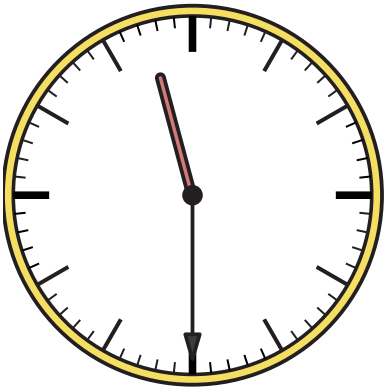

11:30

2) 7:45

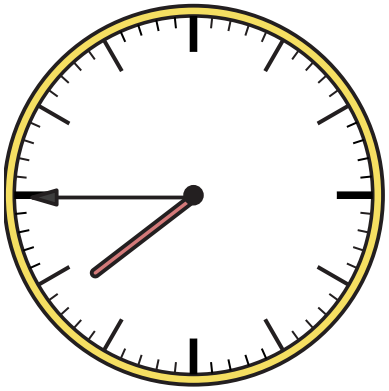

3) 8:00

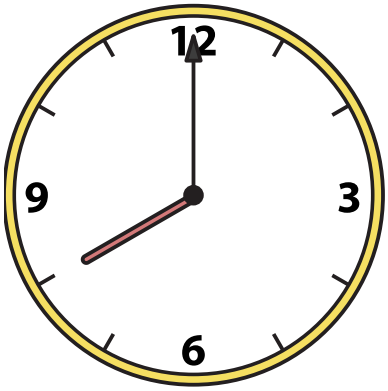

4)

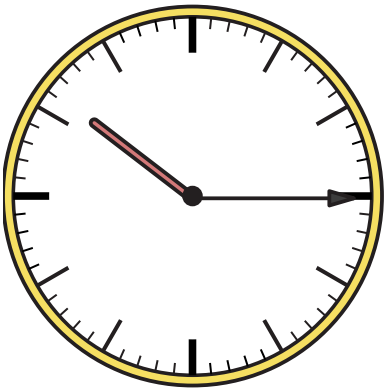

10:15

5) 8:45

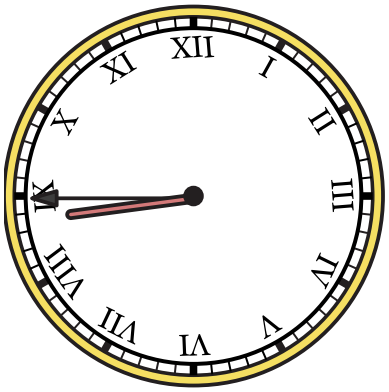

6) 2:00

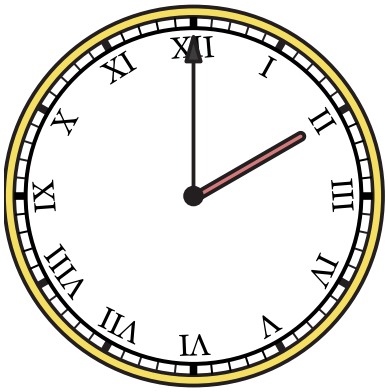

7)

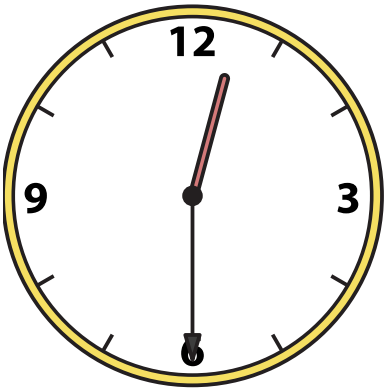

12:30

8)

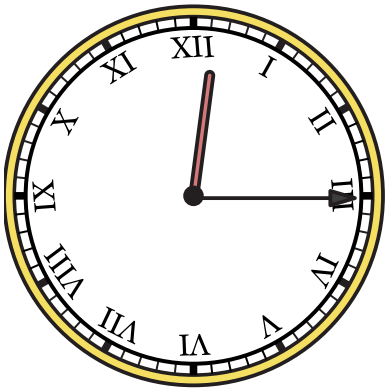

12:15

9)

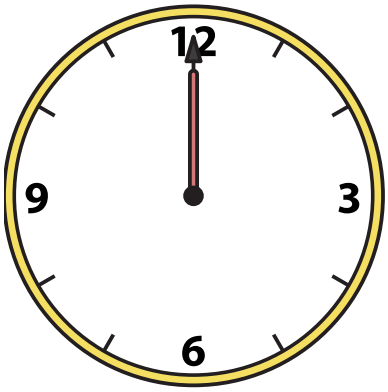

12:00

1-9	89	78	67	56	44	33	22	11	0