Creazione di orologi Nome:

Disegna la lancetta delle ore e dei minuti sull'orologio in modo che rappresenti l'ora indicata.

1) 8:30

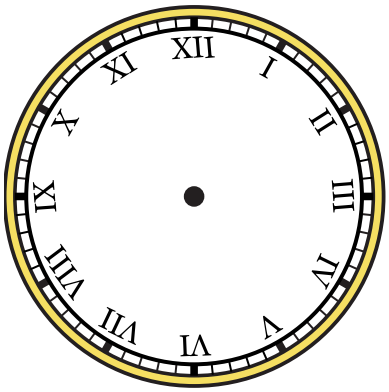

2)

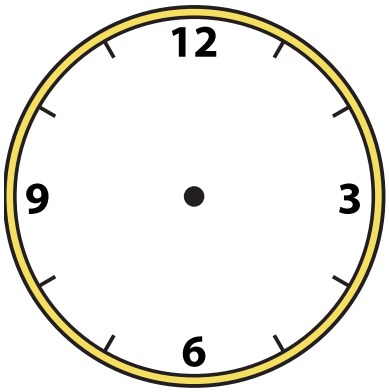

11:00

3) 9:15

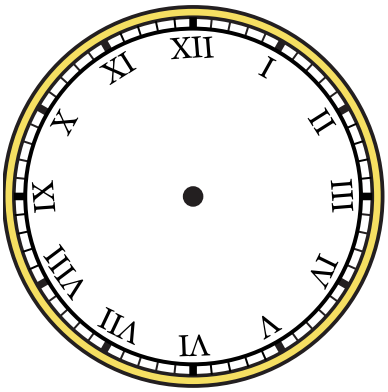

4)

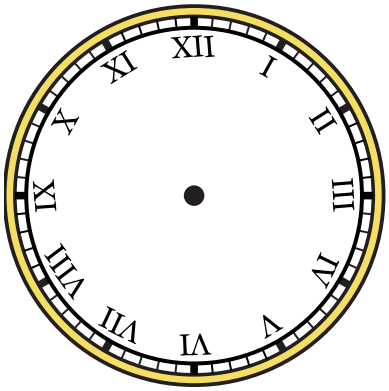

11:15

5) 2:00

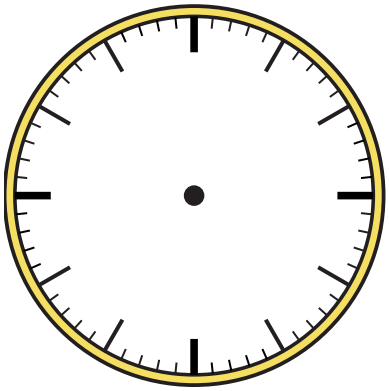

6) 1:30

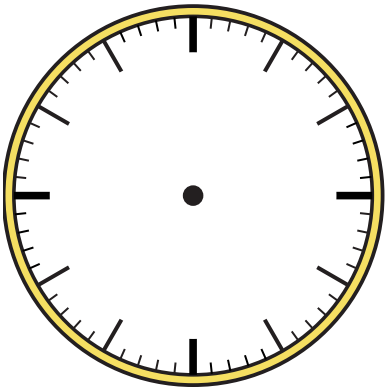

7) 6:45

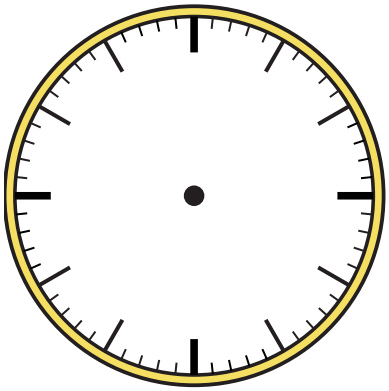

8)

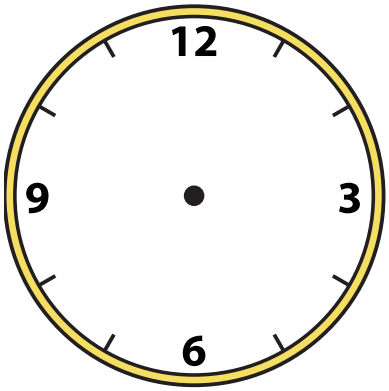

12:30

9) 9:00

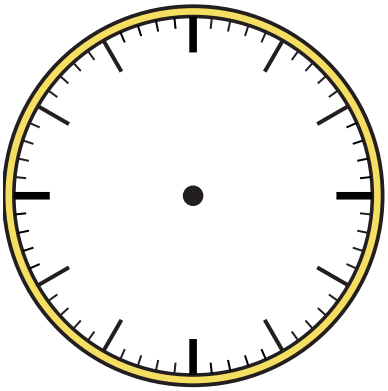

Creazione di orologi

Nome: **Soluzioni**

Disegna la lancetta delle ore e dei minuti sull'orologio in modo che rappresenti l'ora indicata.

1) 8:30

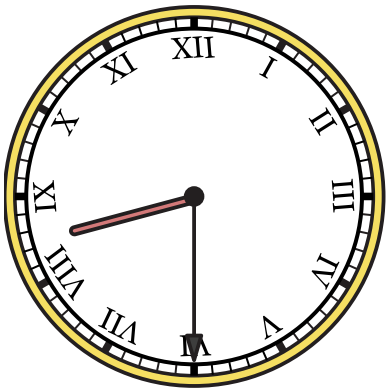

2)

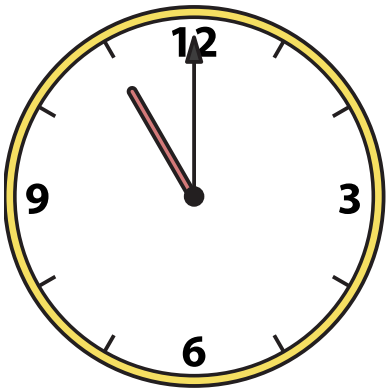

11:00

3) 9:15

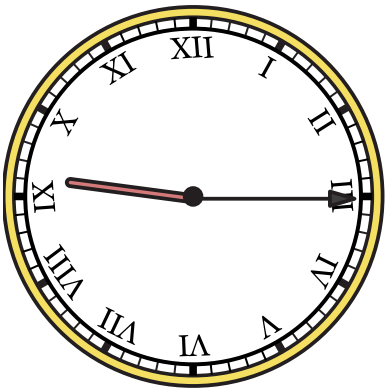

4)

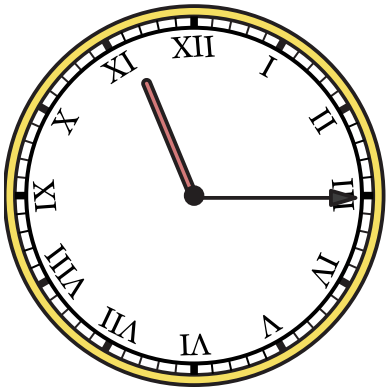

11:15

5) 2:00

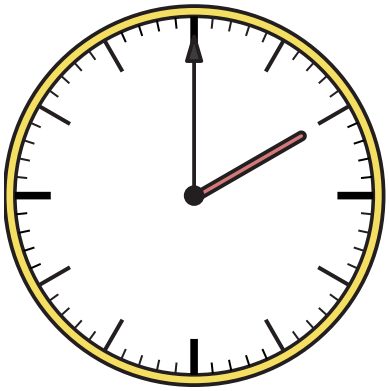

6) 1:30

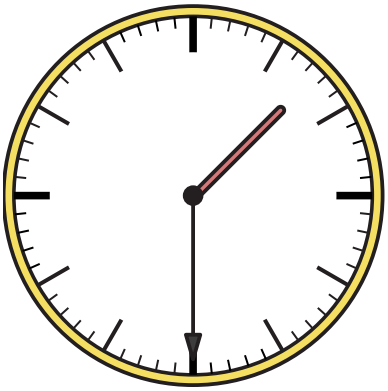

7) 6:45

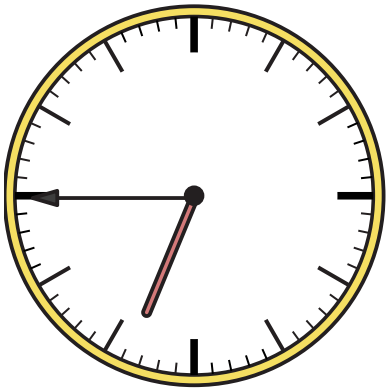

8)

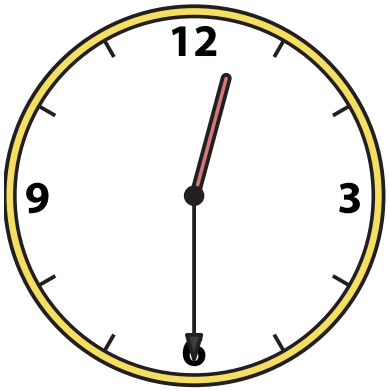

12:30

9) 9:00

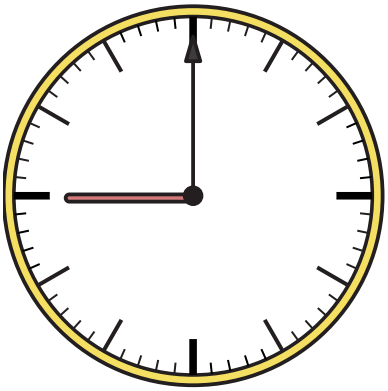