Identifica le forme irregolari

Nome:

Identifica il tipo di forma rappresentata.

1)

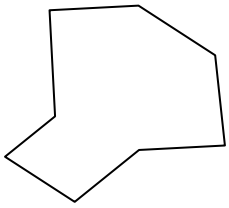

2)

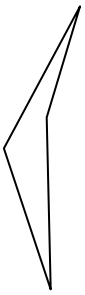

3)

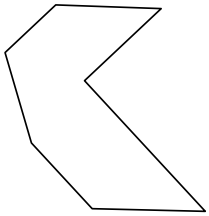

4)

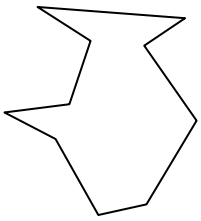

5)

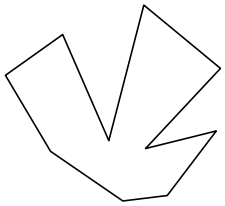

6)

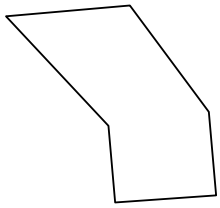

7)

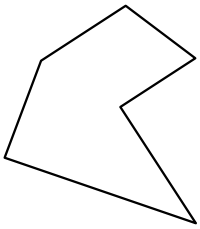

8)

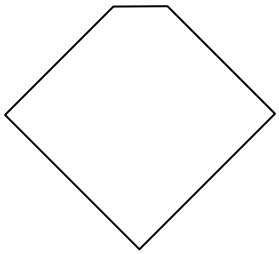

9)

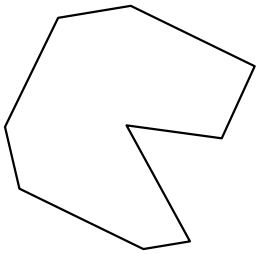

10)

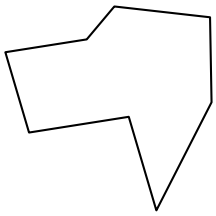

11)

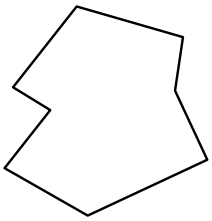

12)

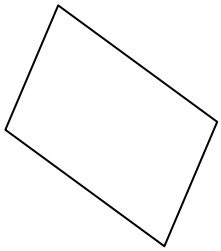

13)

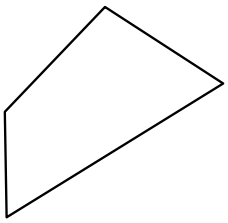

14)

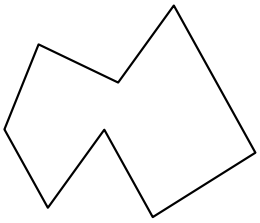

15)

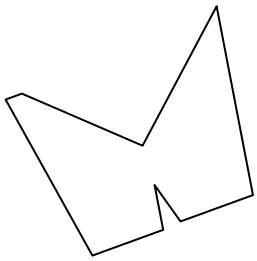

16)

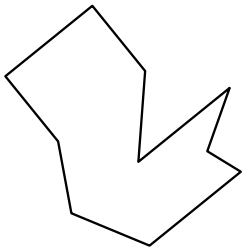

17)

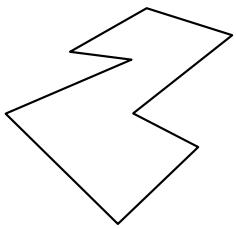

18)

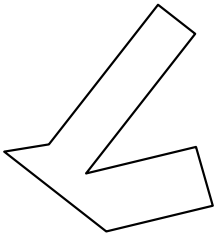

Risposte

1. _____
2. _____
3. _____
4. _____
5. _____
6. _____
7. _____
8. _____
9. _____
10. _____
11. _____
12. _____
13. _____
14. _____
15. _____
16. _____
17. _____
18. _____
19. _____
20. _____
21.

1-10	93	87	80	73	67	60	53	47	40	33
11-15	27	20	13	7	0					

Identifica le forme irregolari

Nome: **Soluzioni**

Identifica il tipo di forma rappresentata.

1)

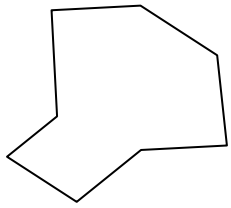

2)

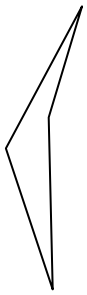

3)

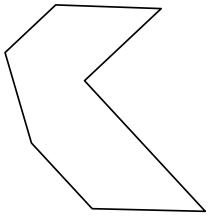

4)

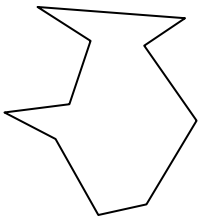

5)

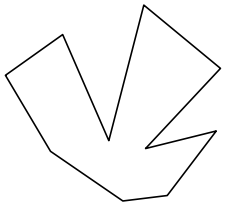

6)

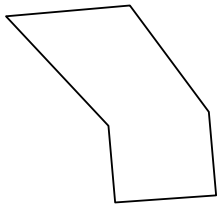

7)

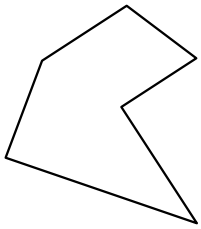

8)

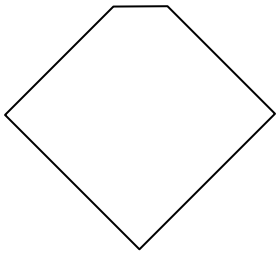

9)

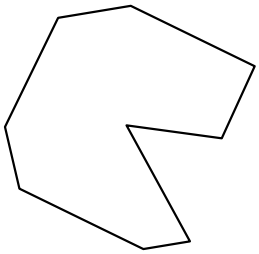

10)

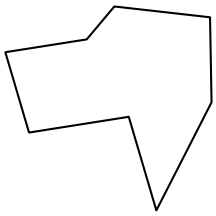

11)

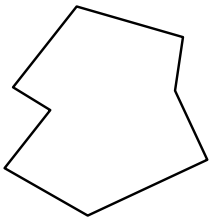

12)

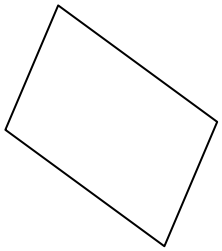

13)

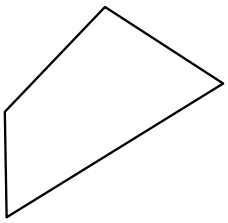

14)

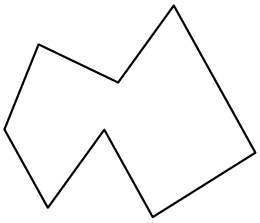

15)

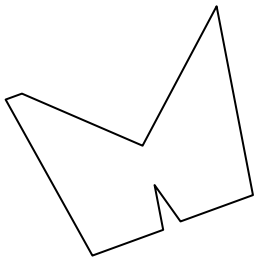

16)

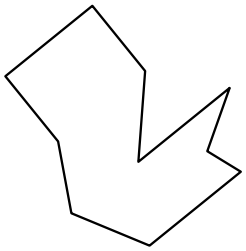

17)

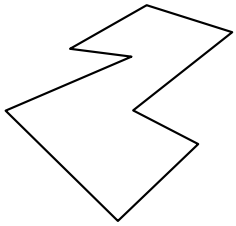

18)

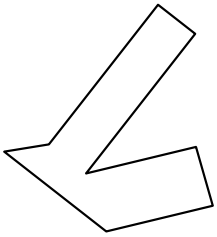

Risposte

1. Ottagono
2. Quadrilatero
3. Ettagono
4. Decagono
5. Decagono
6. Esagono
7. Esagono
8. Pentagono
9. Ennagono
10. Ottagono
11. Ottagono
12. Quadrilatero
13. Quadrilatero
14. Ottagono
15. Ennagono
16. Decagono
17. Ottagono
18. Ottagono
19. Quadrilatero
20. Ettagono
21. Ennagono

1-10	93	87	80	73	67	60	53	47	40	33
11-15	27	20	13	7	0					