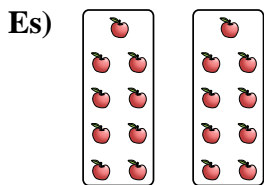





Determina come scriveresti ogni gruppo sotto forma di moltiplicazione.

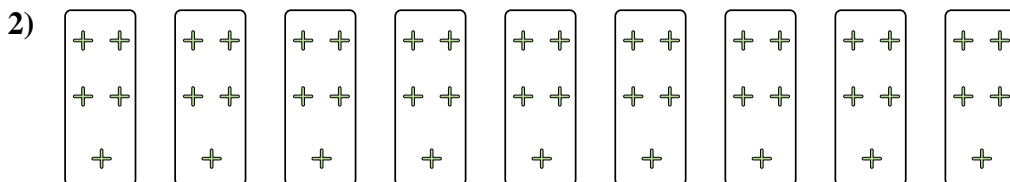
Risposte




Es. $2 \times 9 = 18$



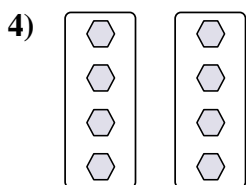
1. _____



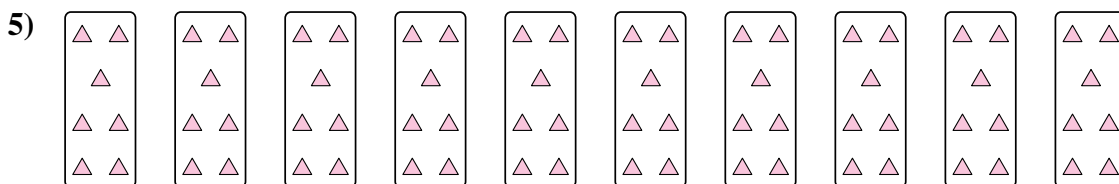
2. _____



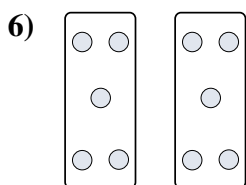
3. _____




4. _____



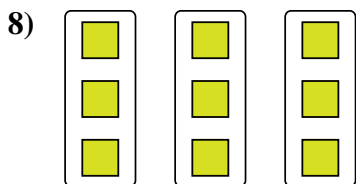
5. _____



6. _____



7. _____

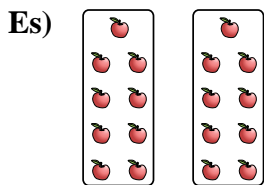


8. _____




Determina come scriveresti ogni gruppo sotto forma di moltiplicazione.

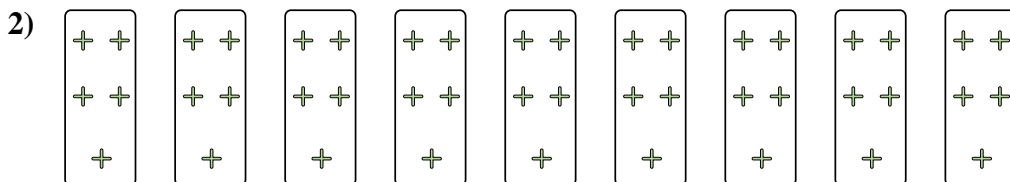
Risposte




Es. 2×9=18



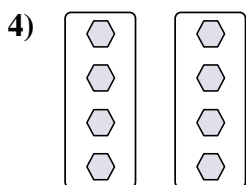
1. 6×9=54



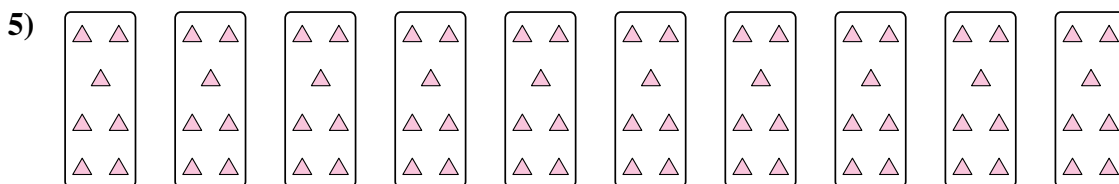
2. 9×5=45



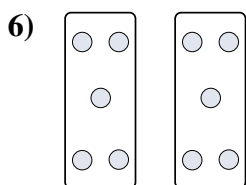
3. 4×5=20




4. 2×4=8



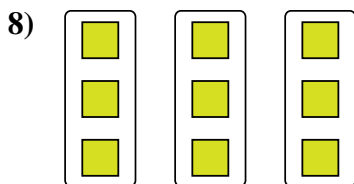
5. 10×7=70



6. 2×5=10



7. 8×6=48



8. 3×3=9