Divisioni sulla linea numerata Nome:

Usa la linea numerata per risolvere ogni problema. Il primo è un esempio.

1)

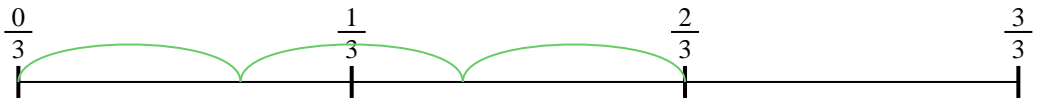

$\frac{2}{3}:3$

2)

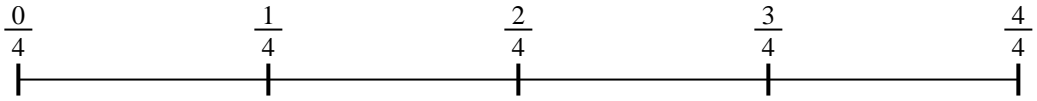

$\frac{3}{4}:2$

3)

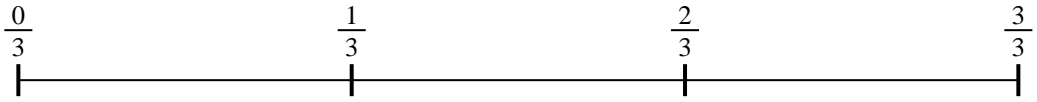

$\frac{2}{3}:5$

4)

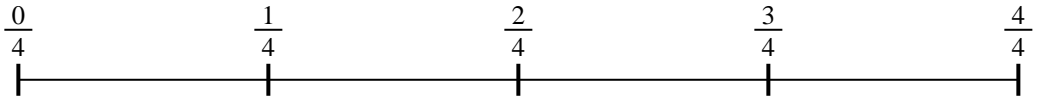

$\frac{3}{4}:6$

5)

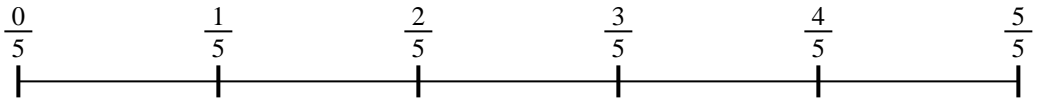

$\frac{4}{5}:3$

6)

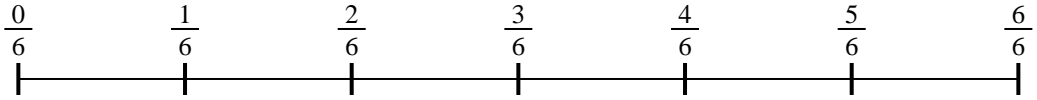

$\frac{4}{6}:2$

7)

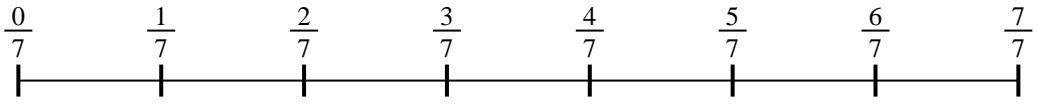

$\frac{3}{7}:4$

8)

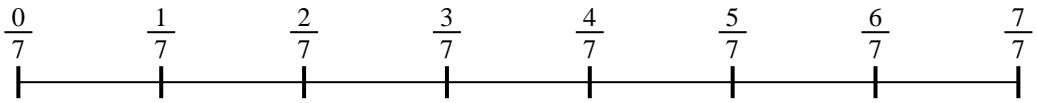

$\frac{6}{7}:3$

9)

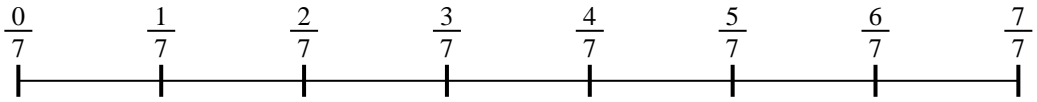

$\frac{3}{7}:5$

Risposte

1. _____
2. _____
3. _____
4. _____
5. _____
6. _____
7. _____
8. _____
9. _____

1-9	89	78	67	56	44	33	22	11	0

Divisioni sulla linea numerata Nome: **Soluzioni**

Usa la linea numerata per risolvere ogni problema. Il primo è un esempio.

1)

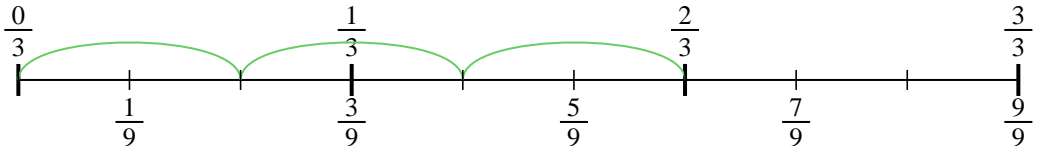

$\frac{2}{3}:3$

2)

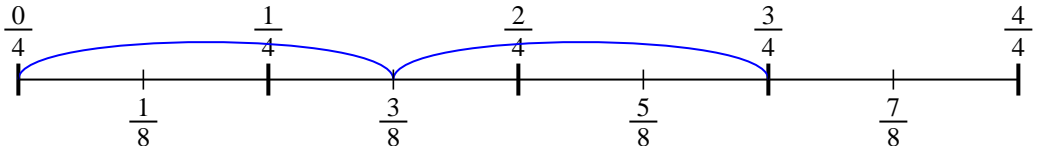

$\frac{3}{4}:2$

3)

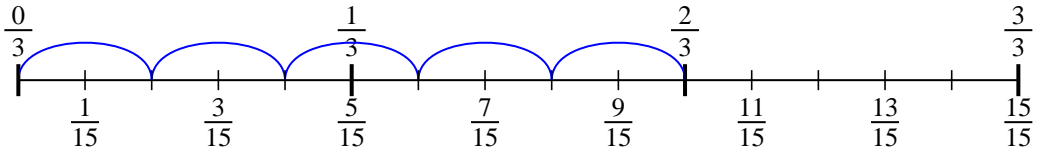

$\frac{2}{3}:5$

4)

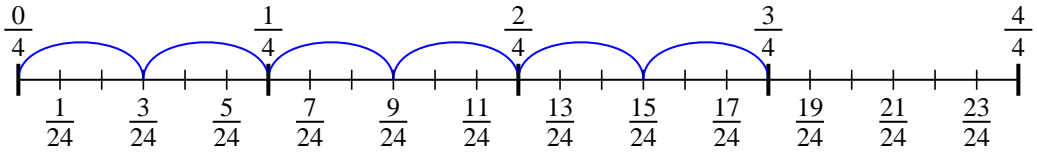

$\frac{3}{4}:6$

5)

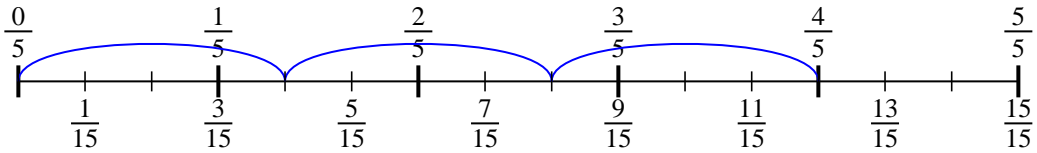

$\frac{4}{5}:3$

6)

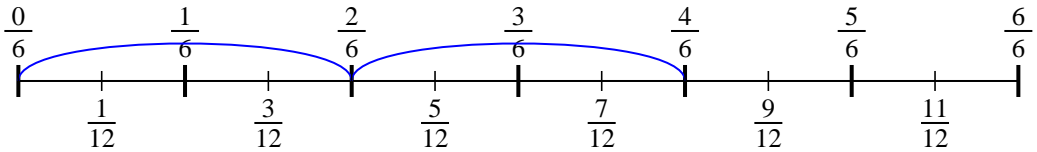

$\frac{4}{6}:2$

7)

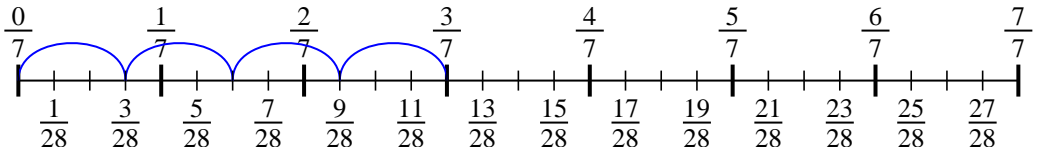

$\frac{3}{7}:4$

8)

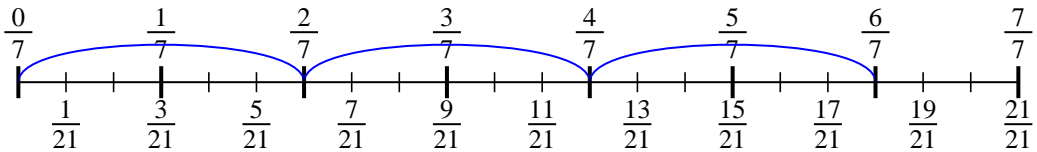

$\frac{6}{7}:3$

9)

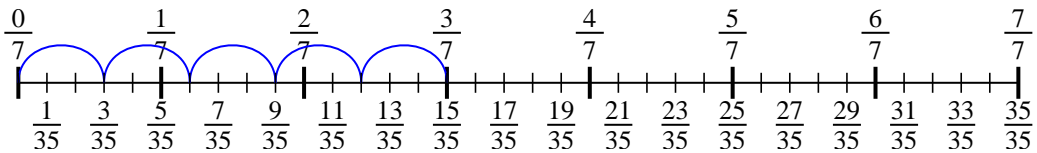

$\frac{3}{7}:5$

Risposte

1. $\frac{2}{9}$
2. $\frac{3}{8}$
3. $\frac{2}{15}$
4. $\frac{3}{24}$
5. $\frac{4}{15}$
6. $\frac{4}{12}$
7. $\frac{3}{28}$
8. $\frac{6}{21}$
9. $\frac{3}{35}$

1-9	89	78	67	56	44	33	22	11	0

Divisioni sulla linea numerata Nome:

Usa la linea numerata per risolvere ogni problema. Il primo è un esempio.

$^{3}/_{24}$	$^{2}/_{15}$	$^{3}/_{28}$	$^{2}/_{9}$
$^{6}/_{21}$	$^{4}/_{12}$	$^{3}/_{8}$	$^{3}/_{35}$
$^{4}/_{15}$			

1)

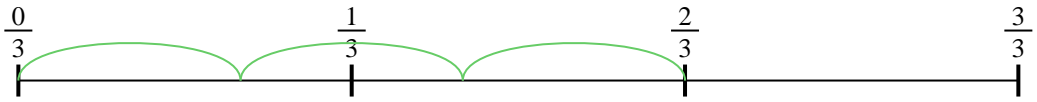

$^{2}/_{3}:3$

2)

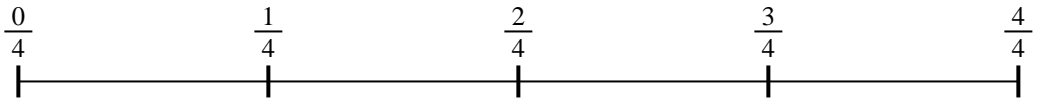

$^{3}/_{4}:2$

3)

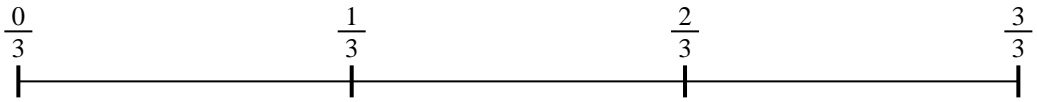

$^{2}/_{3}:5$

4)

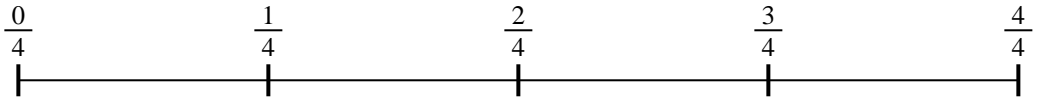

$^{3}/_{4}:6$

5)

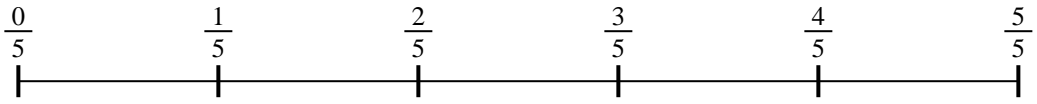

$^{4}/_{5}:3$

6)

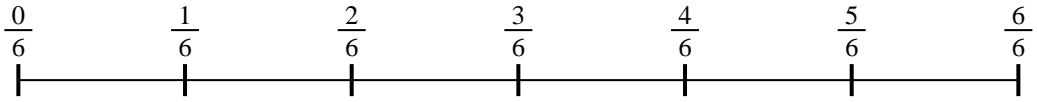

$^{4}/_{6}:2$

7)

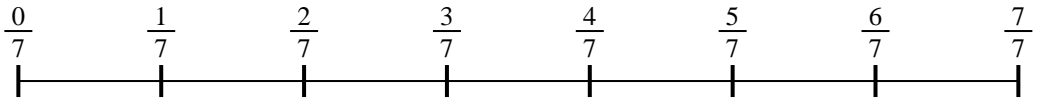

$^{3}/_{7}:4$

8)

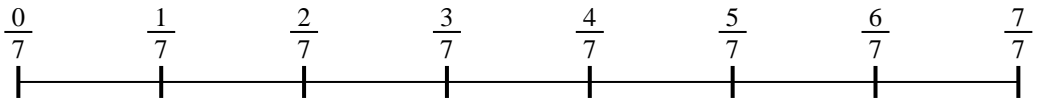

$^{6}/_{7}:3$

9)

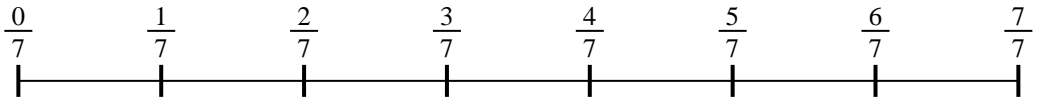

$^{3}/_{7}:5$

Risposte

1. _____
2. _____
3. _____
4. _____
5. _____
6. _____
7. _____
8. _____
9. _____

1-9	89	78	67	56	44	33	22	11	0