Nomi delle frazioni

Nome:

Determina quale lettera descrive la parte colorata.

1)

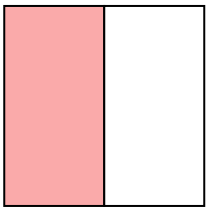

A. one-half
B. one-quarter
C. two-quarters

2)

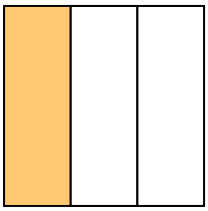

A. one-fourth
B. one-third
C. two-halves

3)

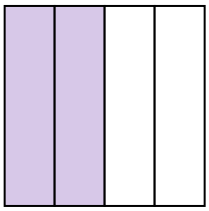

A. two-halves
B. two-quarters
C. three-fourths

4)

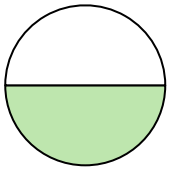

A. one-half
B. four-quarters
C. three-fourths

5)

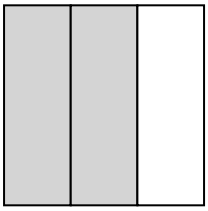

A. two-thirds
B. two-quarters
C. four-quarters

6)

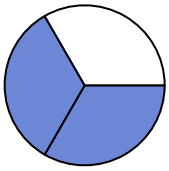

A. two-thirds
B. two-halves
C. one-quarter

7)

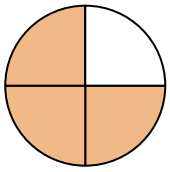

A. three-fourths
B. one-quarter
C. three-fourths

8)

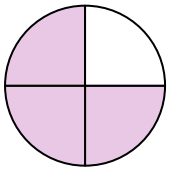

A. three-quarters
B. two-halves
C. four-quarters

9)

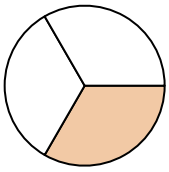

A. one-third
B. two-fourths
C. three-fourths

10)

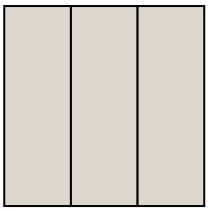

A. one-quarter
B. three-thirds
C. two-quarters

11)

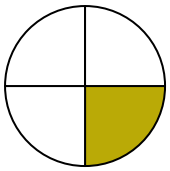

A. one-fourth
B. three-fourths
C. two-halves

12)

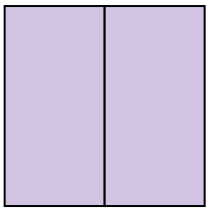

A. three-quarters
B. two-fourths
C. two-halves

Risposte

1. _____
2. _____
3. _____
4. _____
5. _____
6. _____
7. _____
8. _____
9. _____
10. _____
11. _____
12. _____

1-10	92	83	75	67	58	50	42	33	25	17
11-12	8	0								

Nomi delle frazioni

Nome: **Soluzioni**

Determina quale lettera descrive la parte colorata.

1)

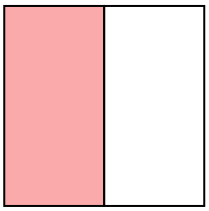

A. one-half
B. one-quarter
C. two-quarters

2)

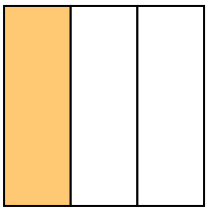

A. one-fourth
B. one-third
C. two-halves

3)

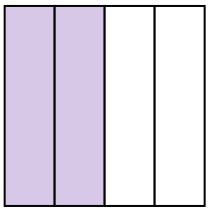

A. two-halves
B. two-quarters
C. three-fourths

4)

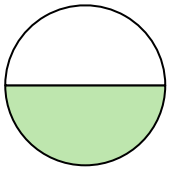

A. one-half
B. four-quarters
C. three-fourths

5)

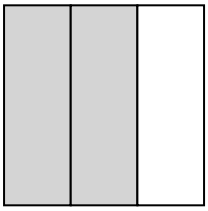

A. two-thirds
B. two-quarters
C. four-quarters

6)

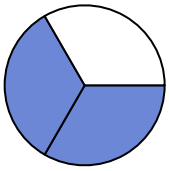

A. two-thirds
B. two-halves
C. one-quarter

7)

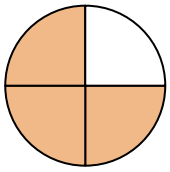

A. three-fourths
B. one-quarter
C. three-fourths

8)

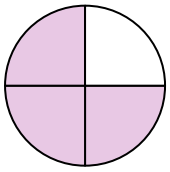

A. three-quarters
B. two-halves
C. four-quarters

9)

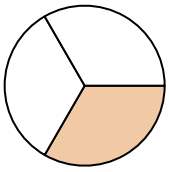

A. one-third
B. two-fourths
C. three-fourths

10)

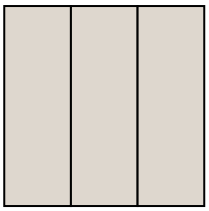

A. one-quarter
B. three-thirds
C. two-quarters

11)

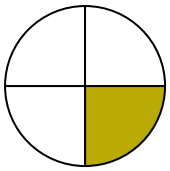

A. one-fourth
B. three-fourths
C. two-halves

12)

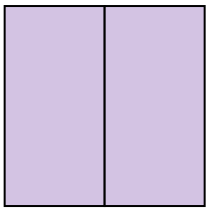

A. three-quarters
B. two-fourths
C. two-halves

Risposte

1. A
2. B
3. B
4. A
5. A
6. A
7. C
8. A
9. A
10. B
11. A
12. C

1-10	92	83	75	67	58	50	42	33	25	17
11-12	8	0								