Determina quale lettera descrive la parte colorata.

1)

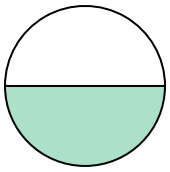

A. two-fourths
B. one-half
C. one-fourth

2)

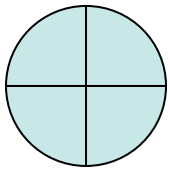

A. two-halves
B. three-fourths
C. one-half

3)

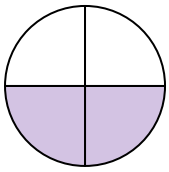

A. two-fourths
B. three-fourths
C. one-quarter

4)

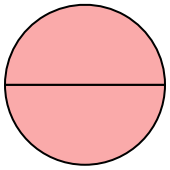

A. four-quarters
B. two-quarters
C. two-halves

5)

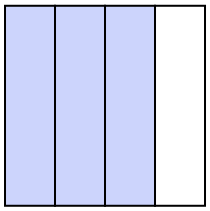

A. three-fourths
B. two-fourths
C. three-fourths

6)

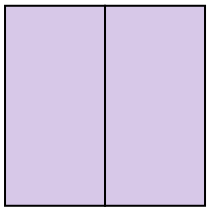

A. one-fourth
B. two-halves
C. one-half

7)

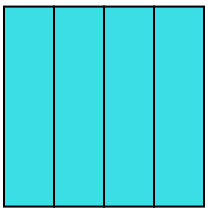

A. two-fourths
B. four-quarters
C. three-quarters

8)

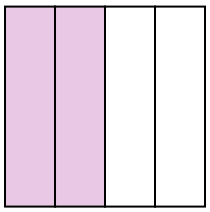

A. one-half
B. two-fourths
C. three-quarters

9)

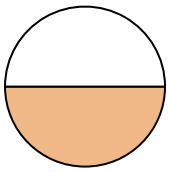

A. two-halves
B. two-fourths
C. one-half

Risposte

1. _____
2. _____
3. _____
4. _____
5. _____
6. _____
7. _____
8. _____
9. _____

1-9	89	78	67	56	44	33	22	11	0

Determina quale lettera descrive la parte colorata.

1)

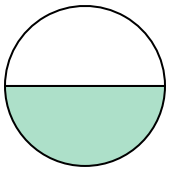

A. two-fourths
B. one-half
C. one-fourth

2)

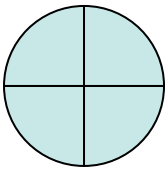

A. two-halves
B. three-fourths
C. one-half

3)

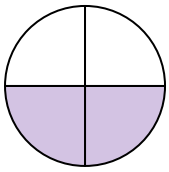

A. two-fourths
B. three-fourths
C. one-quarter

4)

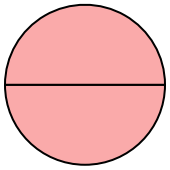

A. four-quarters
B. two-quarters
C. two-halves

5)

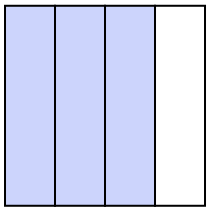

A. three-fourths
B. two-fourths
C. three-fourths

6)

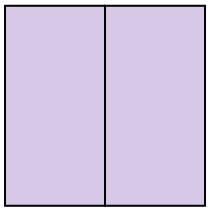

A. one-fourth
B. two-halves
C. one-half

7)

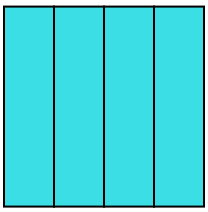

A. two-fourths
B. four-quarters
C. three-quarters

8)

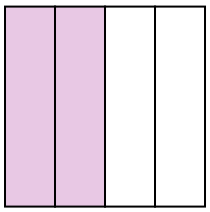

A. one-half
B. two-fourths
C. three-quarters

9)

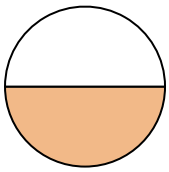

A. two-halves
B. two-fourths
C. one-half

Risposte

1. B
2. B
3. A
4. C
5. A
6. B
7. B
8. B
9. C

1-9	89	78	67	56	44	33	22	11	0