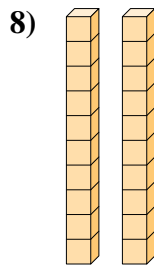
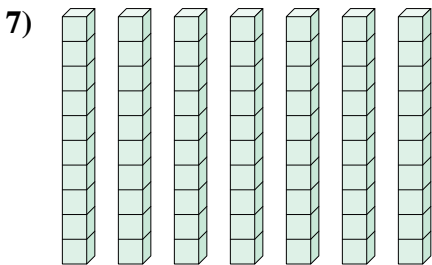
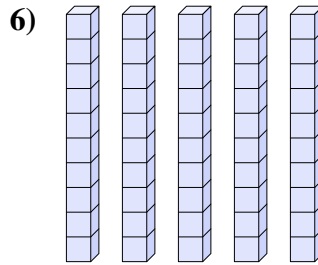
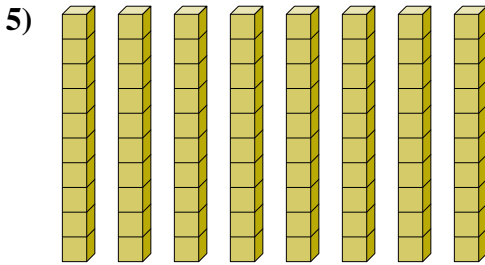
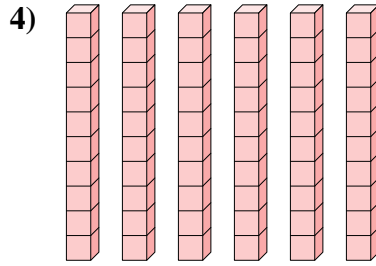


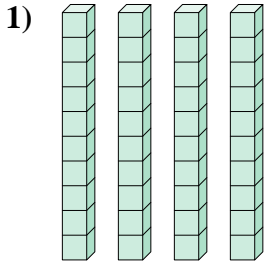




Determina la quantità dei gruppi di dieci. Poi trova la quantità dei quadrati più piccoli



Risposte

1. _____

2. _____

3. _____

4. _____

5. _____

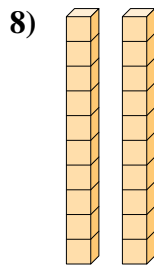
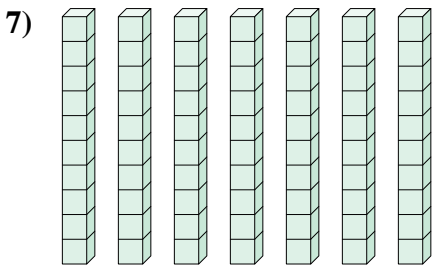
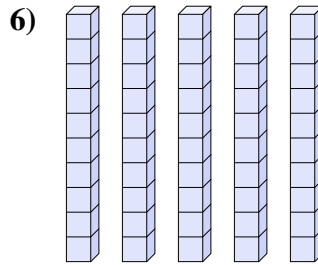
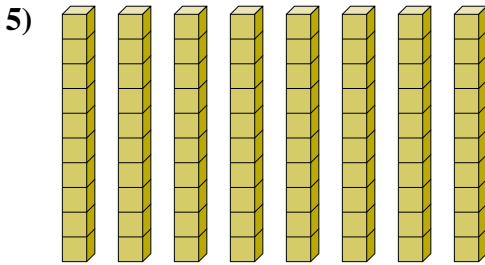
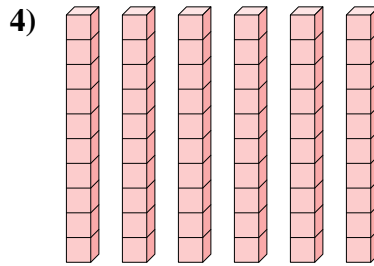


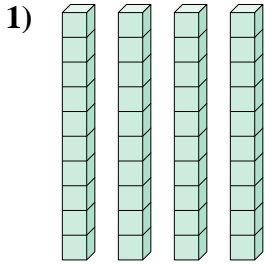
6. _____

7. _____

8. _____



Determina la quantità dei gruppi di dieci. Poi trova la quantità dei quadrati più piccoli



Risposte

1. 4 40

2. 3 30

3. 9 90

4. 6 60

5. 8 80

6. 5 50

7. 7 70

8. 2 20