Riscrivi i problemi con le moltiplicazioni Nome:

Determina come scriveresti ogni gruppo sotto forma di moltiplicazione.

Es)

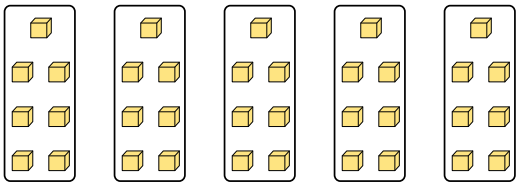

1)

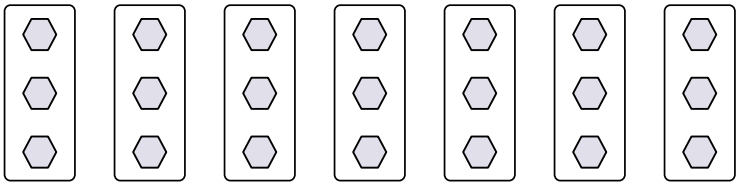

2)

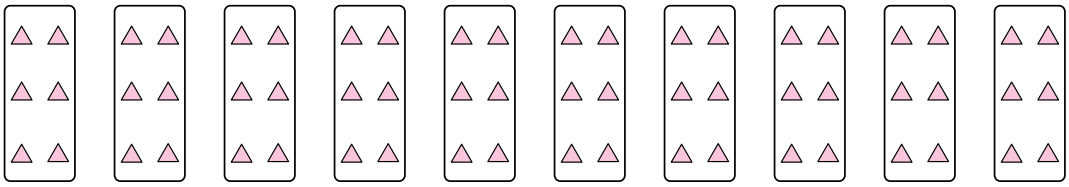

3)

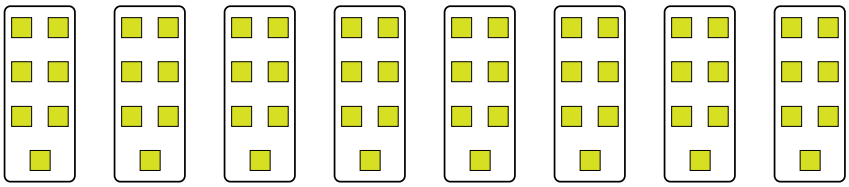

4)

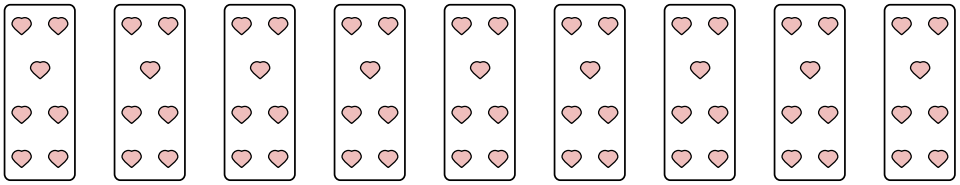

5)

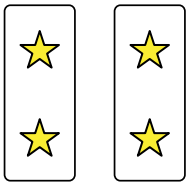

6)

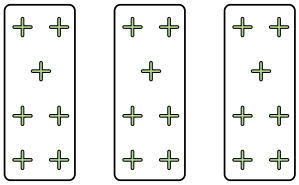

7)

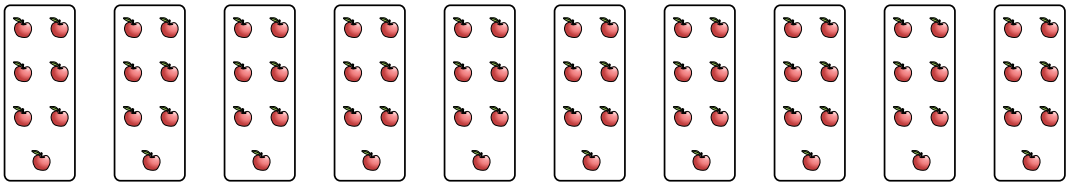

8)

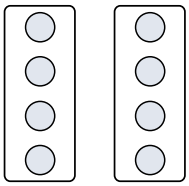

Risposte

Es. 5×7=35

1. _____

2. _____

3. _____

4. _____

5. _____

6. _____

7. _____

8. _____

Riscrivi i problemi con le moltiplicazioni Nome: **Soluzioni**

Determina come scriveresti ogni gruppo sotto forma di moltiplicazione.

Es)

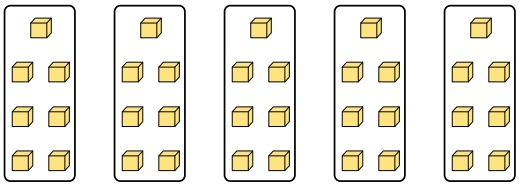

1)

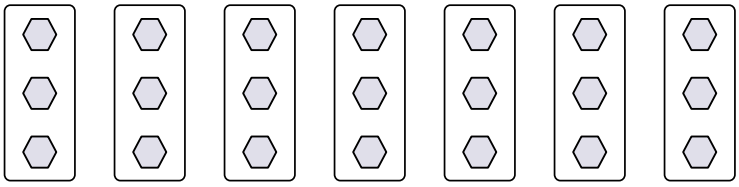

2)

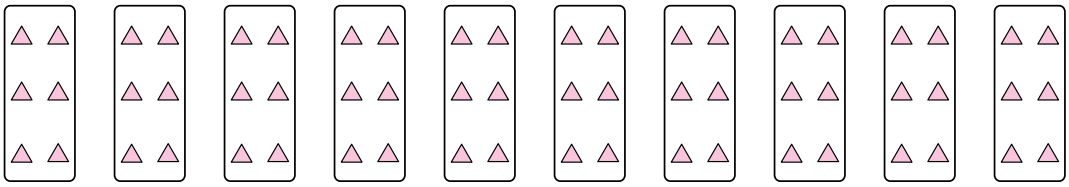

3)

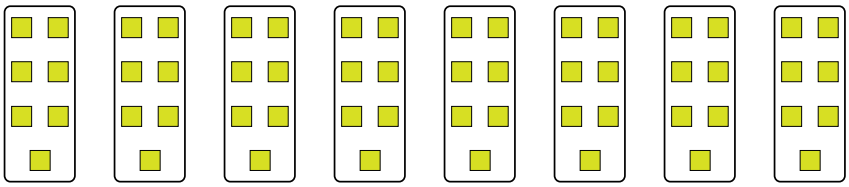

4)

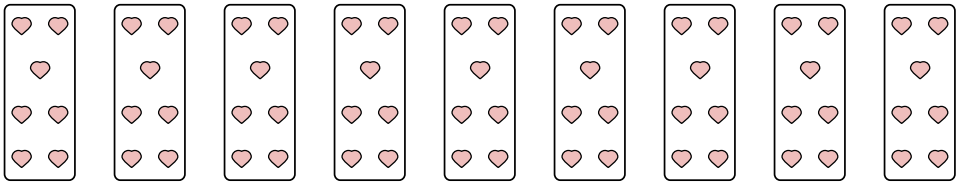

5)

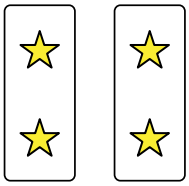

6)

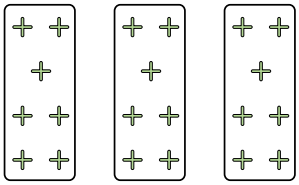

7)

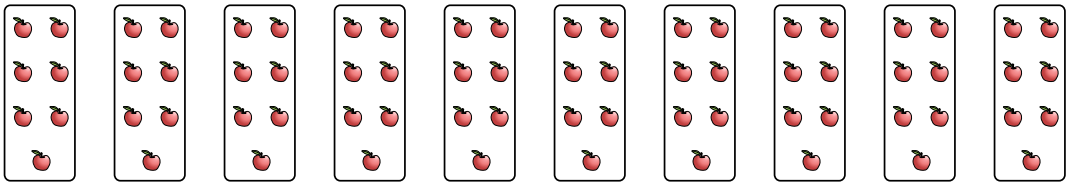

8)

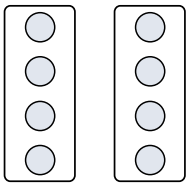

Risposte

Es. 5×7=35

1. 7×3=21
2. 10×6=60
3. 8×7=56
4. 9×7=63
5. 2×2=4
6. 3×7=21
7. 10×7=70
8. 2×4=8