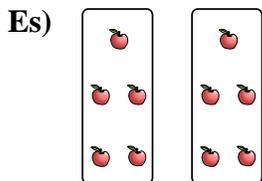
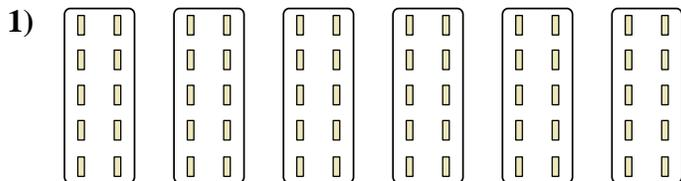


Determina come scriveresti ogni gruppo sotto forma di moltiplicazione.

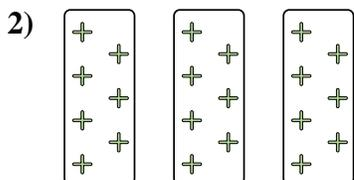
**Risposte**




Es.  $2 \times 5 = 10$



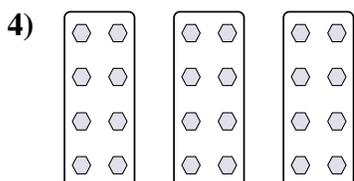
1. \_\_\_\_\_



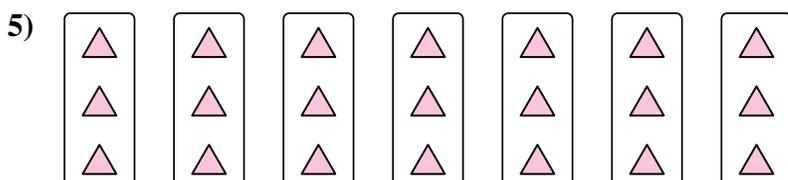
2. \_\_\_\_\_



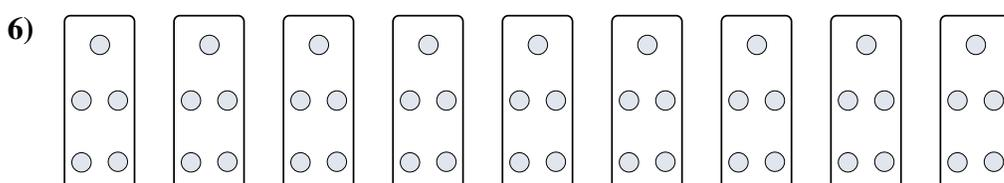
3. \_\_\_\_\_




4. \_\_\_\_\_



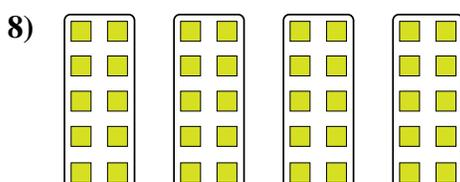
5. \_\_\_\_\_



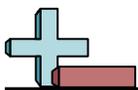
6. \_\_\_\_\_



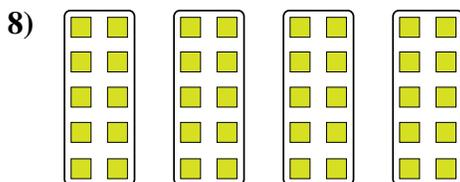

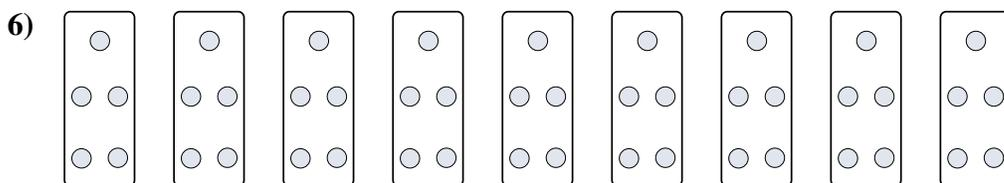
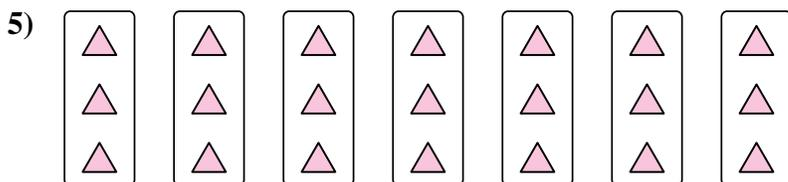
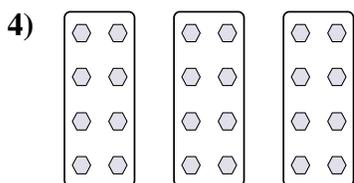

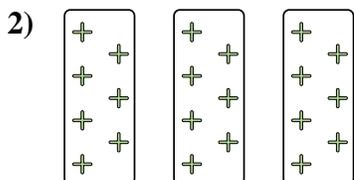
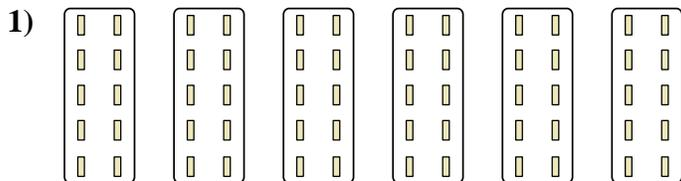
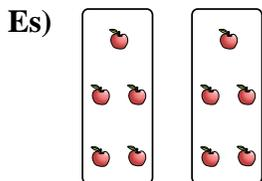
7. \_\_\_\_\_



8. \_\_\_\_\_



Determina come scriveresti ogni gruppo sotto forma di moltiplicazione.



**Risposte**

Es. 2×5=10

1. 6×10=60

2. 3×7=21

3. 10×3=30

4. 3×8=24

5. 7×3=21

6. 9×5=45

7. 9×6=54

8. 4×10=40