Nomi delle frazioni

Nome:

Determina quale lettera descrive la parte colorata.

1)

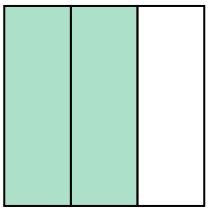

A. two-halves
B. two-thirds
C. one-quarter

2)

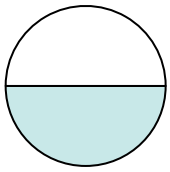

A. one-fourth
B. two-quarters
C. one-half

3)

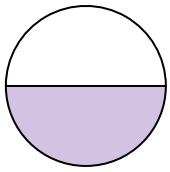

A. two-fourths
B. one-half
C. two-halves

4)

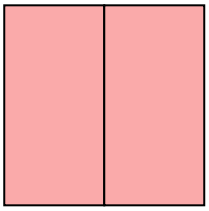

A. two-halves
B. two-quarters
C. one-half

5)

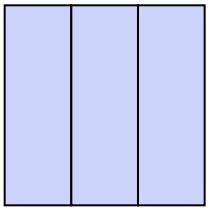

A. three-fourths
B. three-thirds
C. one-fourth

6)

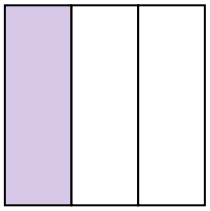

A. two-halves
B. one-third
C. one-quarter

7)

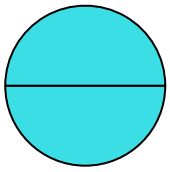

A. three-fourths
B. one-half
C. two-halves

8)

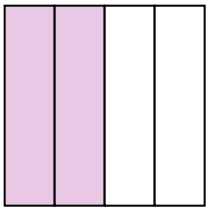

A. three-quarters
B. two-quarters
C. two-halves

9)

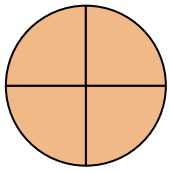

A. one-half
B. three-fourths
C. two-fourths

10)

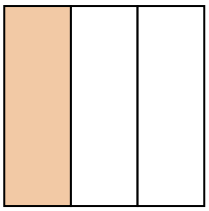

A. one-third
B. one-half
C. two-halves

11)

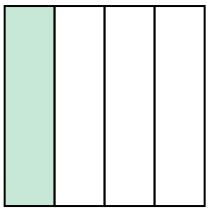

A. three-quarters
B. two-halves
C. one-quarter

12)

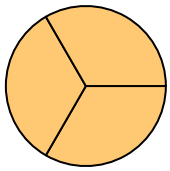

A. three-thirds
B. two-halves
C. one-half

Risposte

1. _____
2. _____
3. _____
4. _____
5. _____
6. _____
7. _____
8. _____
9. _____
10. _____
11. _____
12. _____

1-10	92	83	75	67	58	50	42	33	25	17
11-12	8	0								

Nomi delle frazioni

Nome: **Soluzioni**

Determina quale lettera descrive la parte colorata.

1)

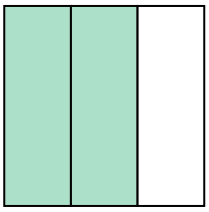

A. two-halves
B. two-thirds
C. one-quarter

2)

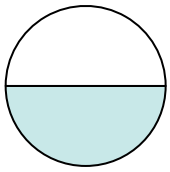

A. one-fourth
B. two-quarters
C. one-half

3)

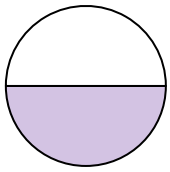

A. two-fourths
B. one-half
C. two-halves

4)

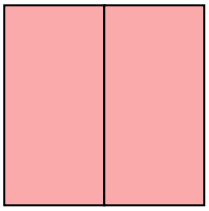

A. two-halves
B. two-quarters
C. one-half

5)

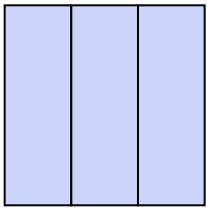

A. three-fourths
B. three-thirds
C. one-fourth

6)

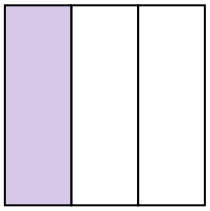

A. two-halves
B. one-third
C. one-quarter

7)

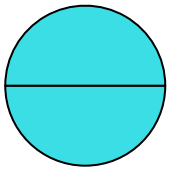

A. three-fourths
B. one-half
C. two-halves

8)

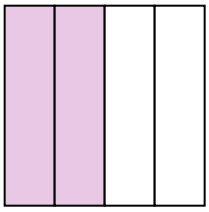

A. three-quarters
B. two-quarters
C. two-halves

9)

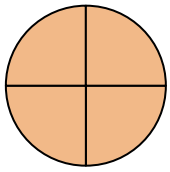

A. one-half
B. three-fourths
C. two-fourths

10)

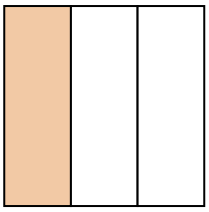

A. one-third
B. one-half
C. two-halves

11)

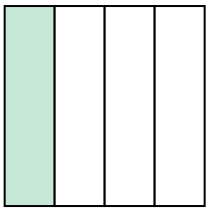

A. three-quarters
B. two-halves
C. one-quarter

12)

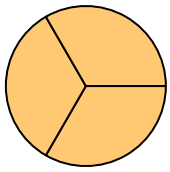

A. three-thirds
B. two-halves
C. one-half

Risposte

1. B
2. C
3. B
4. A
5. B
6. B
7. C
8. B
9. B
10. A
11. C
12. A

1-10	92	83	75	67	58	50	42	33	25	17
11-12	8	0								