Nomi delle frazioni

Nome:

Determina quale lettera descrive la parte colorata.

1)

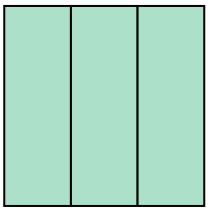

A. three-quarters
B. three-thirds
C. two-halves

2)

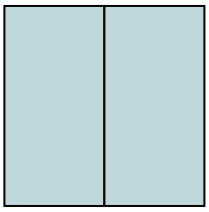

A. three-fourths
B. two-halves
C. two-fourths

3)

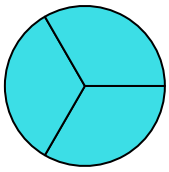

A. three-fourths
B. two-quarters
C. three-thirds

4)

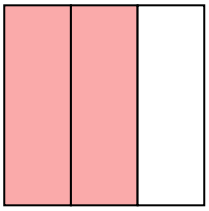

A. two-thirds
B. four-quarters
C. one-fourth

5)

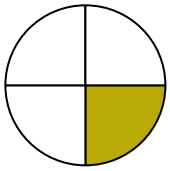

A. two-fourths
B. one-quarter
C. two-halves

6)

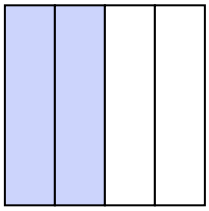

A. one-quarter
B. one-half
C. two-fourths

7)

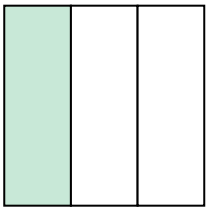

A. four-quarters
B. one-third
C. one-quarter

8)

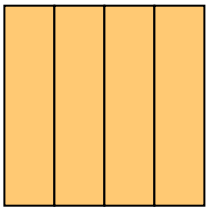

A. four-quarters
B. one-half
C. two-halves

9)

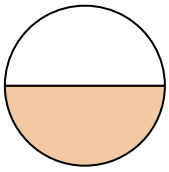

A. one-fourth
B. two-halves
C. one-half

10)

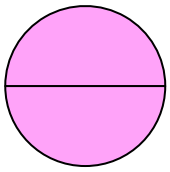

A. four-quarters
B. two-halves
C. three-fourths

11)

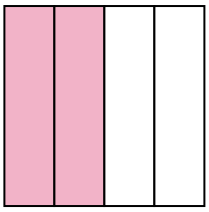

A. two-quarters
B. one-quarter
C. three-fourths

12)

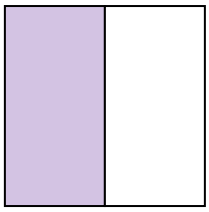

A. three-fourths
B. one-half
C. three-quarters

Risposte

1. _____
2. _____
3. _____
4. _____
5. _____
6. _____
7. _____
8. _____
9. _____
10. _____
11. _____
12. _____

1-10	92	83	75	67	58	50	42	33	25	17
11-12	8	0								

Nomi delle frazioni

Nome: **Soluzioni**

Determina quale lettera descrive la parte colorata.

1)

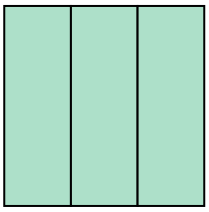

A. three-quarters
B. three-thirds
C. two-halves

2)

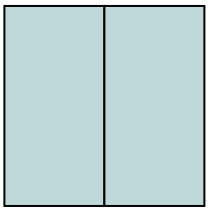

A. three-fourths
B. two-halves
C. two-fourths

3)

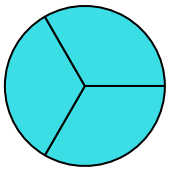

A. three-fourths
B. two-quarters
C. three-thirds

4)

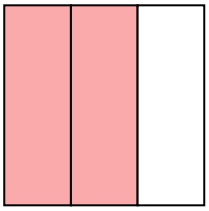

A. two-thirds
B. four-quarters
C. one-fourth

5)

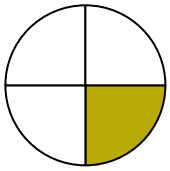

A. two-fourths
B. one-quarter
C. two-halves

6)

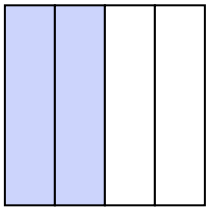

A. one-quarter
B. one-half
C. two-fourths

7)

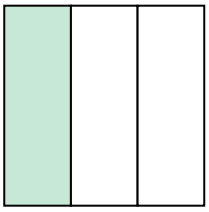

A. four-quarters
B. one-third
C. one-quarter

8)

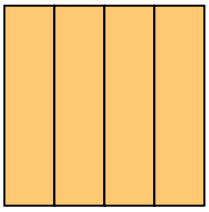

A. four-quarters
B. one-half
C. two-halves

9)

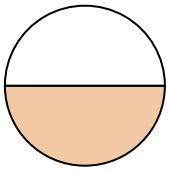

A. one-fourth
B. two-halves
C. one-half

10)

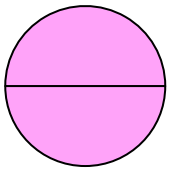

A. four-quarters
B. two-halves
C. three-fourths

11)

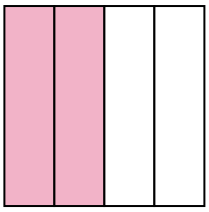

A. two-quarters
B. one-quarter
C. three-fourths

12)

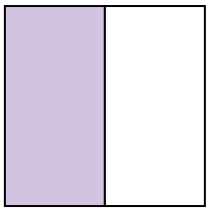

A. three-fourths
B. one-half
C. three-quarters

Risposte

1. B
2. B
3. C
4. A
5. B
6. C
7. B
8. A
9. C
10. B
11. A
12. B

1-10	92	83	75	67	58	50	42	33	25	17
11-12	8	0								