Moltiplicare le frazioni unitarie con la linea dei numeri Nome:

Usa la linea dei numeri per risolvere.

1)

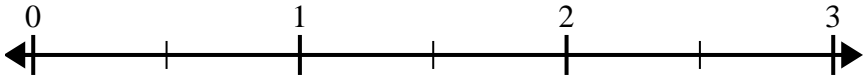

$5 \times \frac{1}{2} =$

2)

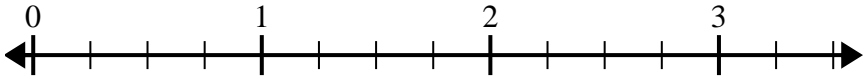

$9 \times \frac{1}{4} =$

3)

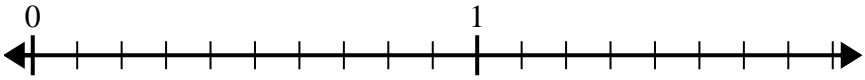

$8 \times \frac{1}{10} =$

4)

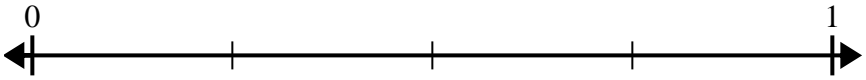

$2 \times \frac{1}{4} =$

5)

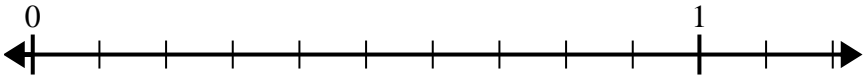

$5 \times \frac{1}{10} =$

6)

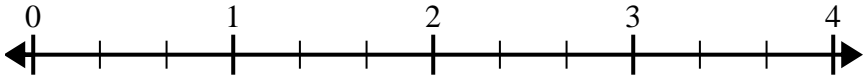

$7 \times \frac{1}{3} =$

7)

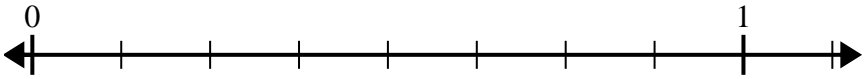

$\frac{1}{8} \times 4 =$

8)

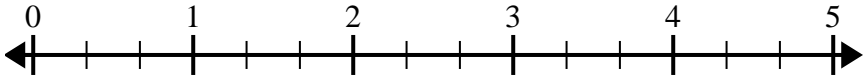

$6 \times \frac{1}{3} =$

9)

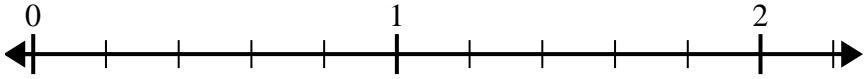

$5 \times \frac{1}{5} =$

10)

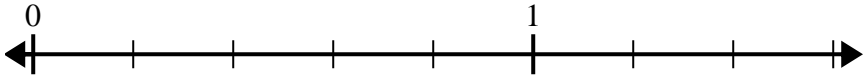

$6 \times \frac{1}{5} =$

Risposte

1. _____
2. _____
3. _____
4. _____
5. _____
6. _____
7. _____
8. _____
9. _____
10. _____

1-10	90	80	70	60	50	40	30	20	10	0

Moltiplicare le frazioni unitarie con la linea dei numeri Nome: **Soluzioni**

Usa la linea dei numeri per risolvere.

1)

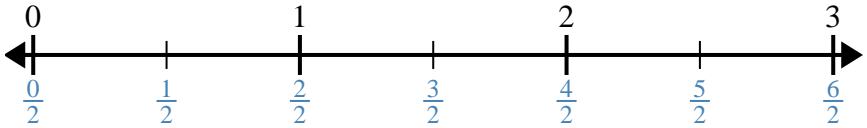

$5 \times \frac{1}{2} = 2\frac{1}{2}$

2)

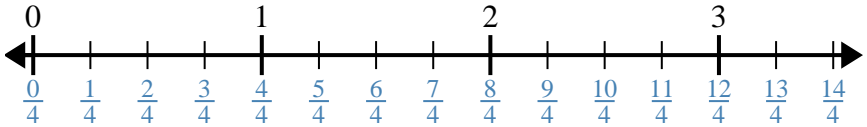

$9 \times \frac{1}{4} = 2\frac{1}{4}$

3)

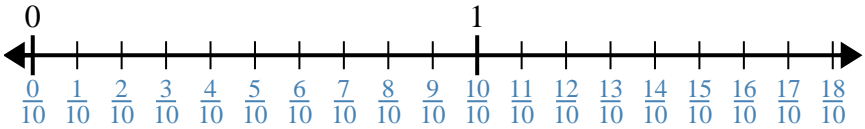

$8 \times \frac{1}{10} = \frac{8}{10}$

4)

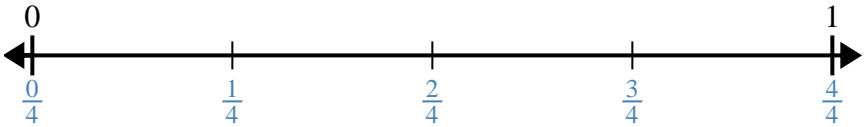

$2 \times \frac{1}{4} = \frac{2}{4}$

5)

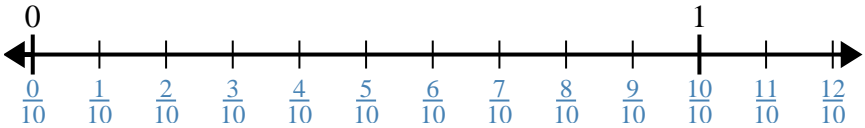

$5 \times \frac{1}{10} = \frac{5}{10}$

6)

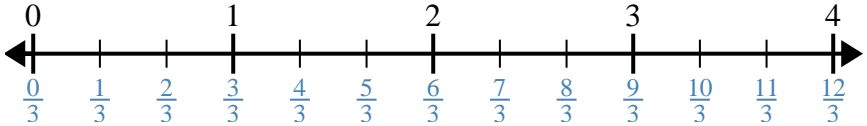

$7 \times \frac{1}{3} = 2\frac{1}{3}$

7)

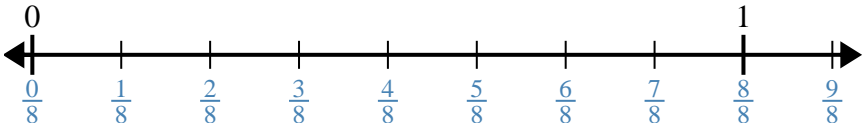

$\frac{1}{8} \times 4 = \frac{4}{8}$

8)

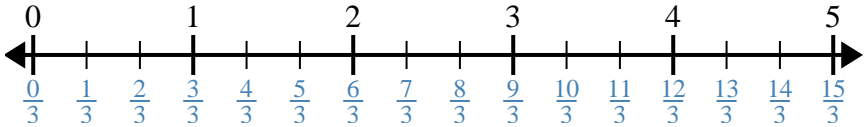

$6 \times \frac{1}{3} = 2\frac{0}{3}$

9)

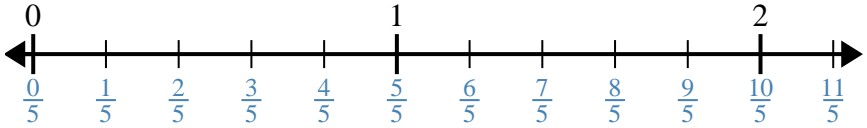

$5 \times \frac{1}{5} = 1\frac{0}{5}$

10)

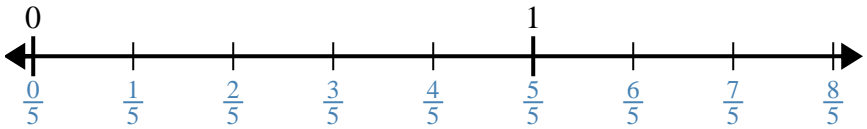

$6 \times \frac{1}{5} = 1\frac{1}{5}$

Risposte

1. $2\frac{1}{2}$
2. $2\frac{1}{4}$
3. $\frac{8}{10}$
4. $\frac{2}{4}$
5. $\frac{5}{10}$
6. $2\frac{1}{3}$
7. $\frac{4}{8}$
8. $2\frac{0}{3}$
9. $1\frac{0}{5}$
10. $1\frac{1}{5}$

1-10	90	80	70	60	50	40	30	20	10	0

Moltiplicare le frazioni unitarie con la linea dei numeri Nome:

Usa la linea dei numeri per risolvere.

$^{4}/_{8}$	$2^{1}/_{2}$	$1^{1}/_{5}$	$2^{1}/_{4}$
$2^{0}/_{3}$	$^{8}/_{10}$	$1^{0}/_{5}$	$2^{1}/_{3}$
$^{5}/_{10}$	$^{2}/_{4}$		

1)

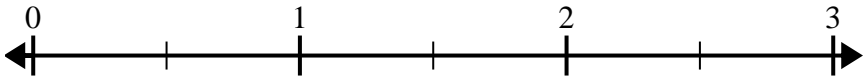

$5 \times \frac{1}{2} =$

2)

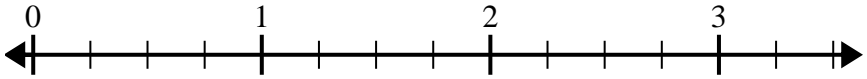

$9 \times \frac{1}{4} =$

3)

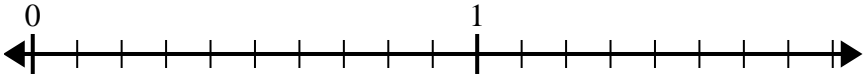

$8 \times \frac{1}{10} =$

4)

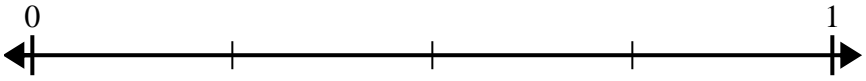

$2 \times \frac{1}{4} =$

5)

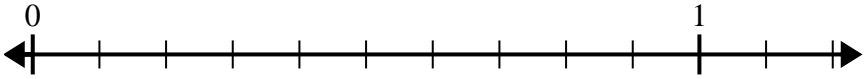

$5 \times \frac{1}{10} =$

6)

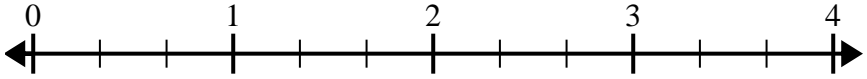

$7 \times \frac{1}{3} =$

7)

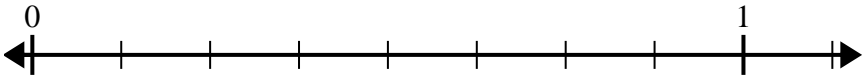

$\frac{1}{8} \times 4 =$

8)

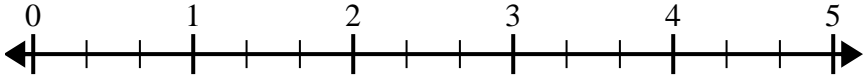

$6 \times \frac{1}{3} =$

9)

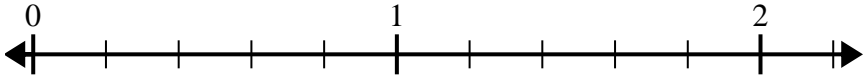

$5 \times \frac{1}{5} =$

10)

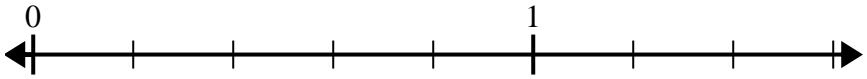

$6 \times \frac{1}{5} =$

Risposte

1. _____
2. _____
3. _____
4. _____
5. _____
6. _____
7. _____
8. _____
9. _____
10. _____

1-10	90	80	70	60	50	40	30	20	10	0