Completa la scala numerata Nome:

Riempi gli spazi nella scala numerata. Ogni linea incrementa di uno.

1)

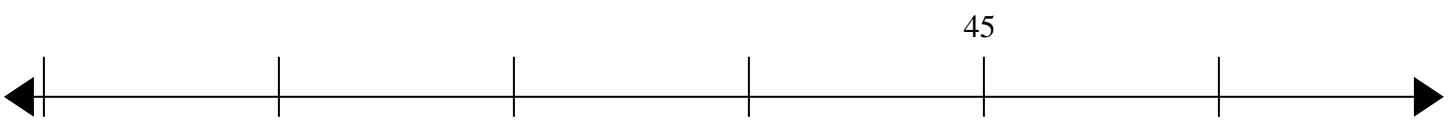

2)

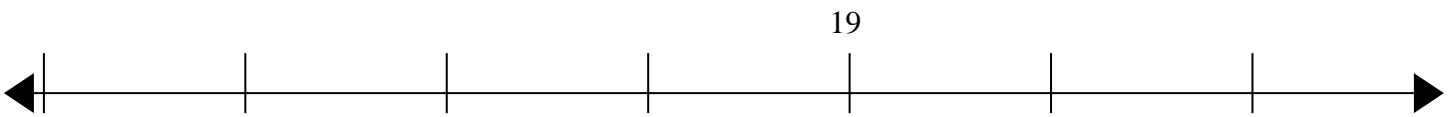

3)

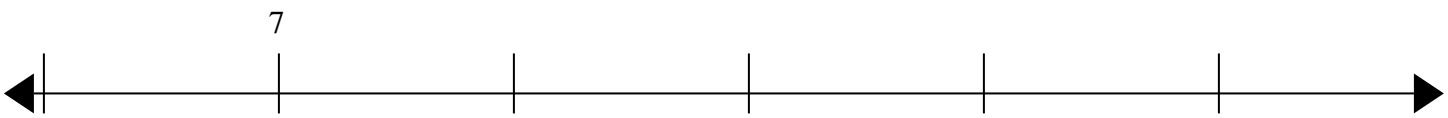

4)

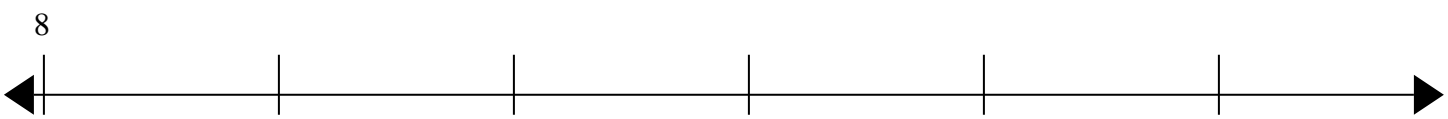

5)

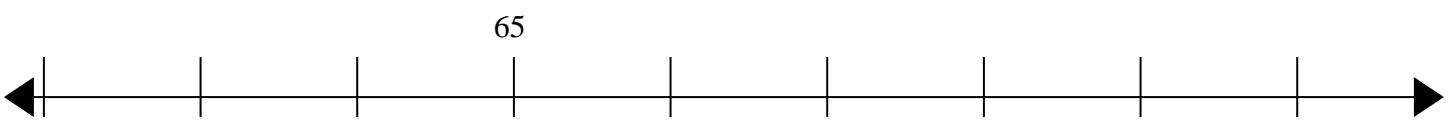

6)

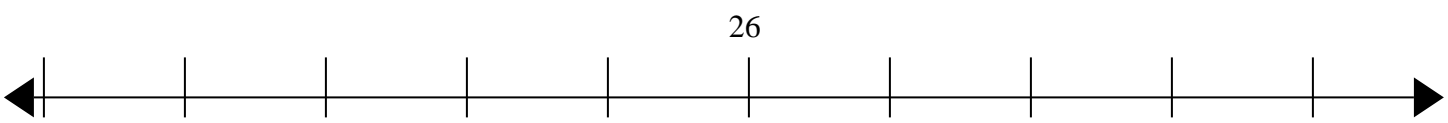

7)

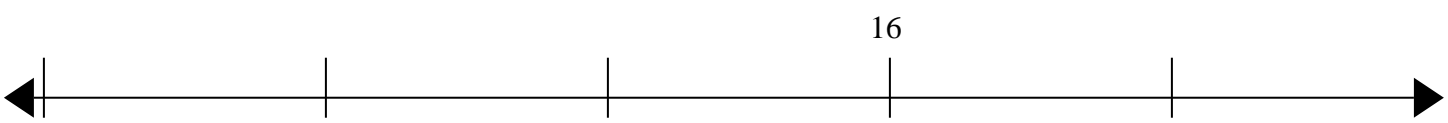

8)

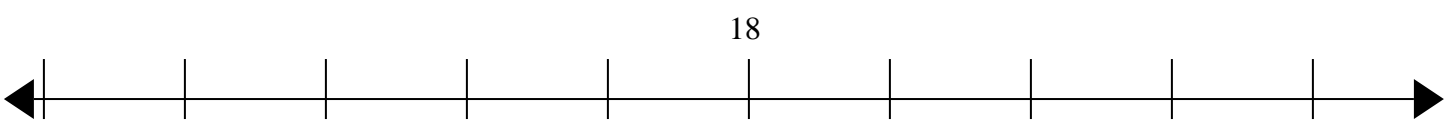

9)

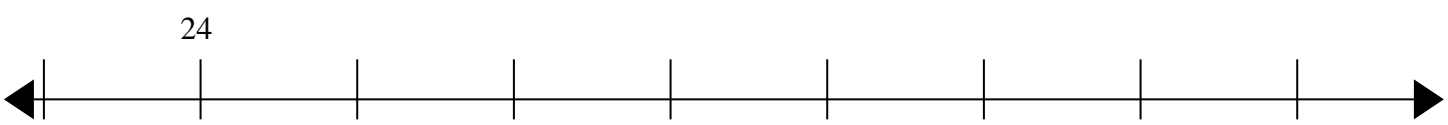

10)

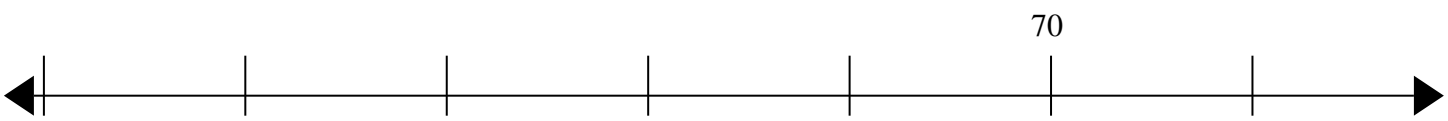

Completa la scala numerata

Nome: **Soluzioni**

Riempi gli spazi nella scala numerata. Ogni linea incrementa di uno.

1) 41 42 43 44 45 46

2) 15 16 17 18 19 20 21

3) 6 7 8 9 10 11

4) 8 9 10 11 12 13

5) 62 63 64 65 66 67 68 69 70

6) 21 22 23 24 25 26 27 28 29 30

7) 13 14 15 16 17

8) 13 14 15 16 17 18 19 20 21 22

9) 23 24 25 26 27 28 29 30 31

10) 65 66 67 68 69 70 71

1-10	90	80	70	60	50	40	30	20	10	0