Completa la scala numerata

Nome:

Riempi gli spazi nella scala numerata. Ogni linea incrementa di uno.

1)

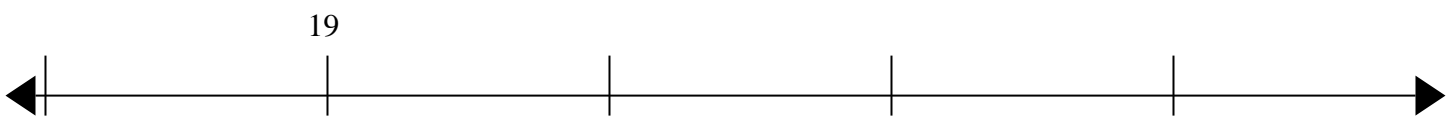

2)

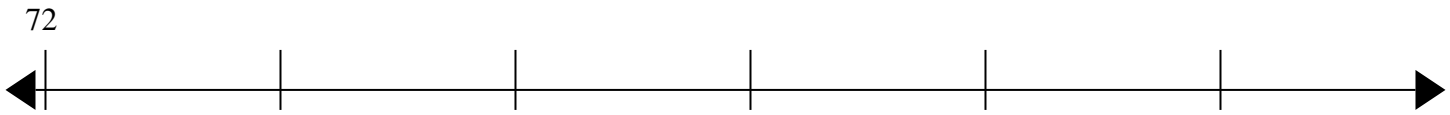

3)

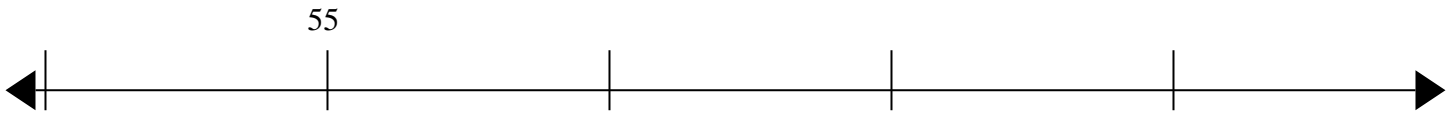

4)

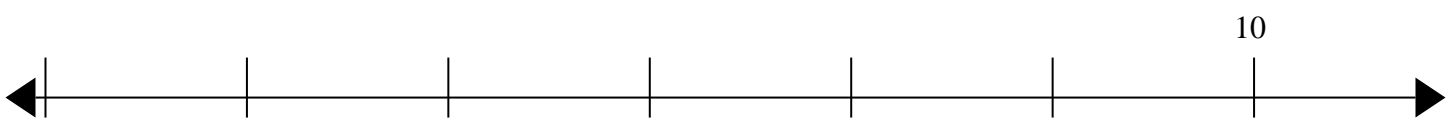

5)

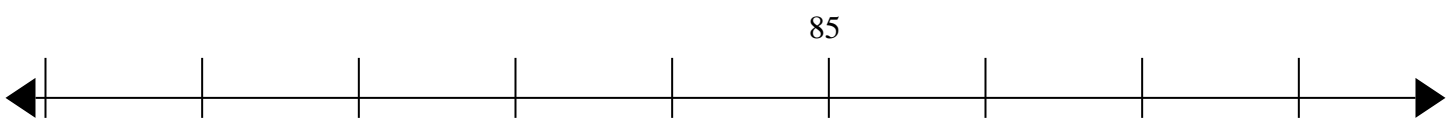

6)

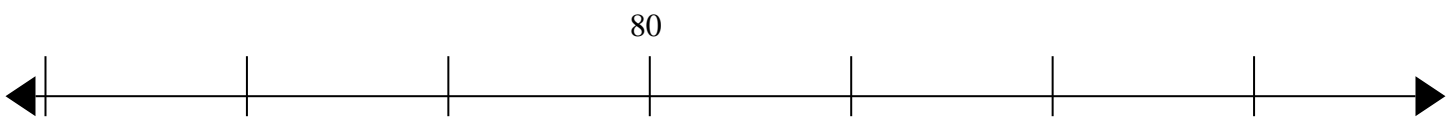

7)

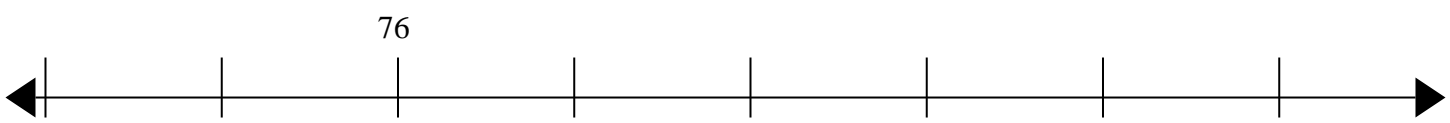

8)

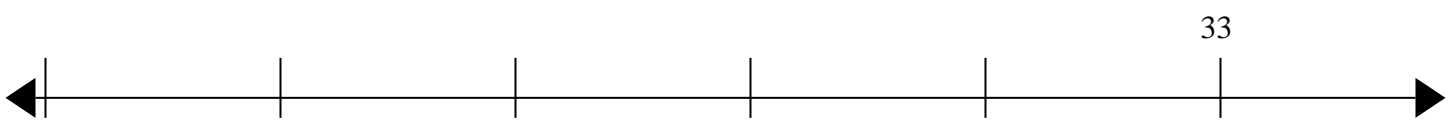

9)

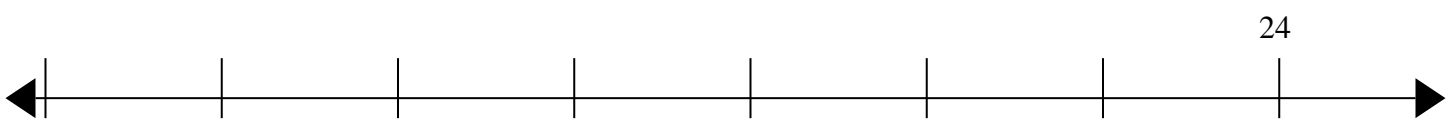

10)

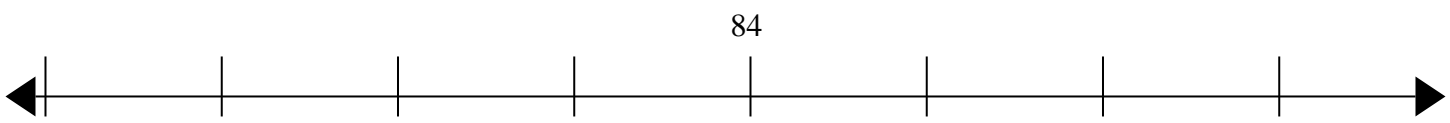

1-10	90	80	70	60	50	40	30	20	10	0

Completa la scala numerata

Nome: **Soluzioni**

Riempi gli spazi nella scala numerata. Ogni linea incrementa di uno.

1) 18 19 20 21 22

2) 72 73 74 75 76 77

3) 54 55 56 57 58

4) 4 5 6 7 8 9 10

5) 80 81 82 83 84 85 86 87 88

6) 77 78 79 80 81 82 83

7) 74 75 76 77 78 79 80 81

8) 28 29 30 31 32 33

9) 17 18 19 20 21 22 23 24

10) 80 81 82 83 84 85 86 87

1-10	90	80	70	60	50	40	30	20	10	0