Completa la scala numerata

Nome:

Riempi gli spazi nella scala numerata. Ogni linea incrementa di uno.

1)

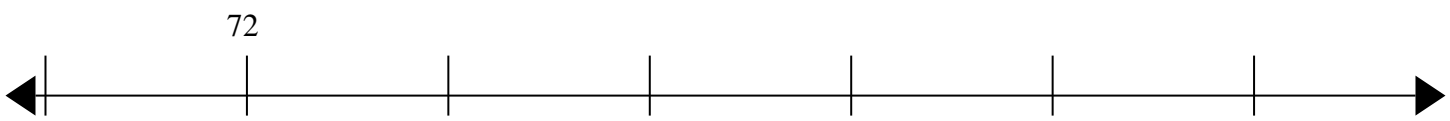

2)

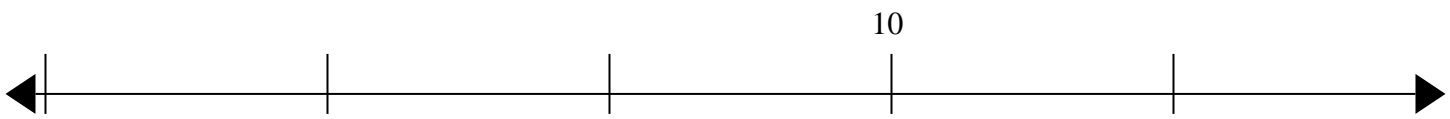

3)

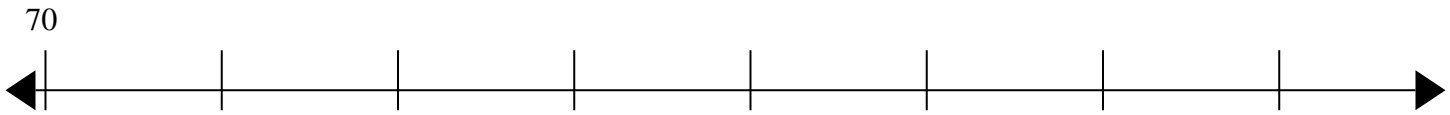

4)

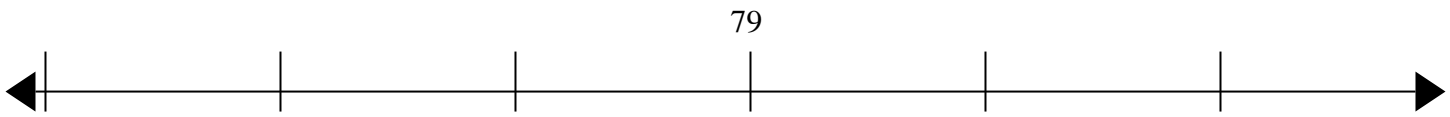

5)

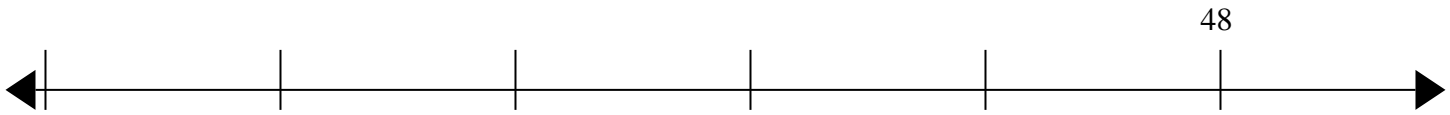

6)

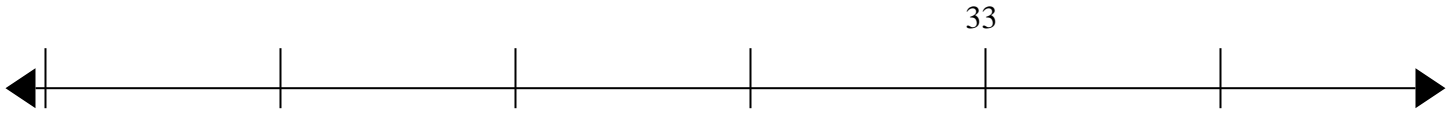

7)

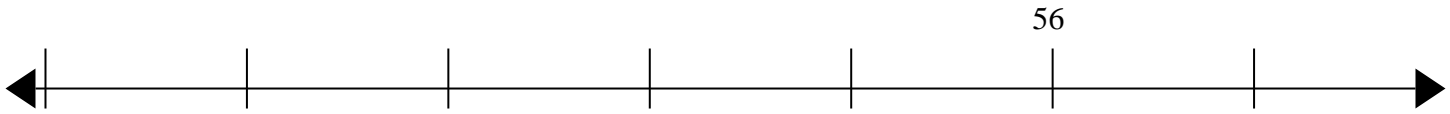

8)

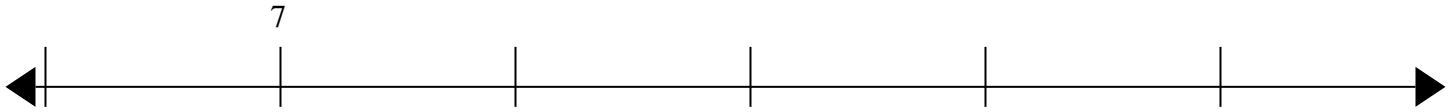

9)

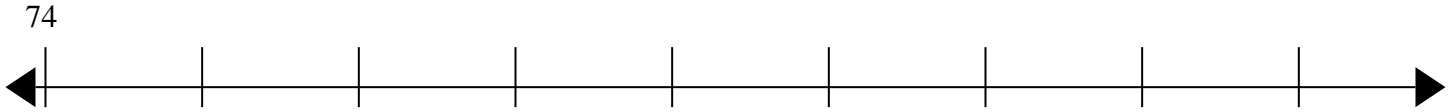

10)

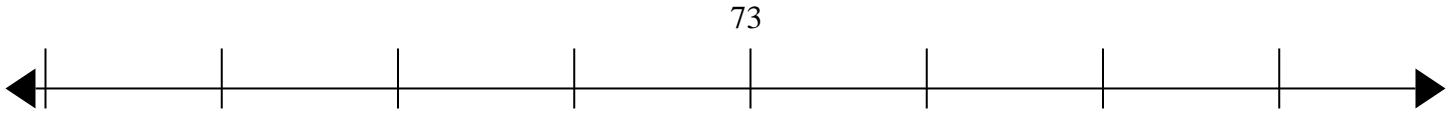

1-10	90	80	70	60	50	40	30	20	10	0

Completa la scala numerata

Nome: **Soluzioni**

Riempi gli spazi nella scala numerata. Ogni linea incrementa di uno.

1) 71 72 73 74 75 76 77

2) 7 8 9 10 11

3) 70 71 72 73 74 75 76 77

4) 76 77 78 79 80 81

5) 43 44 45 46 47 48

6) 29 30 31 32 33 34

7) 51 52 53 54 55 56 57

8) 6 7 8 9 10 11

9) 74 75 76 77 78 79 80 81 82

10) 69 70 71 72 73 74 75 76

1-10	90	80	70	60	50	40	30	20	10	0