Completa la scala numerata

Nome:

Riempi gli spazi nella scala numerata. Ogni linea incrementa di uno.

1)

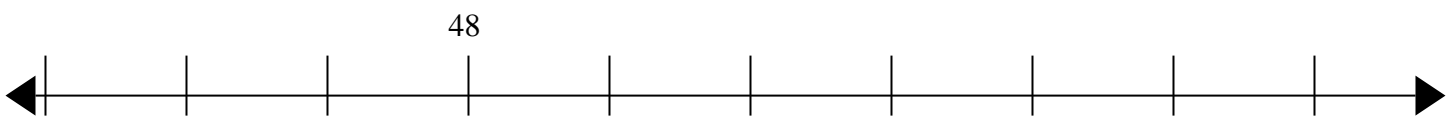

2)

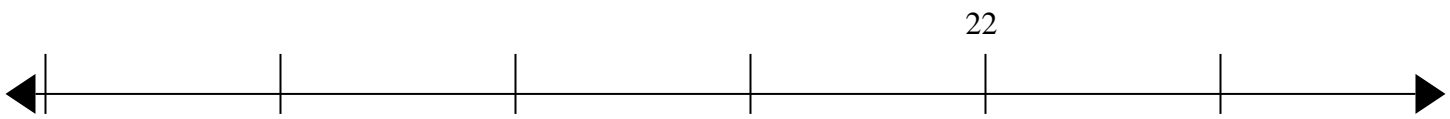

3)

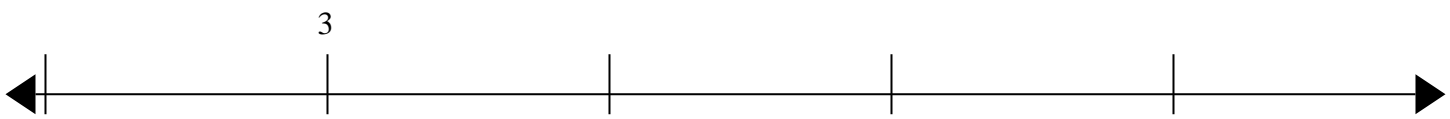

4)

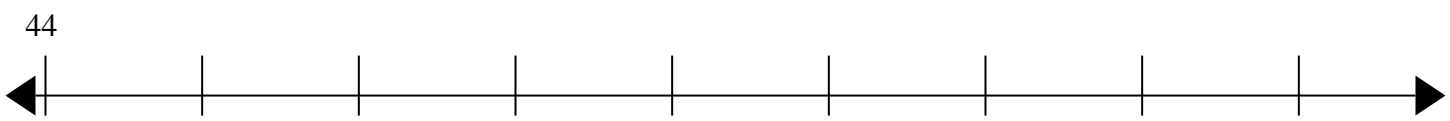

5)

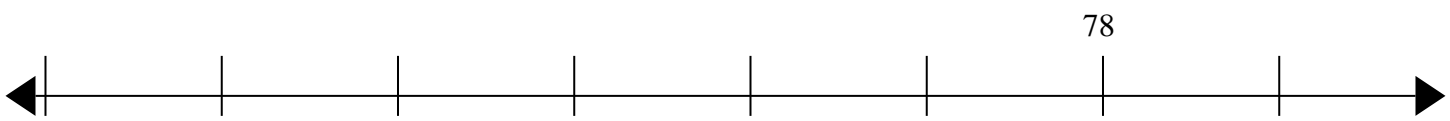

6)

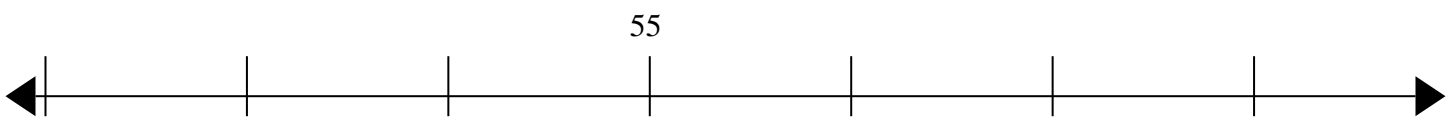

7)

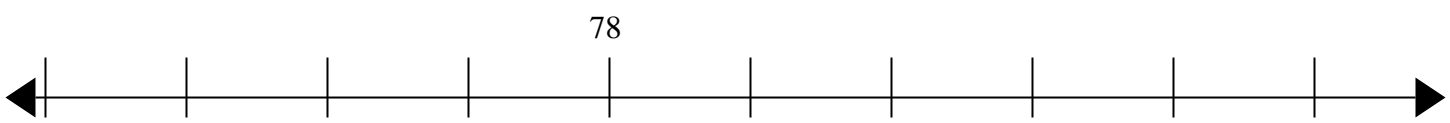

8)

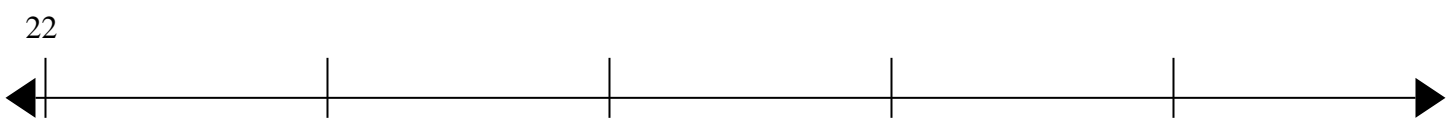

9)

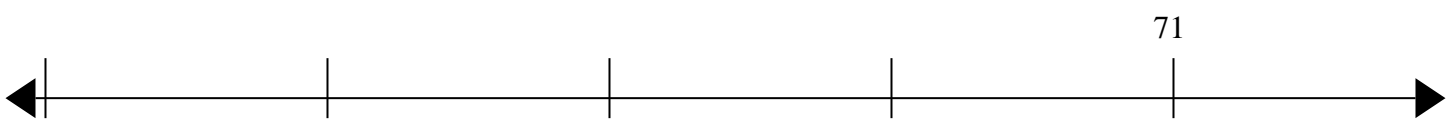

10)

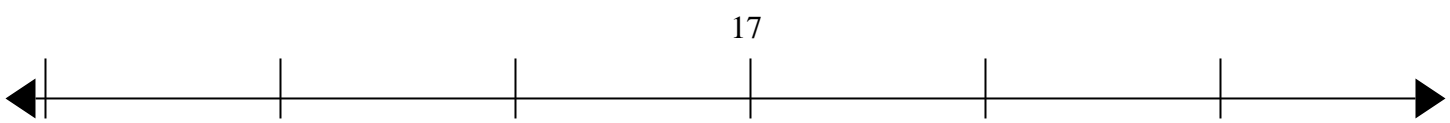

Completa la scala numerata

Nome: **Soluzioni**

Riempi gli spazi nella scala numerata. Ogni linea incrementa di uno.

1) 45 46 47 48 49 50 51 52 53 54

2) 18 19 20 21 22 23

3) 2 3 4 5 6

4) 44 45 46 47 48 49 50 51 52

5) 72 73 74 75 76 77 78 79

6) 52 53 54 55 56 57 58

7) 74 75 76 77 78 79 80 81 82 83

8) 22 23 24 25 26

9) 67 68 69 70 71

10) 14 15 16 17 18 19

1-10	90	80	70	60	50	40	30	20	10	0