Identifica le forme regolari ed irregolari

Nome:

Determina se le forme rappresentate sono regolari o irregolari.

1)

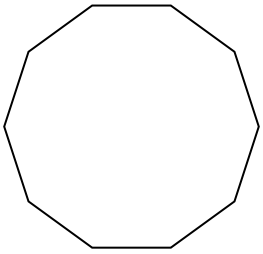

2)

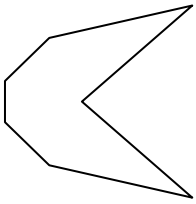

3)

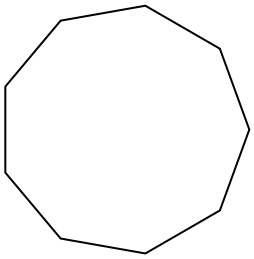

4)

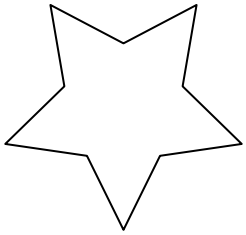

5)

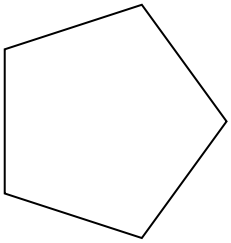

6)

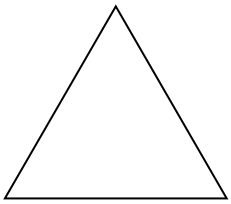

7)

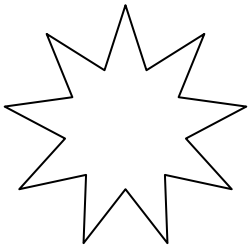

8)

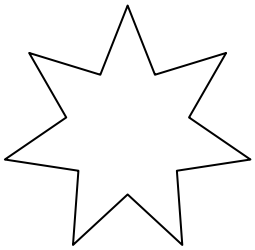

9)

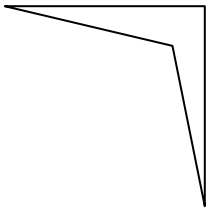

10)

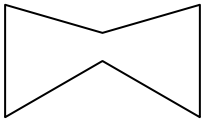

11)

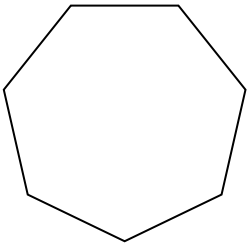

12)

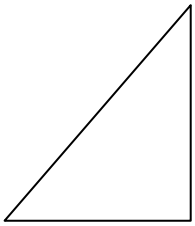

13)

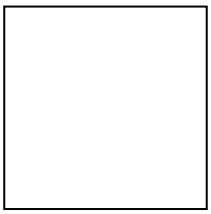

14)

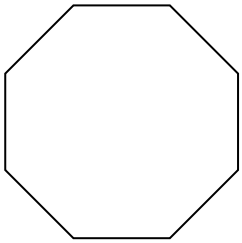

15)

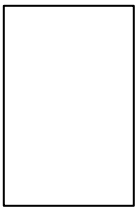

Risposte

1. _____
2. _____
3. _____
4. _____
5. _____
6. _____
7. _____
8. _____
9. _____
10. _____
11. _____
12. _____
13. _____
14. _____
15. _____

1-10	93	87	80	73	67	60	53	47	40	33
11-15	27	20	13	7	0					

Identifica le forme regolari ed irregolari

Nome: **Soluzioni**

Determina se le forme rappresentate sono regolari o irregolari.

1)

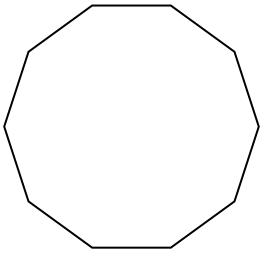

2)

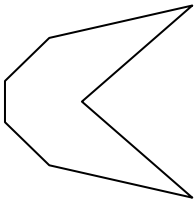

3)

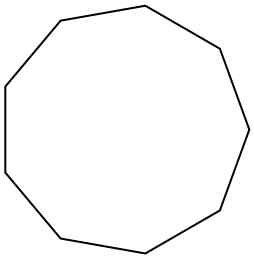

4)

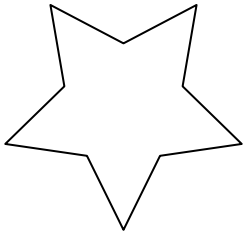

5)

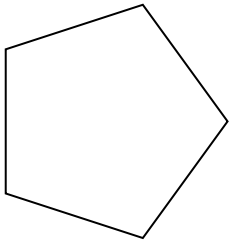

6)

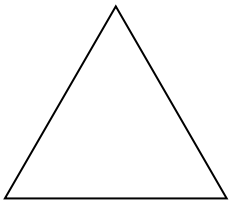

7)

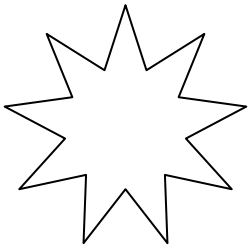

8)

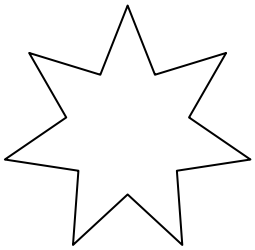

9)

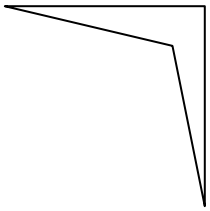

10)

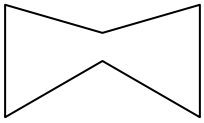

11)

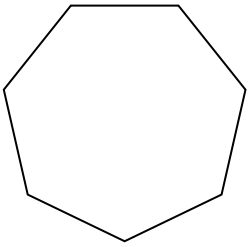

12)

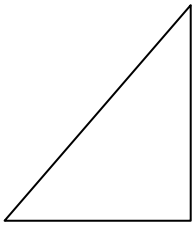

13)

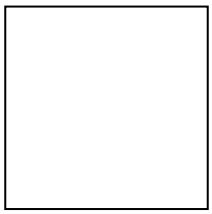

14)

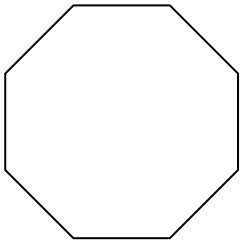

15)

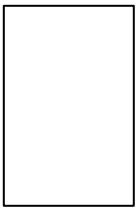

Risposte

1. regolari
2. irregolari
3. regolari
4. irregolari
5. regolari
6. regolari
7. irregolari
8. irregolari
9. irregolari
10. irregolari
11. regolari
12. irregolari
13. regolari
14. regolari
15. irregolari

1-10	93	87	80	73	67	60	53	47	40	33
11-15	27	20	13	7	0					