Identifica le forme regolari ed irregolari

Nome:

Determina se le forme rappresentate sono regolari o irregolari.

1)

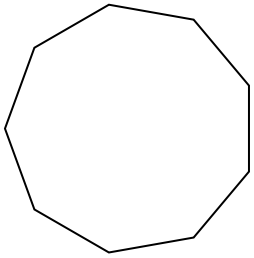

2)

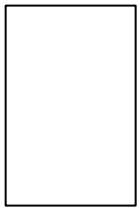

3)

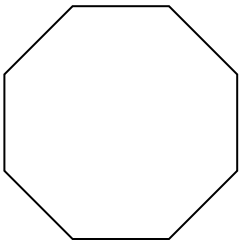

4)

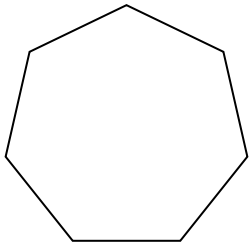

5)

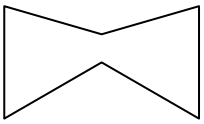

6)

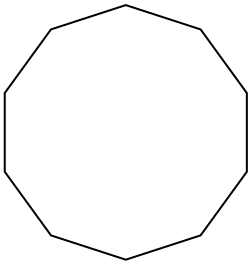

7)

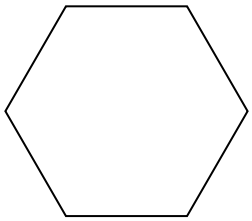

8)

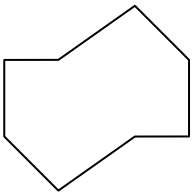

9)

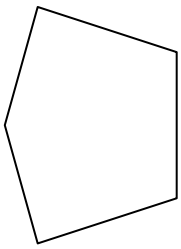

10)

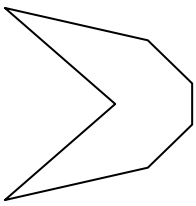

11)

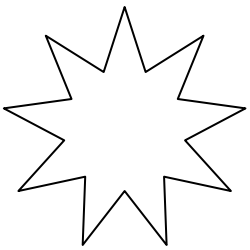

12)

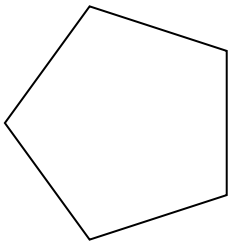

13)

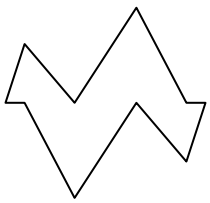

14)

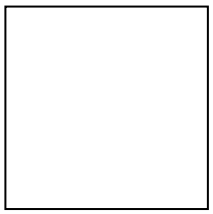

15)

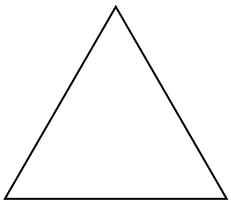

Risposte

1. _____
2. _____
3. _____
4. _____
5. _____
6. _____
7. _____
8. _____
9. _____
10. _____
11. _____
12. _____
13. _____
14. _____
15. _____

1-10	93	87	80	73	67	60	53	47	40	33
11-15	27	20	13	7	0					

Identifica le forme regolari ed irregolari

Nome: **Soluzioni**

Determina se le forme rappresentate sono regolari o irregolari.

1)

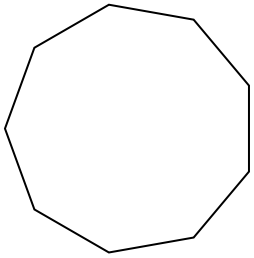

2)

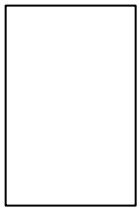

3)

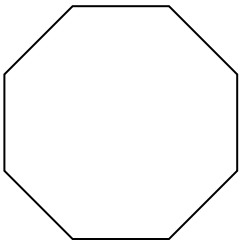

4)

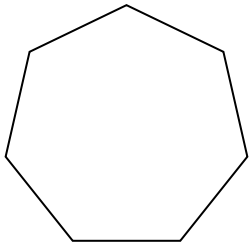

5)

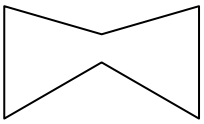

6)

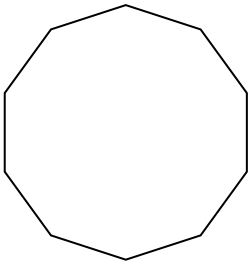

7)

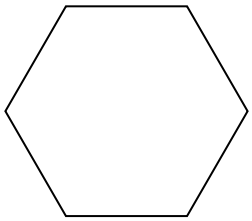

8)

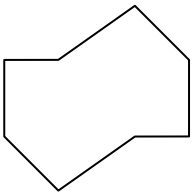

9)

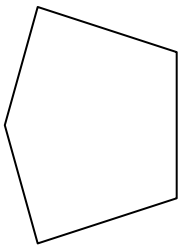

10)

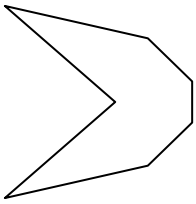

11)

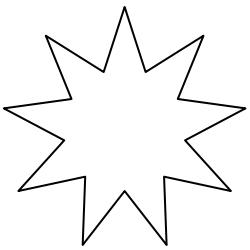

12)

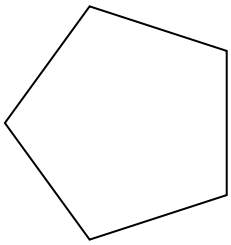

13)

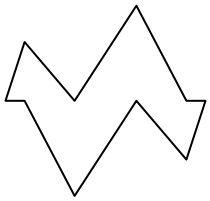

14)

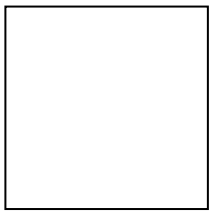

15)

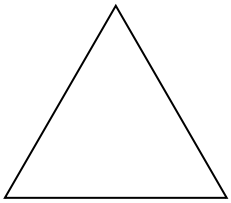

Risposte

1. regolari
2. irregolari
3. regolari
4. regolari
5. irregolari
6. regolari
7. regolari
8. irregolari
9. irregolari
10. irregolari
11. irregolari
12. regolari
13. irregolari
14. regolari
15. regolari

1-10	93	87	80	73	67	60	53	47	40	33
11-15	27	20	13	7	0					