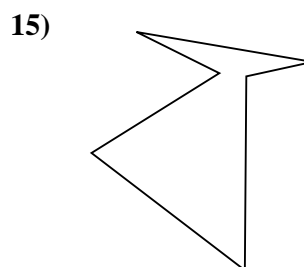
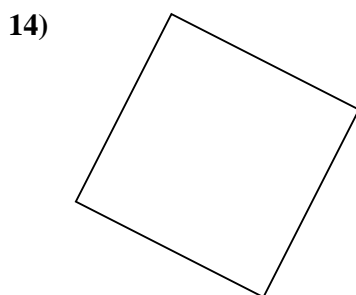
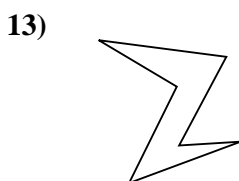
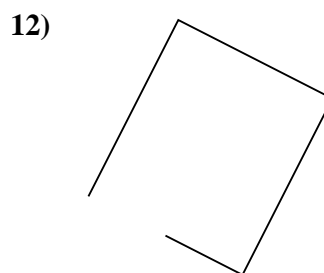
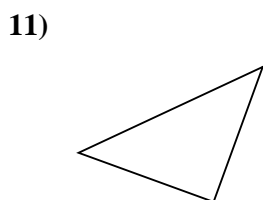
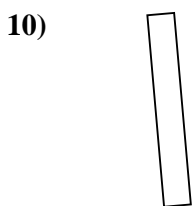
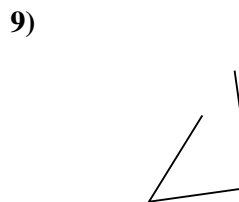
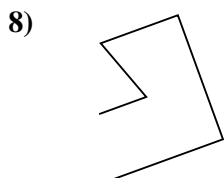
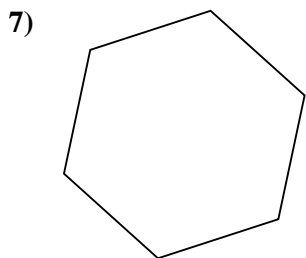
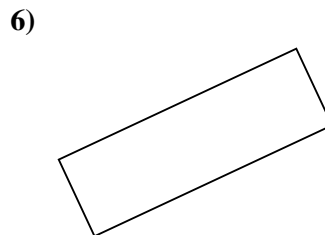
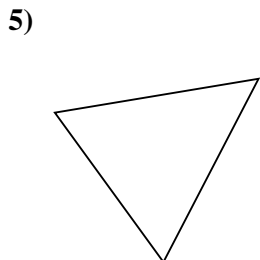
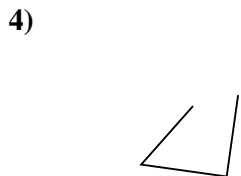
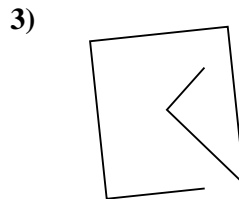
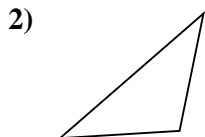
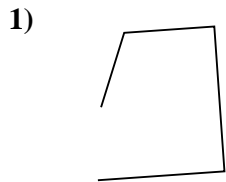




Determina se le figure rappresentate sono "Triangolo", "Quadrato", "Rettangolo", "Esagono" o "Altro".



Risposte

1. _____

2. _____

3. _____

4. _____

5. _____

6. _____

7. _____

8. _____

9. _____

10. _____

11. _____

12. _____

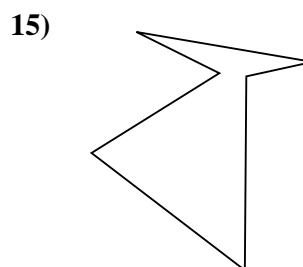
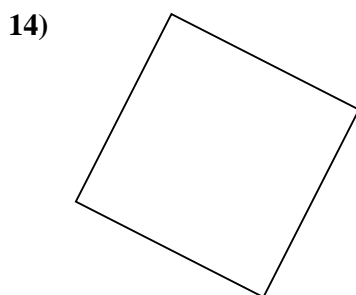

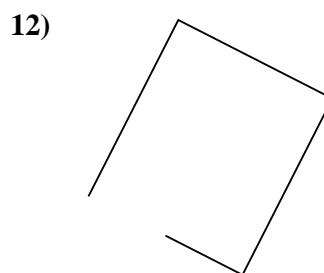
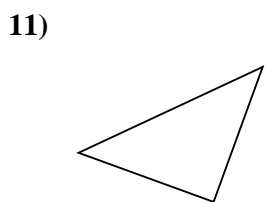
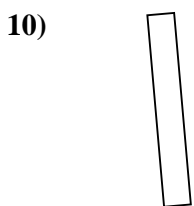
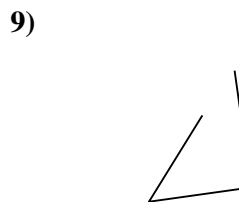
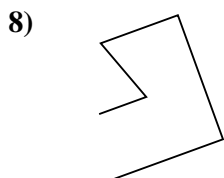
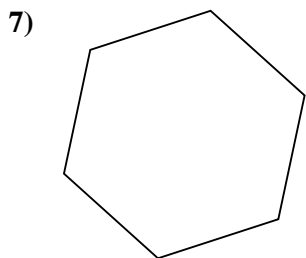
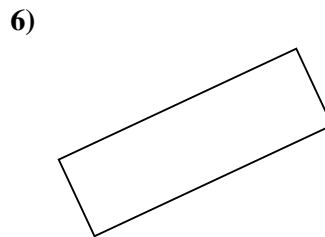
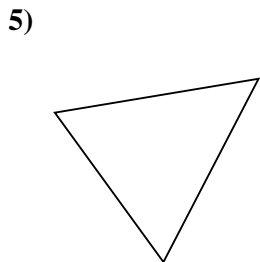
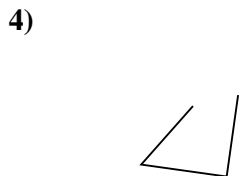
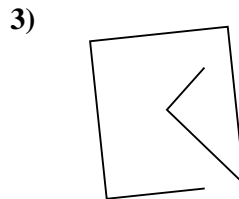
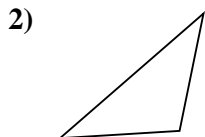
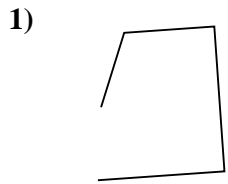
13. _____

14. _____

15. _____



Determina se le figure rappresentate sono "Triangolo", "Quadrato", "Rettangolo", "Esagono" o "Altro".



Risposte

1. Altro

2. Triangolo

3. Altro

4. Altro

5. Triangolo

6. Rettangolo

7. Esagono

8. Altro

9. Altro

10. Rettangolo

11. Triangolo

12. Altro

13. Esagono

14. Quadrato

15. Esagono