Identifica le forme irregolari

Nome:

Identifica il tipo di forma rappresentata.

1)

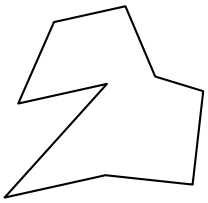

2)

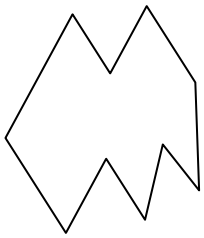

3)

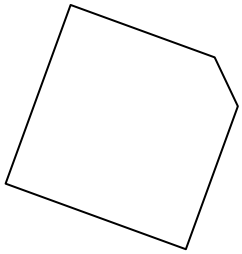

4)

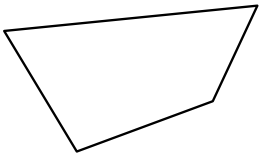

5)

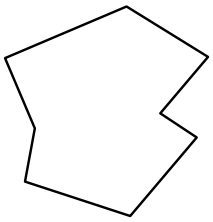

6)

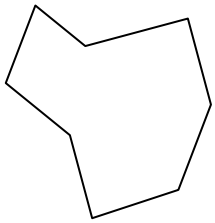

7)

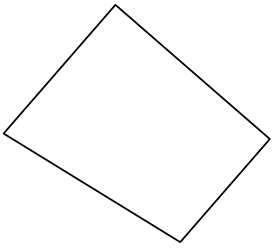

8)

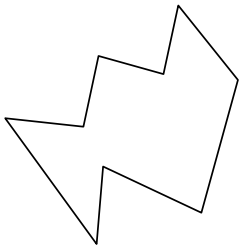

9)

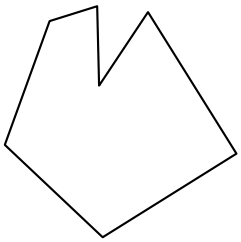

10)

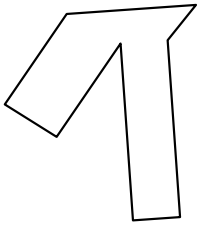

11)

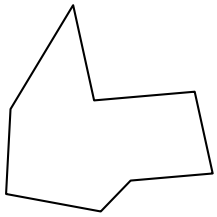

12)

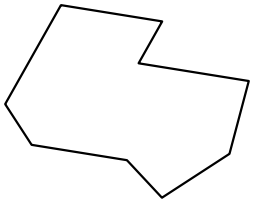

13)

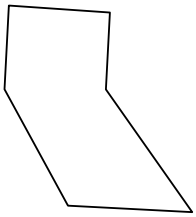

14)

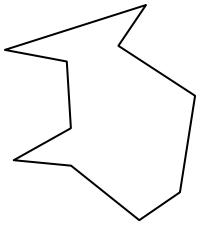

15)

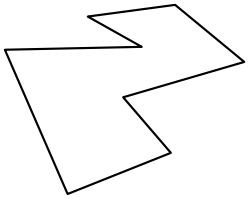

Risposte

1. _____
2. _____
3. _____
4. _____
5. _____
6. _____
7. _____
8. _____
9. _____
10. _____
11. _____
12. _____
13. _____
14. _____
15. _____

1-10	93	87	80	73	67	60	53	47	40	33
11-15	27	20	13	7	0					

Identifica le forme irregolari

Nome: **Soluzioni**

Identifica il tipo di forma rappresentata.

1)

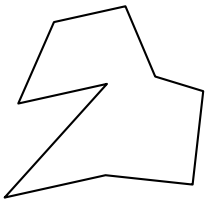

2)

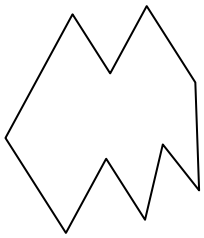

3)

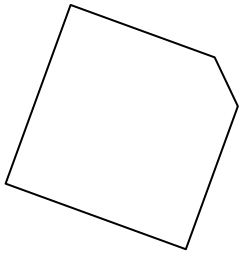

4)

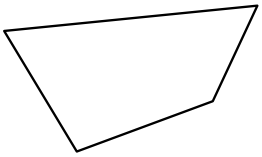

5)

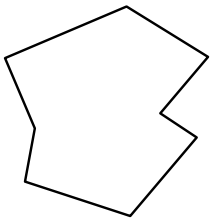

6)

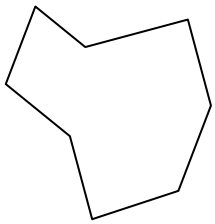

7)

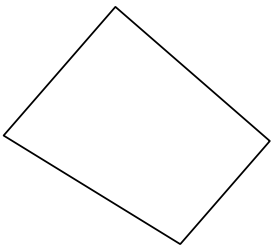

8)

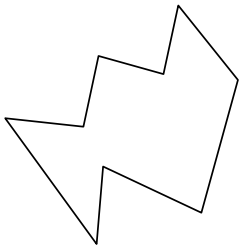

9)

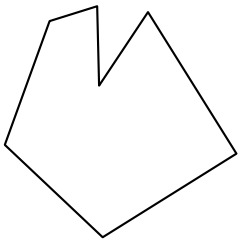

10)

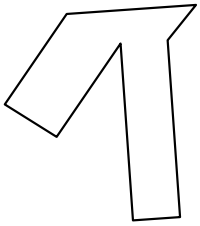

11)

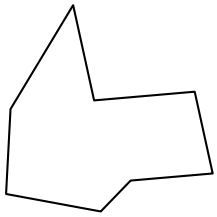

12)

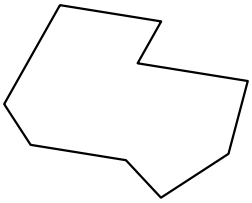

13)

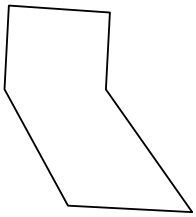

14)

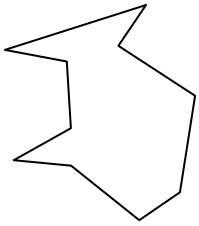

15)

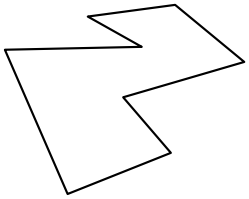

Risposte

1. Ennagono
2. Decagono
3. Pentagono
4. Quadrilatero
5. Ottagono
6. Ottagono
7. Quadrilatero
8. Decagono
9. Ettagono
10. Ottagono
11. Ottagono
12. Ennagono
13. Esagono
14. Decagono
15. Ottagono

1-10	93	87	80	73	67	60	53	47	40	33
11-15	27	20	13	7	0					