Riscrivi i problemi con le moltiplicazioni

Nome:

Determina come scriveresti ogni gruppo sotto forma di moltiplicazione.

Es)

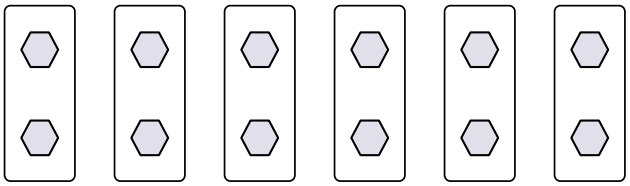

1)

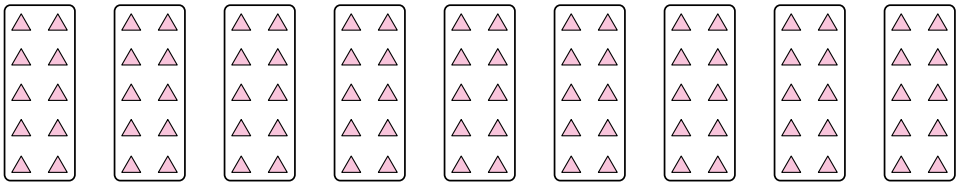

2)

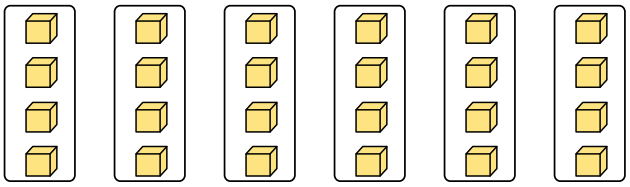

3)

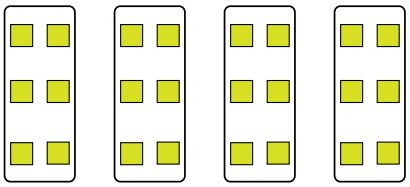

4)

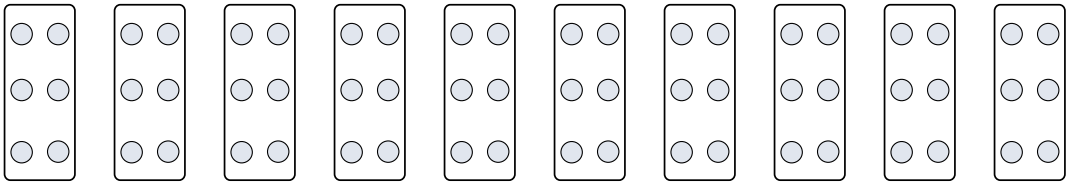

5)

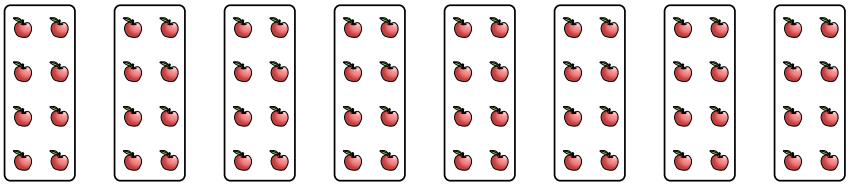

6)

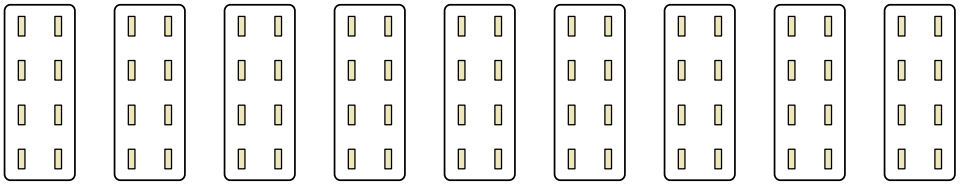

7)

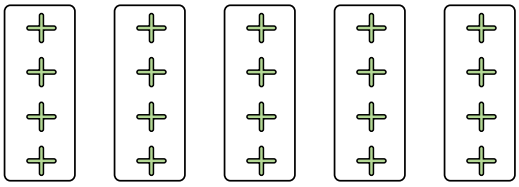

8)

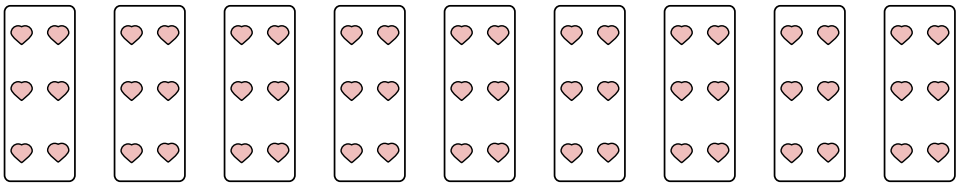

Risposte

Es. 6×2=12

1. _____
2. _____
3. _____
4. _____
5. _____
6. _____
7. _____
8. _____

1-8	88	75	63	50	38	25	13	0

Riscrivi i problemi con le moltiplicazioni Nome: **Soluzioni**

Determina come scriveresti ogni gruppo sotto forma di moltiplicazione.

Es)

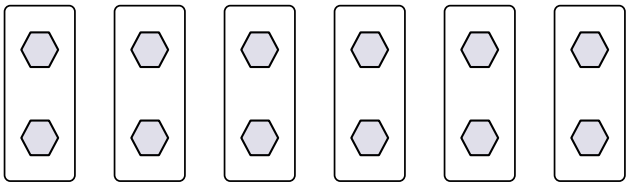

1)

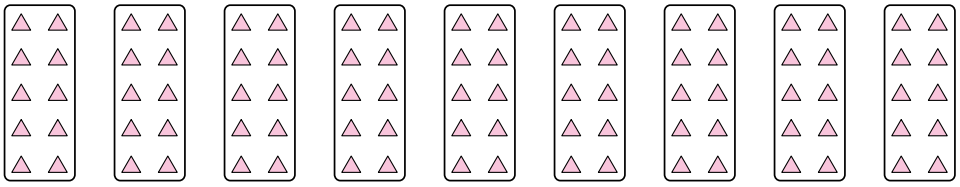

2)

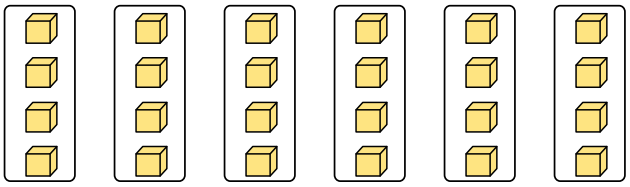

3)

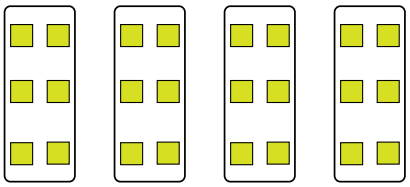

4)

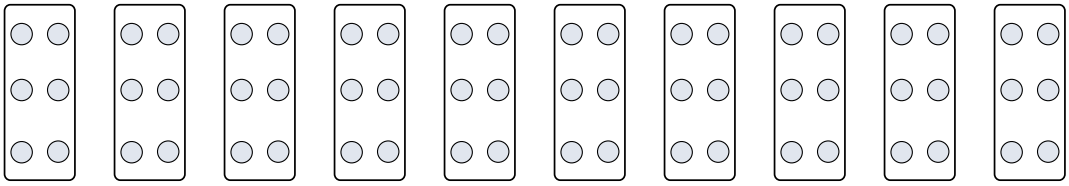

5)

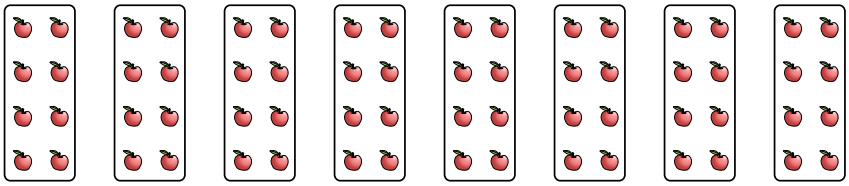

6)

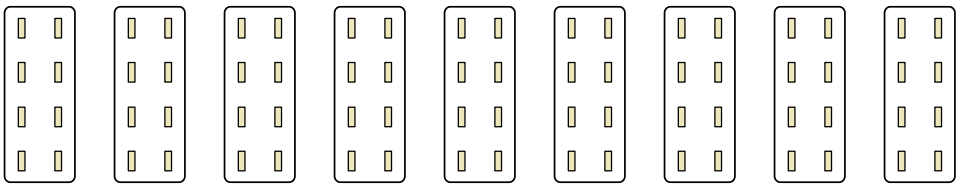

7)

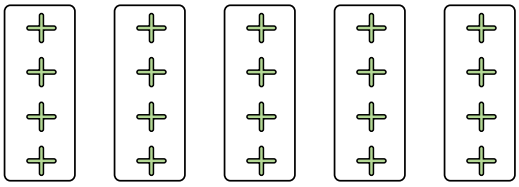

8)

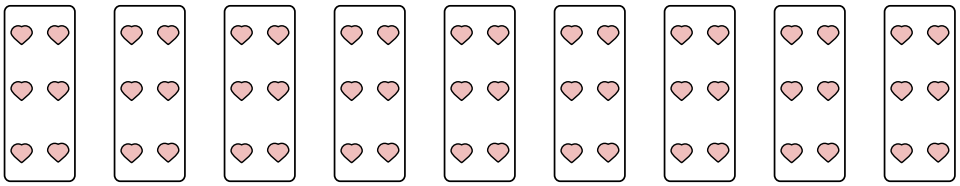

Risposte

Es. 6×2=12

1. 9×10=90
2. 6×4=24
3. 4×6=24
4. 10×6=60
5. 8×8=64
6. 9×8=72
7. 5×4=20
8. 9×6=54

1-8	88	75	63	50	38	25	13	0