Confronta la lunghezza degli oggetti

Nome:

Metti in ordine gli oggetti dal più piccolo al più grande.

1)

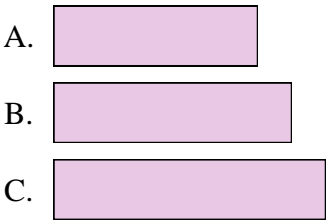

2)

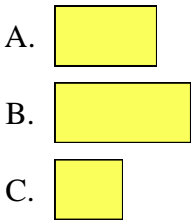

3)

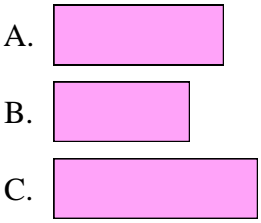

4)

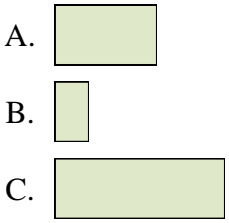

5)

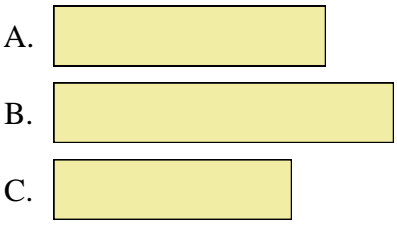

6)

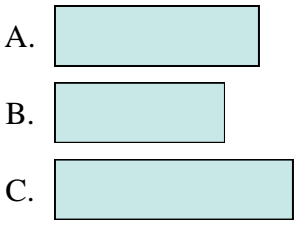

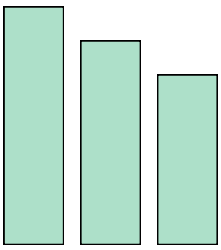

7) A. B. C.

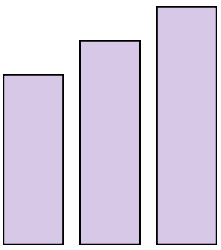

8) A. B. C.

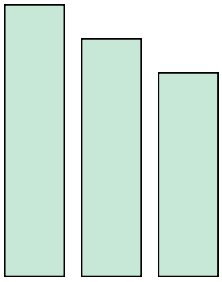

9) A. B. C.

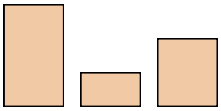

10) A. B. C.

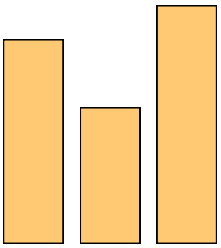

11) A. B. C.

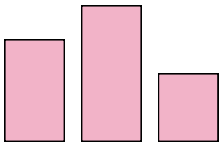

12) A. B. C.

Risposte

1. _____
2. _____
3. _____
4. _____
5. _____
6. _____
7. _____
8. _____
9. _____
10. _____
11. _____
12. _____

1-10	92	83	75	67	58	50	42	33	25	17
11-12	8	0								

Confronta la lunghezza degli oggetti

Nome: **Soluzioni**

Metti in ordine gli oggetti dal più piccolo al più grande.

1)

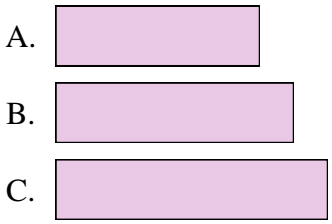

2)

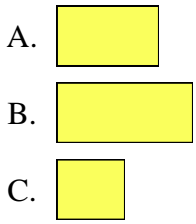

3)

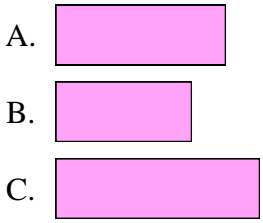

4)

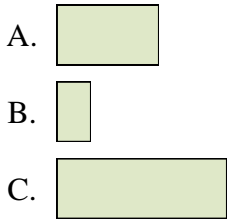

5)

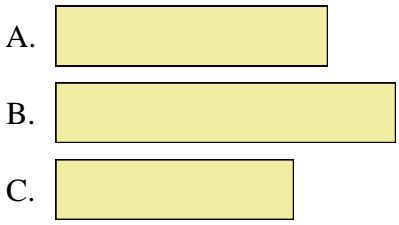

6)

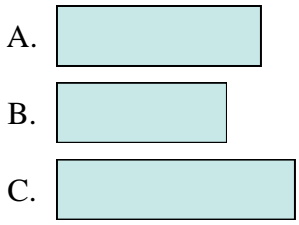

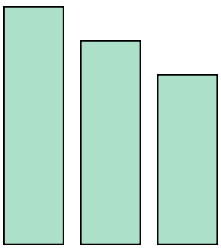

7) A. B. C.

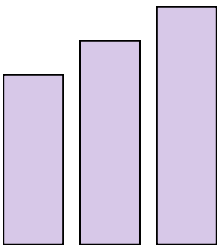

8) A. B. C.

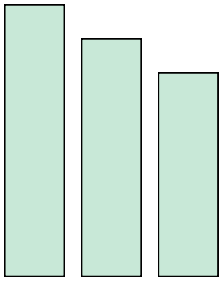

9) A. B. C.

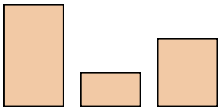

10) A. B. C.

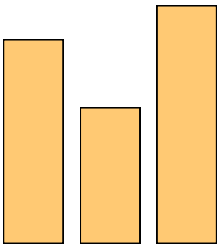

11) A. B. C.

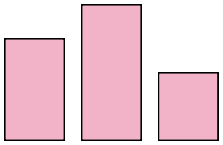

12) A. B. C.

Risposte

1. **A, B, C**
2. **C, A, B**
3. **B, A, C**
4. **B, A, C**
5. **C, A, B**
6. **B, A, C**
7. **C, B, A**
8. **A, B, C**
9. **C, B, A**
10. **B, C, A**
11. **B, A, C**
12. **C, A, B**

1-10	92	83	75	67	58	50	42	33	25	17
11-12	8	0								