



Trova la lunghezza di ogni segmento. I righelli non sono di dimensioni reali.

1)

2)

3)

4)

5)

6)

7)

8)

9)


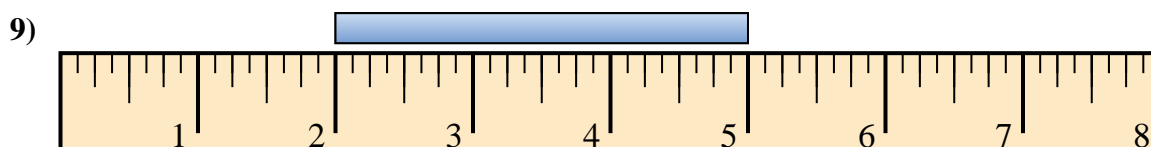
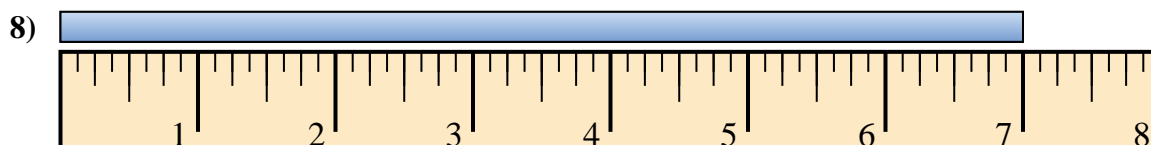
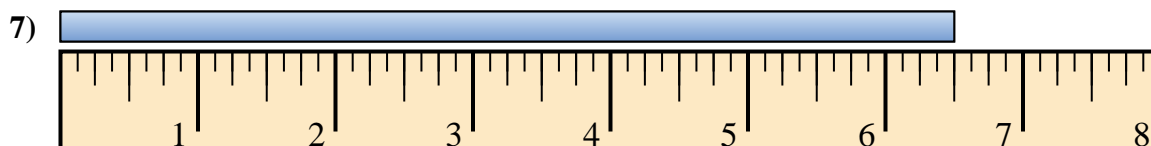
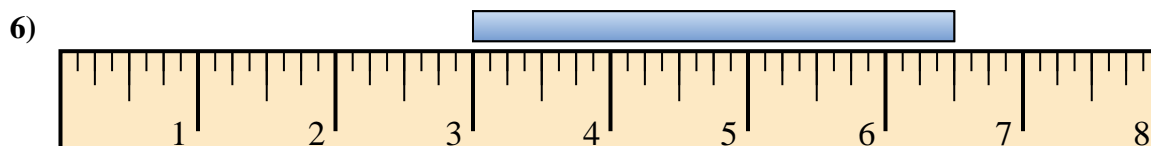
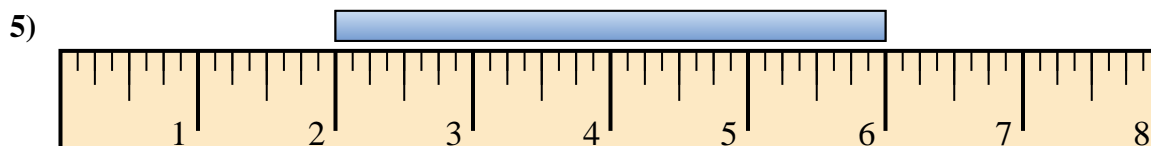
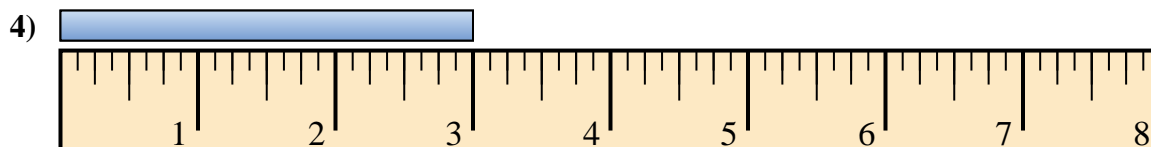
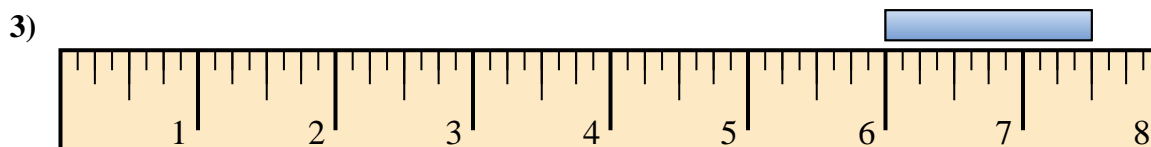
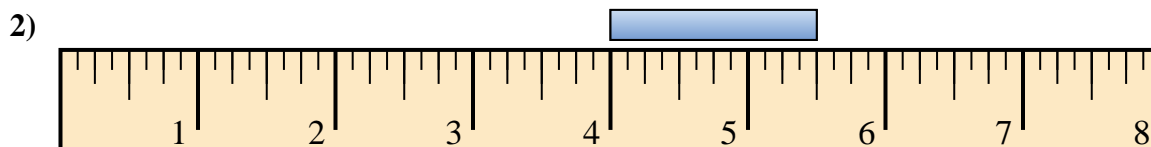
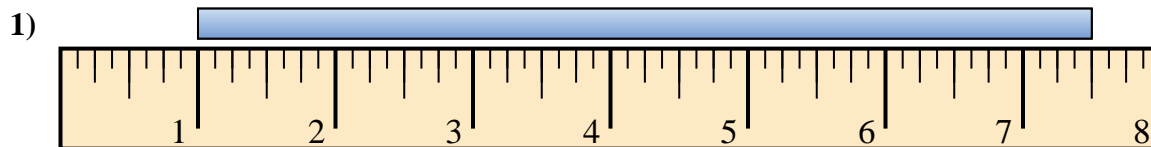
10)

Risposte

- 1. _____
- 2. _____
- 3. _____
- 4. _____
- 5. _____
- 6. _____
- 7. _____
- 8. _____
- 9. _____
- 10. _____



Trova la lunghezza di ogni segmento. I righelli non sono di dimensioni reali.



Risposte

1. 6,5"

2. 1,5"

3. 1,5"

4. 3"

5. 4"

6. 3,5"

7. 6,5"

8. 7"

9. 3"

10. 1"