Confrontare le frazioni

Nome:

Determina quale frazione va inserita nel mezzo in modo da rendere vero il confronto.

1) $^1/_3$ < ? < $^5/_8$

$^1/_8$ $^2/_4$ $^2/_3$ $^7/_8$

2) $^5/_8$ < ? < $^6/_8$

$^4/_6$ $^2/_6$ $^1/_2$ $^1/_4$

3) $^4/_8$ < ? < $^6/_8$

$^2/_8$ $^1/_3$ $^5/_8$ $^1/_6$

4) $^2/_8$ < ? < $^6/_8$

$^2/_6$ $^5/_6$ $^7/_8$ $^1/_6$

5) $^2/_8$ < ? < $^3/_8$

$^6/_8$ $^5/_8$ $^2/_4$ $^1/_3$

6) $^2/_8$ < ? < $^3/_8$

$^7/_8$ $^2/_6$ $^1/_8$ $^2/_4$

7) $^1/_6$ < ? < $^2/_4$

$^2/_3$ $^5/_8$ $^7/_8$ $^1/_3$

8) $^2/_3$ < ? < $^7/_8$

$^6/_8$ $^1/_4$ $^1/_3$ $^4/_8$

9) $^3/_6$ < ? < $^6/_8$

$^2/_6$ $^4/_6$ $^1/_6$ $^1/_4$

10) $^1/_4$ < ? < $^5/_6$

$^7/_8$ $^3/_4$ $^1/_8$ $^1/_6$

Risposte

1. _____
2. _____
3. _____
4. _____
5. _____
6. _____
7. _____
8. _____
9. _____
10. _____

1-10	90	80	70	60	50	40	30	20	10	0

Determina quale frazione va inserita nel mezzo in modo da rendere vero il confronto.

1) $\frac{1}{3}$ < ? < $\frac{5}{8}$

$\frac{1}{8}$ $\frac{2}{4}$ $\frac{2}{3}$ $\frac{7}{8}$

2) $\frac{5}{8}$ < ? < $\frac{6}{8}$

$\frac{4}{6}$ $\frac{2}{6}$ $\frac{1}{2}$ $\frac{1}{4}$

3) $\frac{4}{8}$ < ? < $\frac{6}{8}$

$\frac{2}{8}$ $\frac{1}{3}$ $\frac{5}{8}$ $\frac{1}{6}$

4) $\frac{2}{8}$ < ? < $\frac{6}{8}$

$\frac{2}{6}$ $\frac{5}{6}$ $\frac{7}{8}$ $\frac{1}{6}$

5) $\frac{2}{8}$ < ? < $\frac{3}{8}$

$\frac{6}{8}$ $\frac{5}{8}$ $\frac{2}{4}$ $\frac{1}{3}$

6) $\frac{2}{8}$ < ? < $\frac{3}{8}$

$\frac{7}{8}$ $\frac{2}{6}$ $\frac{1}{8}$ $\frac{2}{4}$

7) $\frac{1}{6}$ < ? < $\frac{2}{4}$

$\frac{2}{3}$ $\frac{5}{8}$ $\frac{7}{8}$ $\frac{1}{3}$

8) $\frac{2}{3}$ < ? < $\frac{7}{8}$

$\frac{6}{8}$ $\frac{1}{4}$ $\frac{1}{3}$ $\frac{4}{8}$

9) $\frac{3}{6}$ < ? < $\frac{6}{8}$

$\frac{2}{6}$ $\frac{4}{6}$ $\frac{1}{6}$ $\frac{1}{4}$

10) $\frac{1}{4}$ < ? < $\frac{5}{6}$

$\frac{7}{8}$ $\frac{3}{4}$ $\frac{1}{8}$ $\frac{1}{6}$

Risposte

1. $\frac{2}{4}$
2. $\frac{4}{6}$
3. $\frac{5}{8}$
4. $\frac{2}{6}$
5. $\frac{1}{3}$
6. $\frac{2}{6}$
7. $\frac{1}{3}$
8. $\frac{6}{8}$
9. $\frac{4}{6}$
10. $\frac{3}{4}$

1-10	90	80	70	60	50	40	30	20	10	0