Confrontare le frazioni

Nome:

Determina quale frazione va inserita nel mezzo in modo da rendere vero il confronto.

1) $^2/_8$ < ? < $^3/_8$

$^2/_4$ $^1/_3$

$^4/_6$ $^1/_8$

2) $^2/_6$ < ? < $^4/_8$

$^6/_8$ $^2/_3$

$^5/_8$ $^3/_8$

3) $^1/_8$ < ? < $^3/_6$

$^6/_8$ $^7/_8$

$^5/_8$ $^2/_8$

4) $^3/_6$ < ? < $^5/_6$

$^2/_6$ $^1/_4$

$^1/_6$ $^3/_4$

5) $^2/_6$ < ? < $^5/_8$

$^5/_6$ $^4/_8$

$^3/_4$ $^2/_8$

6) $^1/_8$ < ? < $^2/_6$

$^4/_8$ $^2/_3$

$^1/_6$ $^5/_8$

7) $^2/_6$ < ? < $^5/_8$

$^1/_4$ $^5/_6$

$^4/_6$ $^3/_6$

8) $^3/_8$ < ? < $^5/_8$

$^3/_6$ $^2/_8$

$^1/_3$ $^3/_4$

9) $^4/_6$ < ? < $^7/_8$

$^1/_4$ $^5/_8$ $^4/_8$ $^3/_4$

10) $^1/_6$ < ? < $^1/_3$

$^3/_4$ $^1/_8$ $^1/_4$ $^1/_2$

Risposte

1. _____
2. _____
3. _____
4. _____
5. _____
6. _____
7. _____
8. _____
9. _____
10. _____

1-10	90	80	70	60	50	40	30	20	10	0

Determina quale frazione va inserita nel mezzo in modo da rendere vero il confronto.

1) $^2/_8$ < ? < $^3/_8$

$^2/_4$ $^1/_3$ $^4/_6$ $^1/_8$

2) $^2/_6$ < ? < $^4/_8$

$^6/_8$ $^2/_3$ $^5/_8$ $^3/_8$

3) $^1/_8$ < ? < $^3/_6$

$^6/_8$ $^7/_8$ $^5/_8$ $^2/_8$

4) $^3/_6$ < ? < $^5/_6$

$^2/_6$ $^1/_4$ $^1/_6$ $^3/_4$

5) $^2/_6$ < ? < $^5/_8$

$^5/_6$ $^4/_8$ $^3/_4$ $^2/_8$

6) $^1/_8$ < ? < $^2/_6$

$^4/_8$ $^2/_3$ $^1/_6$ $^5/_8$

7) $^2/_6$ < ? < $^5/_8$

$^1/_4$ $^5/_6$ $^4/_6$ $^3/_6$

8) $^3/_8$ < ? < $^5/_8$

$^3/_6$ $^2/_8$ $^1/_3$ $^3/_4$

9) $^4/_6$ < ? < $^7/_8$

$^1/_4$ $^5/_8$ $^4/_8$ $^3/_4$

10) $^1/_6$ < ? < $^1/_3$

$^3/_4$ $^1/_8$ $^1/_4$ $^1/_2$

Risposte

1. $^1/_3$
2. $^3/_8$
3. $^2/_8$
4. $^3/_4$
5. $^4/_8$
6. $^1/_6$
7. $^3/_6$
8. $^3/_6$
9. $^3/_4$
10. $^1/_4$

1-10	90	80	70	60	50	40	30	20	10	0