Conta gli oggetti

Nome:

Conta la quantità dei diversi oggetti.

1) 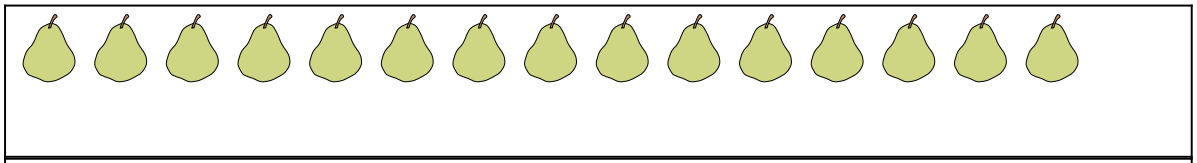

2) 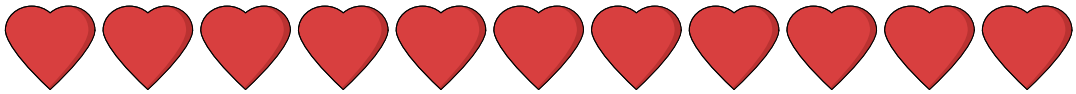

3) 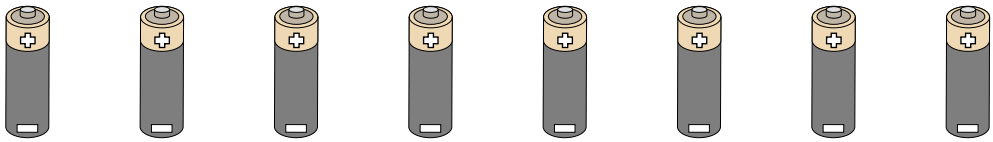

4) 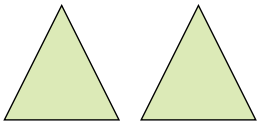

5) 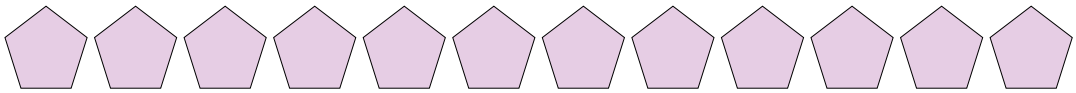

6) 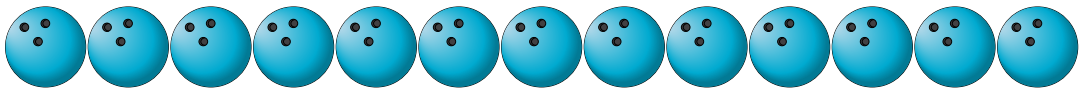

7) 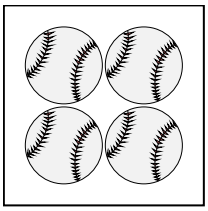

8) 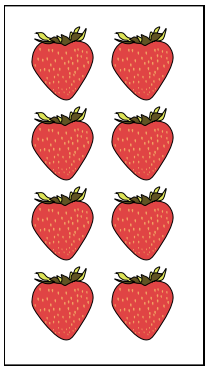

9) 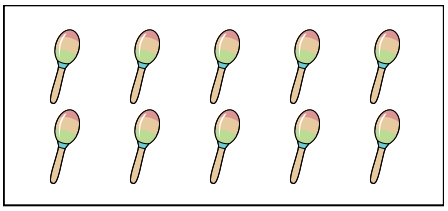

10) 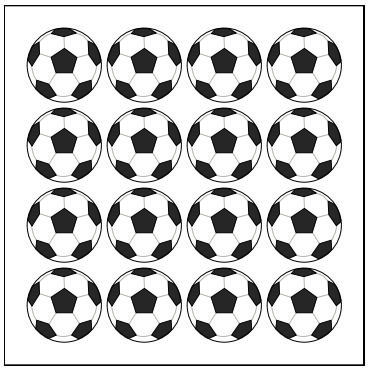

Risposte

1. _____
2. _____
3. _____
4. _____
5. _____
6. _____
7. _____
8. _____
9. _____
10. _____

Conta gli oggetti

Nome: **Soluzioni**

Conta la quantità dei diversi oggetti.

1)
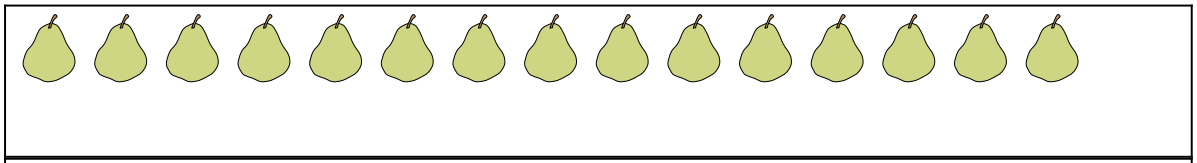

2)
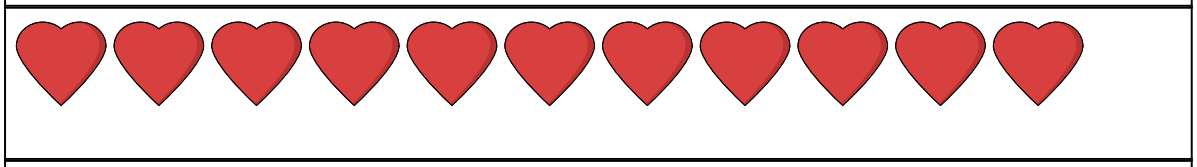

3)
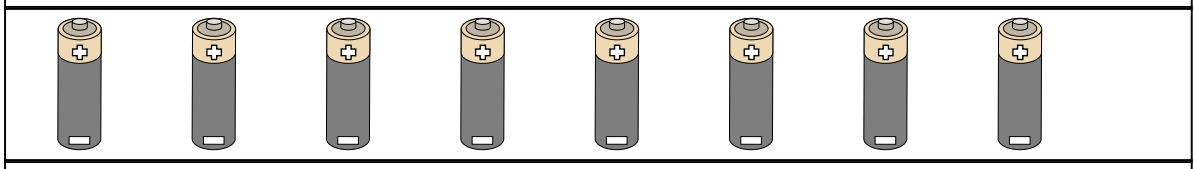

4)
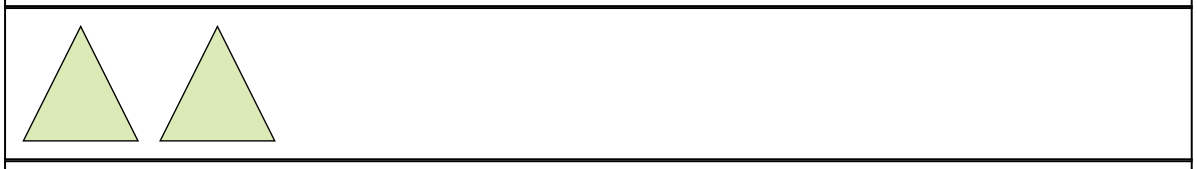

5)
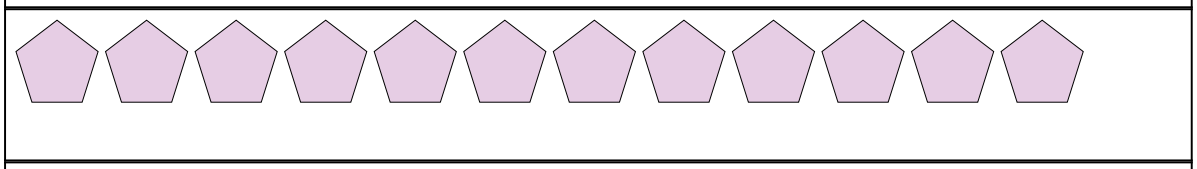

6)
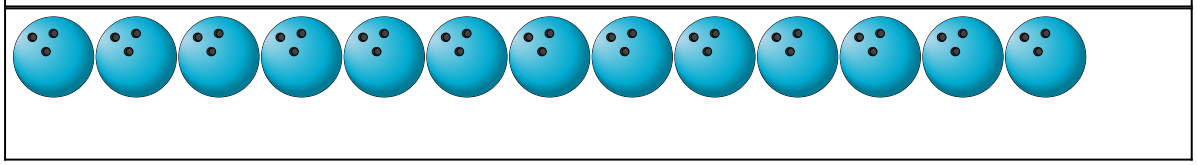

7)
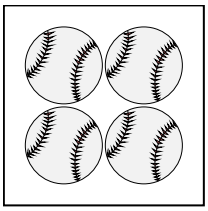

8)
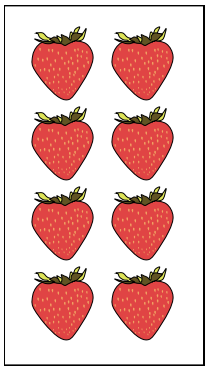

9)
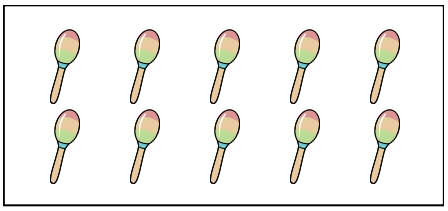

10)
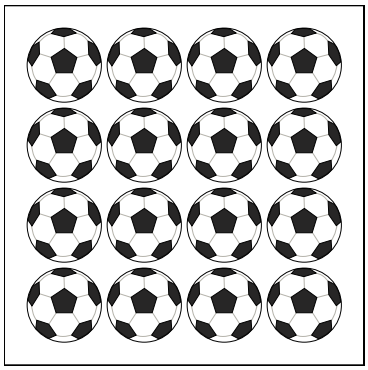

Risposte

1. 15
2. 11
3. 8
4. 2
5. 12
6. 13
7. 4
8. 8
9. 10
10. 16

1-10	90	80	70	60	50	40	30	20	10	0