Conta gli oggetti

Nome:

Conta la quantità dei diversi oggetti.

1) 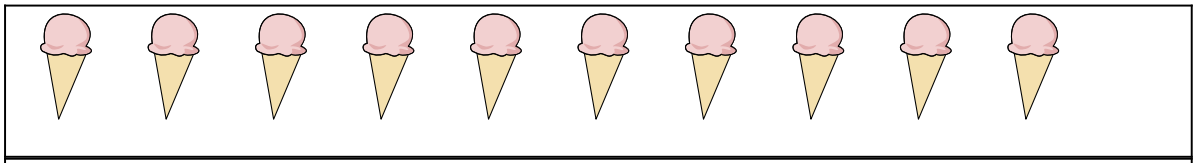

2) 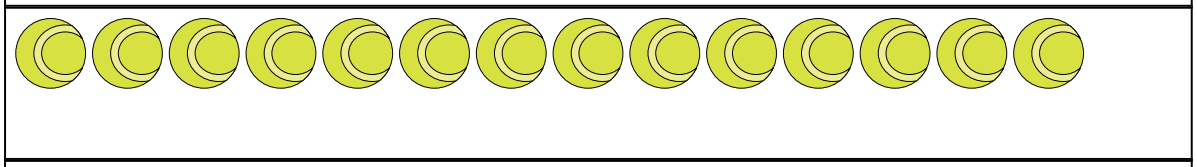

3) 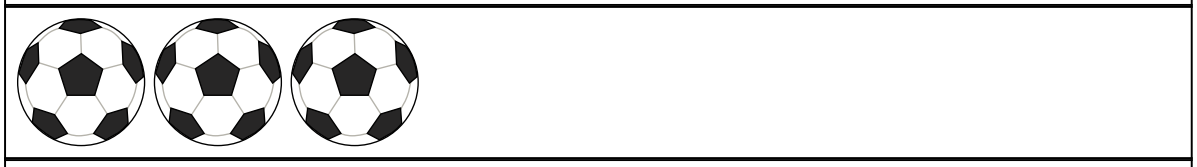

4) 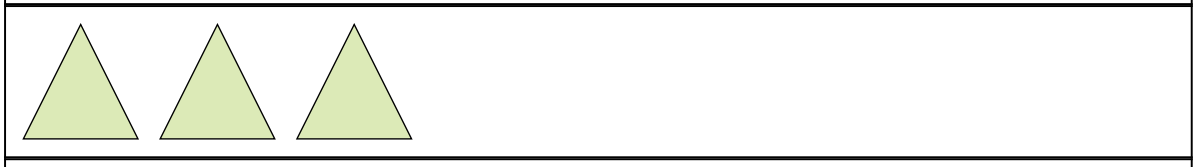

5) 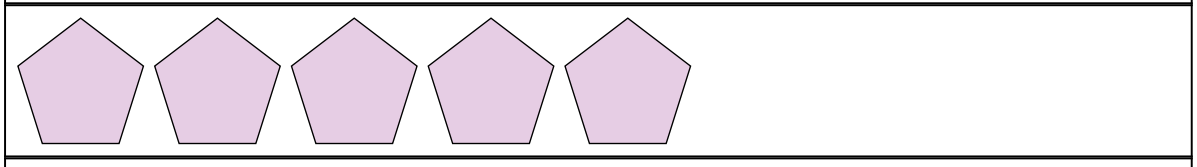

6) 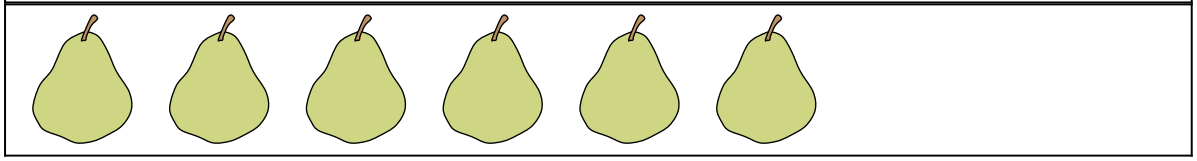

7) 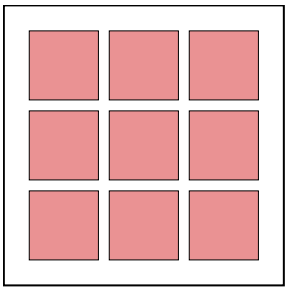

8) 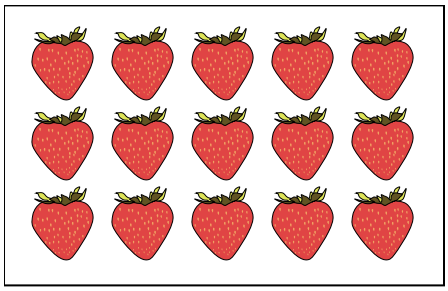

9) 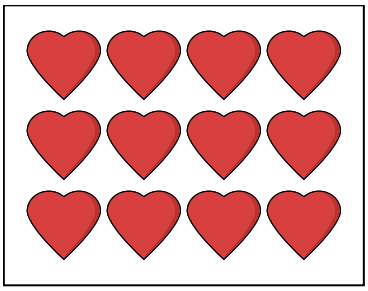

10) 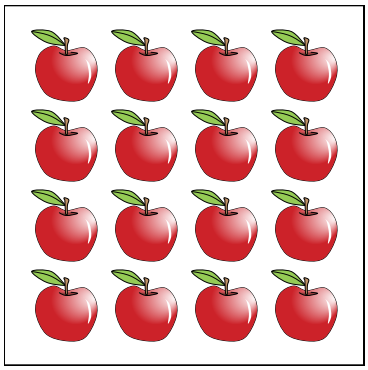

Risposte

1. _____
2. _____
3. _____
4. _____
5. _____
6. _____
7. _____
8. _____
9. _____
10. _____

1-10	90	80	70	60	50	40	30	20	10	0

Conta gli oggetti

Nome: **Soluzioni**

Conta la quantità dei diversi oggetti.

1) 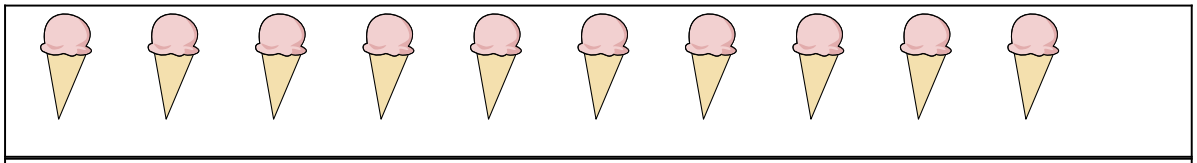

2) 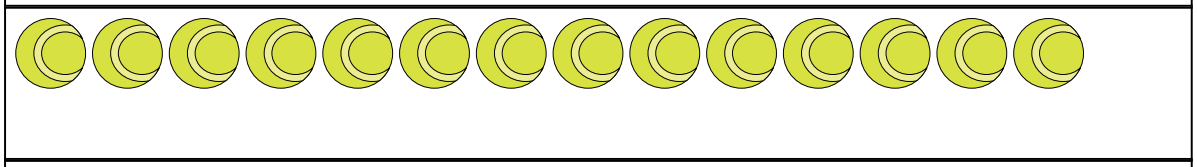

3) 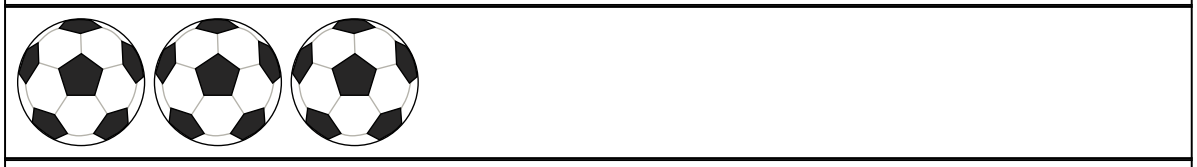

4) 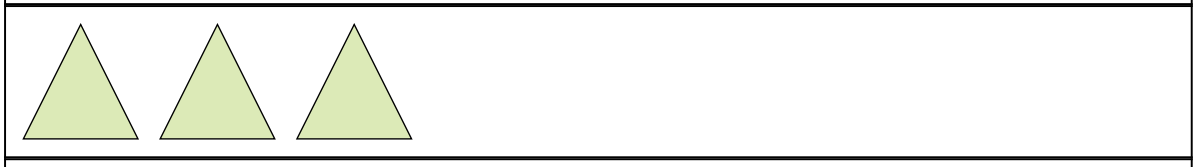

5) 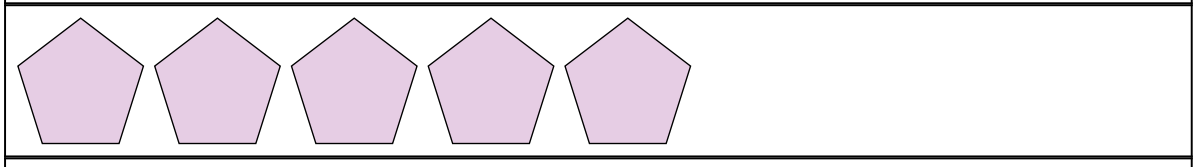

6) 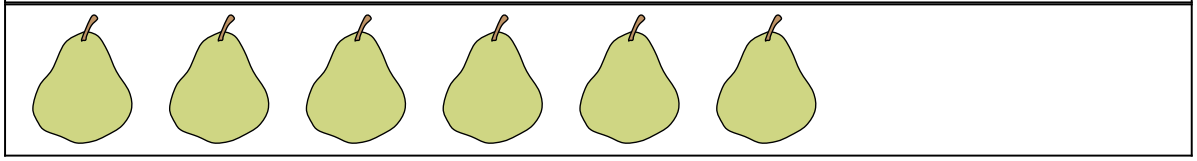

7) 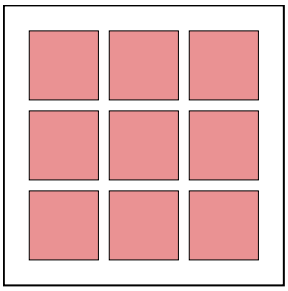

8) 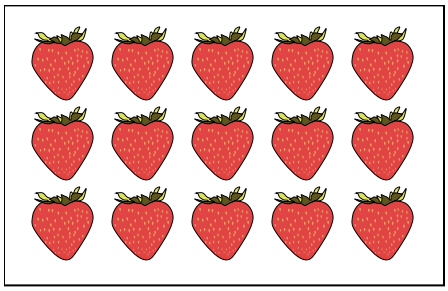

9) 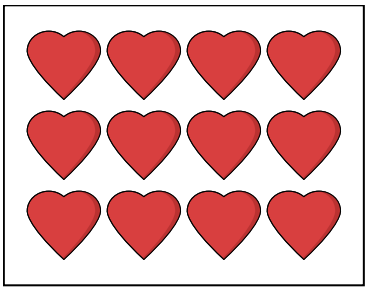

10) 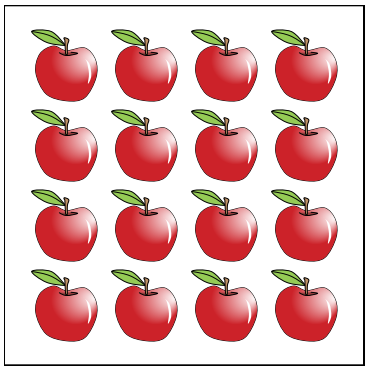

Risposte

1. **10**
2. **14**
3. **3**
4. **3**
5. **5**
6. **6**
7. **9**
8. **15**
9. **12**
10. **16**

1-10	90	80	70	60	50	40	30	20	10	0