Conta gli oggetti

Nome:

Conta la quantità dei diversi oggetti.

1) 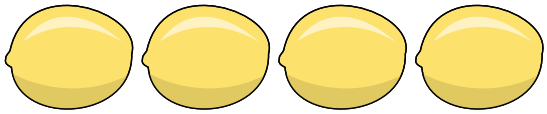

2) 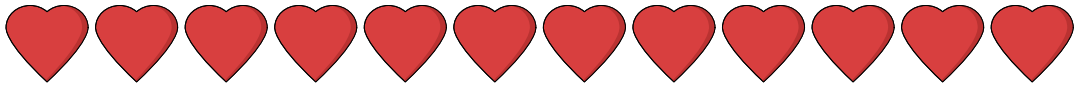

3) 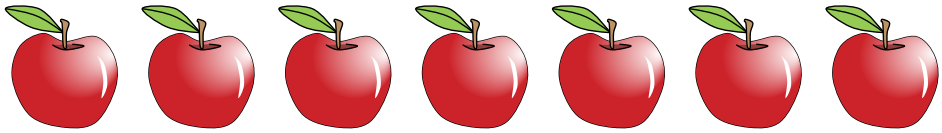

4) 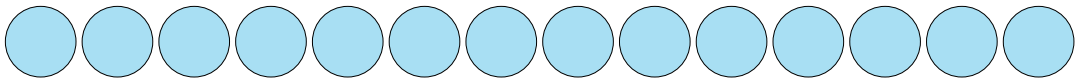

5) 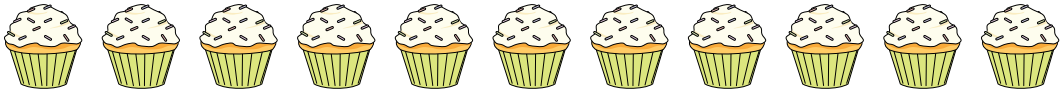

6) 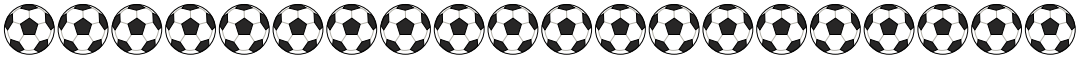

7) 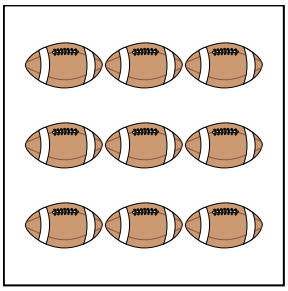

8) 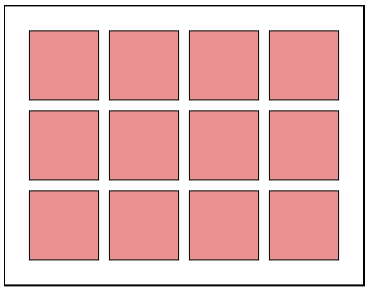

9) 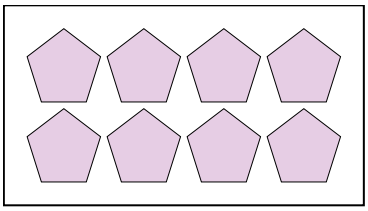

10) 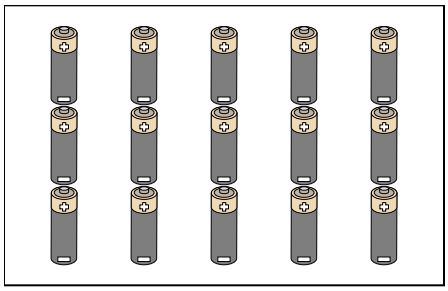

Risposte

1. _____
2. _____
3. _____
4. _____
5. _____
6. _____
7. _____
8. _____
9. _____
10. _____

1-10	90	80	70	60	50	40	30	20	10	0

Conta gli oggetti

Nome: **Soluzioni**

Conta la quantità dei diversi oggetti.

1) 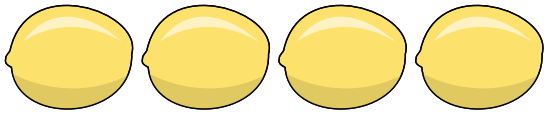

2) 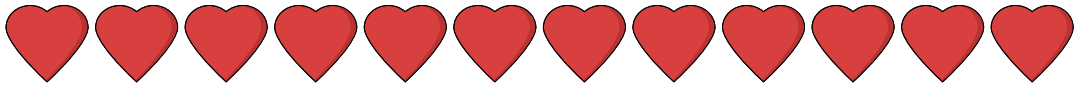

3) 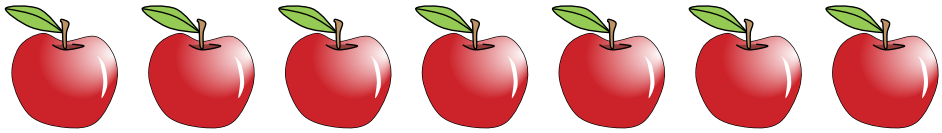

4) 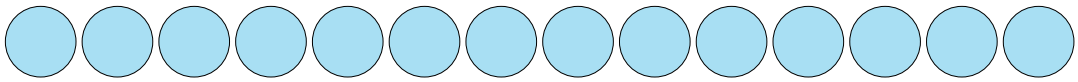

5) 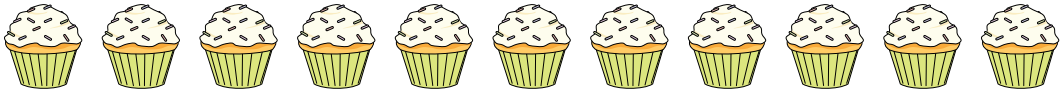

6) 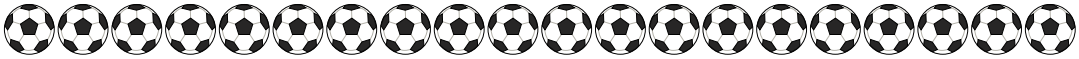

7) 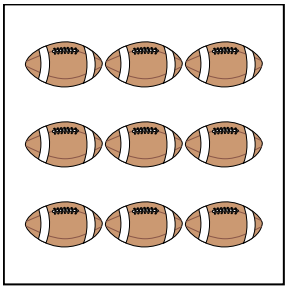

8) 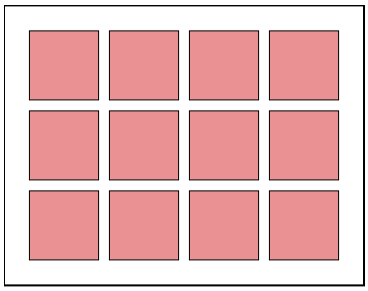

9) 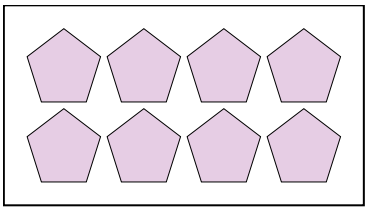

10) 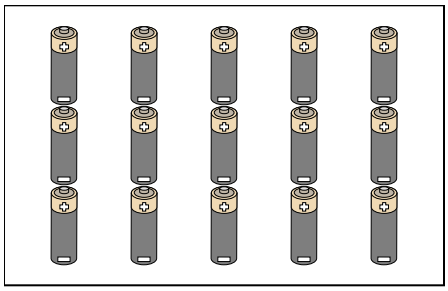

Risposte

1. 4
2. 12
3. 7
4. 14
5. 11
6. 20
7. 9
8. 12
9. 8
10. 15

1-10	90	80	70	60	50	40	30	20	10	0