Conta gli oggetti

Nome:

Conta la quantità dei diversi oggetti.

1) 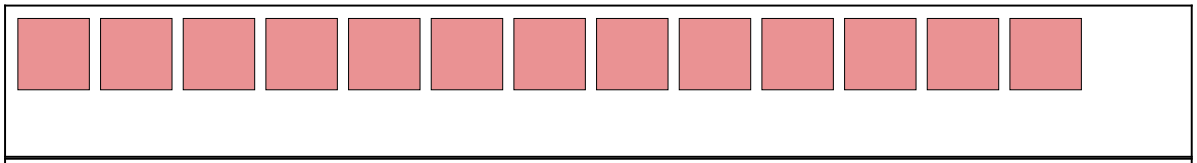

2) 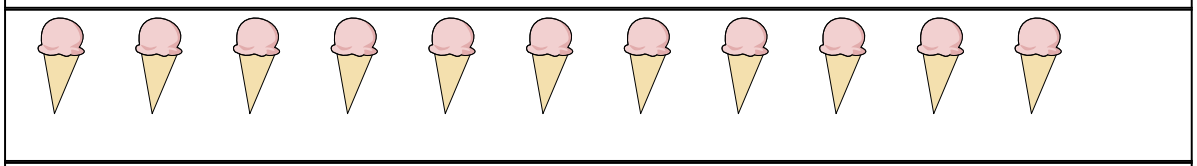

3) 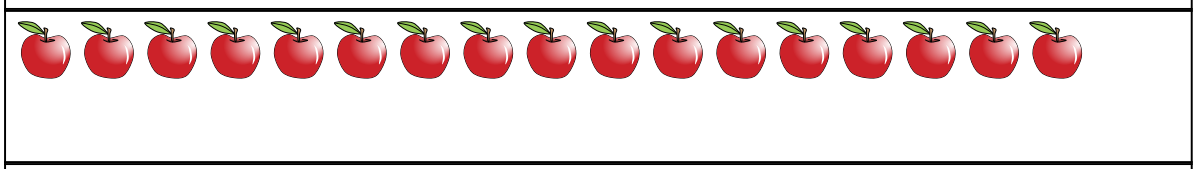

4) 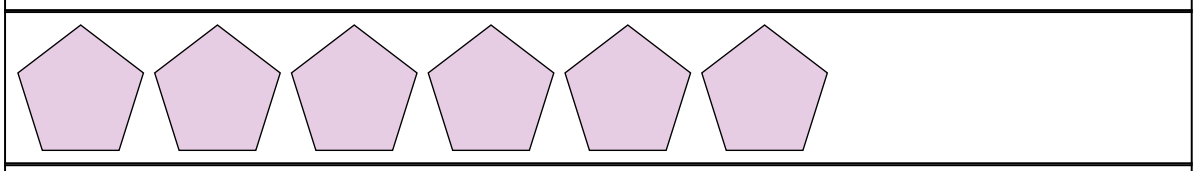

5) 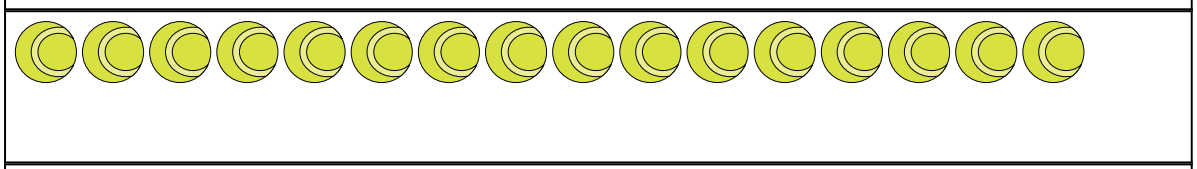

6) 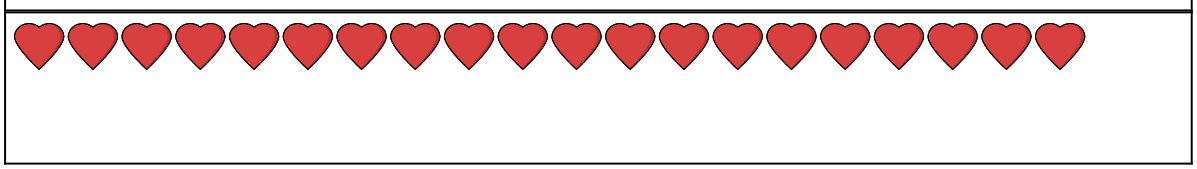

7) 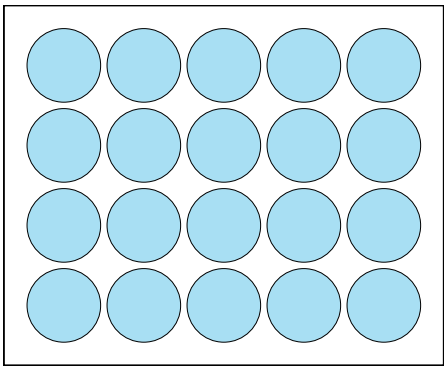

8) 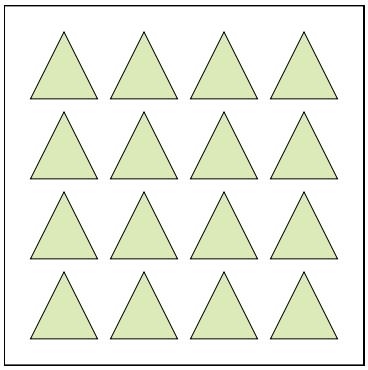

9) 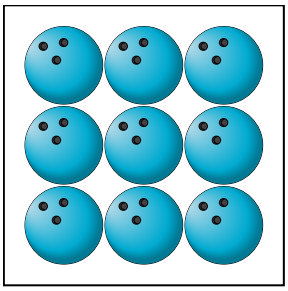

10) 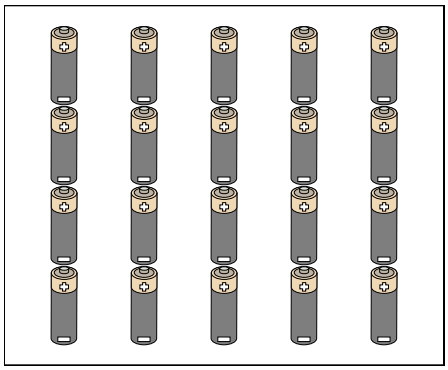

Risposte

1. _____
2. _____
3. _____
4. _____
5. _____
6. _____
7. _____
8. _____
9. _____
10. _____

1-10	90	80	70	60	50	40	30	20	10	0

Conta gli oggetti

Nome: **Soluzioni**

Conta la quantità dei diversi oggetti.

1)

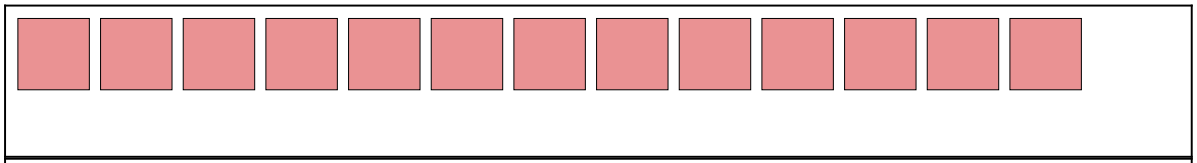

2)

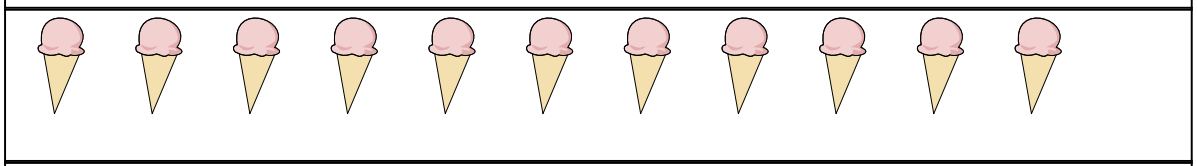

3)

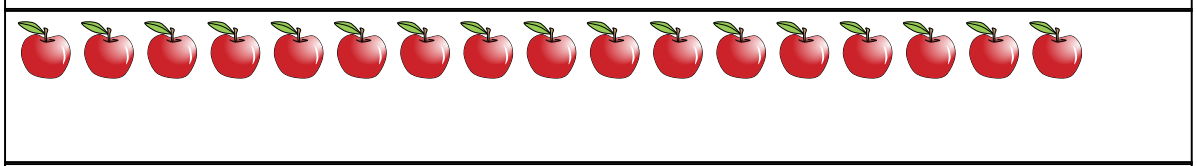

4)

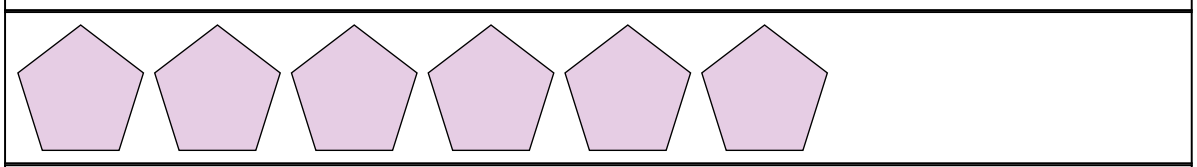

5)

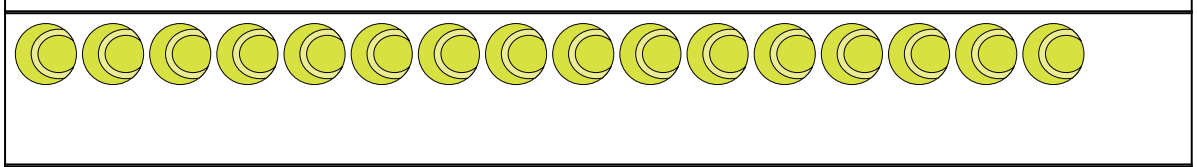

6)

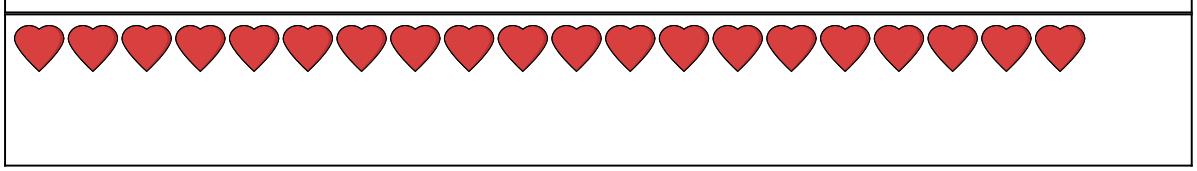

7)

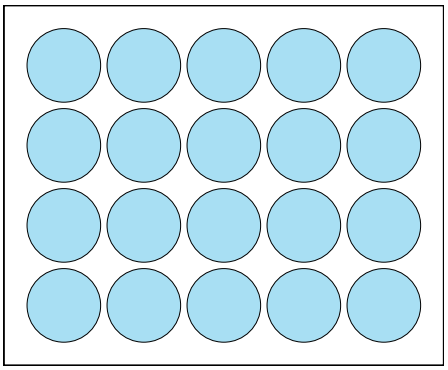

8)

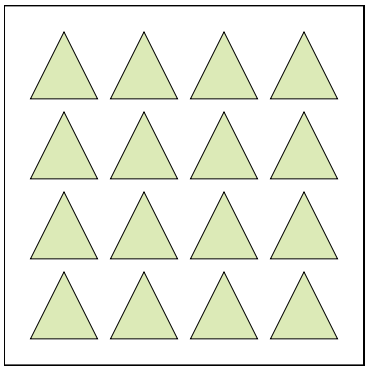

9)

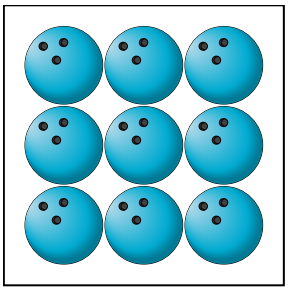

10)

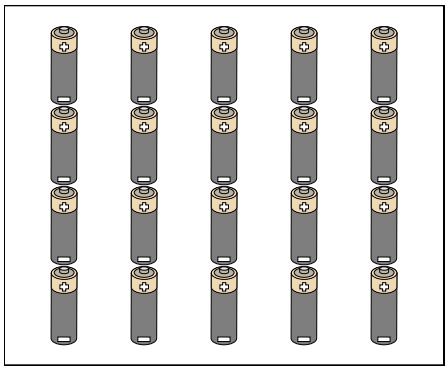

Risposte

1. 13
2. 11
3. 17
4. 6
5. 16
6. 20
7. 20
8. 16
9. 9
10. 20

1-10	90	80	70	60	50	40	30	20	10	0