Trova l'area

Nome:

Trova l'area dei seguenti rettangoli.

1)

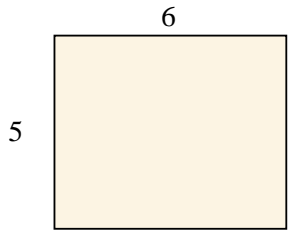

2)

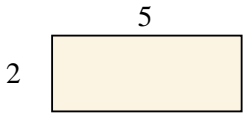

3)

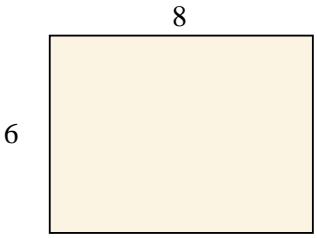

4)

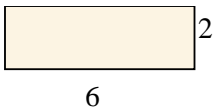

5)

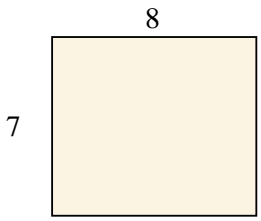

6)

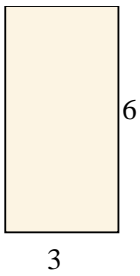

7)

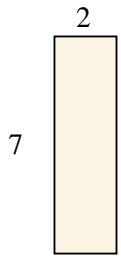

8)

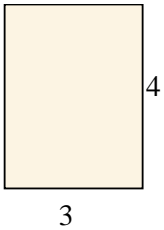

9)

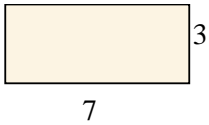

10)

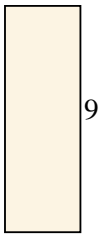

11)

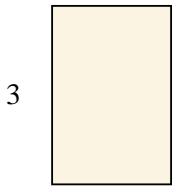

12)

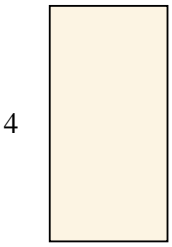

13)

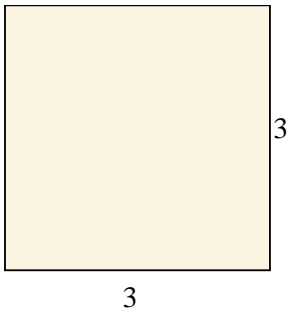

14)

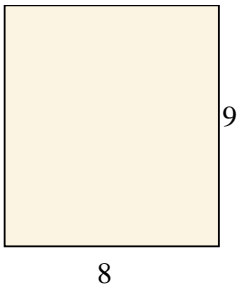

15)

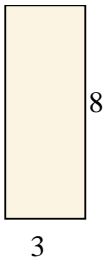

Risposte

1. _____
2. _____
3. _____
4. _____
5. _____
6. _____
7. _____
8. _____
9. _____
10. _____
11. _____
12. _____
13. _____
14. _____
15. _____

1-10	93	87	80	73	67	60	53	47	40	33
11-15	27	20	13	7	0					

Trova l'area

Nome: **Soluzioni**

Trova l'area dei seguenti rettangoli.

1)

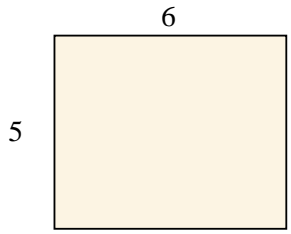

2)

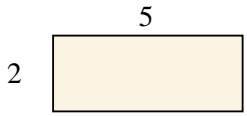

3)

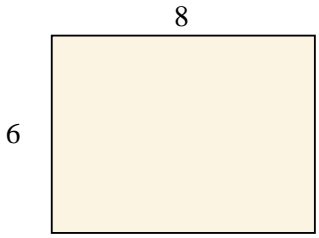

4)

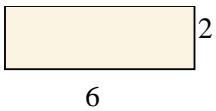

5)

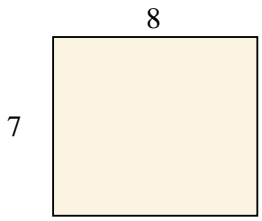

6)

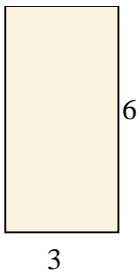

7)

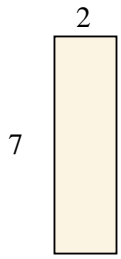

8)

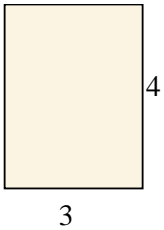

9)

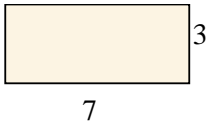

10)

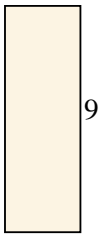

11)

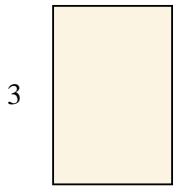

12)

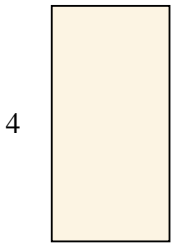

13)

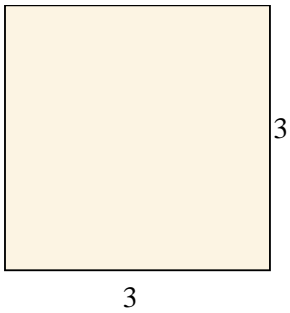

14)

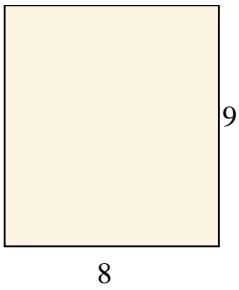

15)

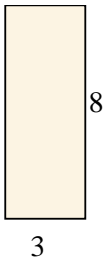

Risposte

1. **30 cm²**
2. **10 cm²**
3. **48 cm²**
4. **12 cm²**
5. **56 cm²**
6. **18 cm²**
7. **14 cm²**
8. **12 cm²**
9. **21 cm²**
10. **27 cm²**
11. **6 cm²**
12. **8 cm²**
13. **9 cm²**
14. **72 cm²**
15. **24 cm²**

1-10	93	87	80	73	67	60	53	47	40	33
11-15	27	20	13	7	0					